Name : _____

Score : _____ Date : _____

MATH MONKS

Naming Polygons Worksheet

Write the name of each polygon in the box given below.

1

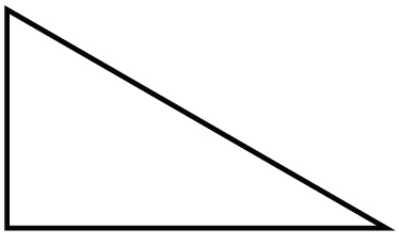

_____

2

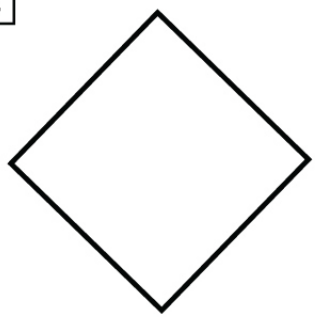

_____

3

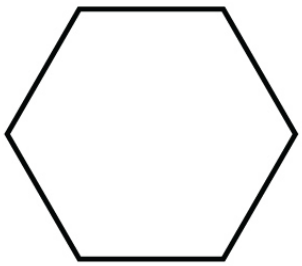

_____

4

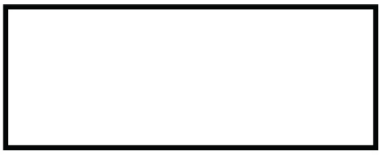

_____

5

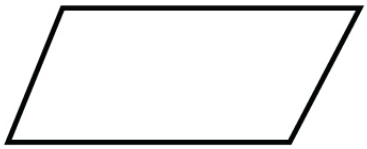

_____

6

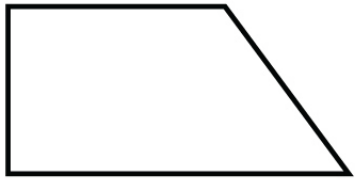

_____

7

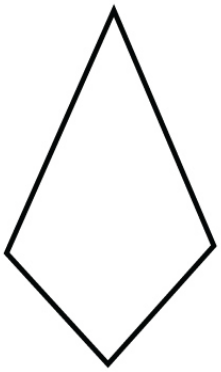

_____

8

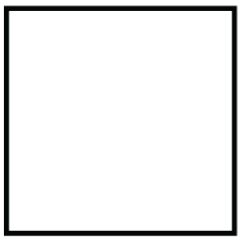

_____

Name : _____

Score : _____ Date : _____

MATH MONKS

Naming Polygons Worksheet

Answers

1

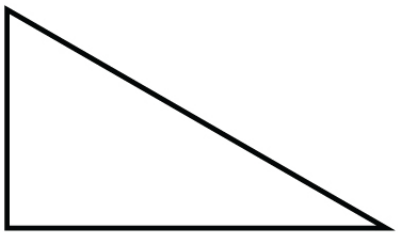

Triangle

2

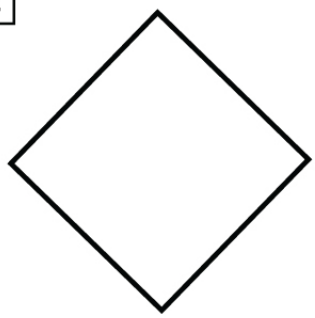

Rhombus

3

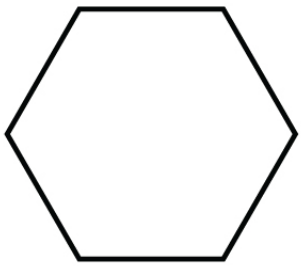

Hexagon

4

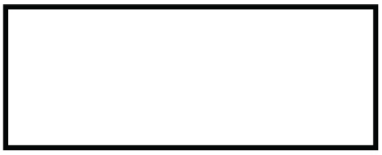

Rectangle

5

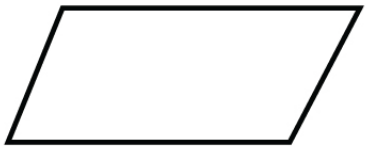

Parallelogram

6

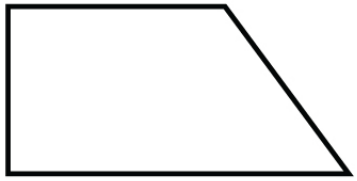

Trapezoid

7

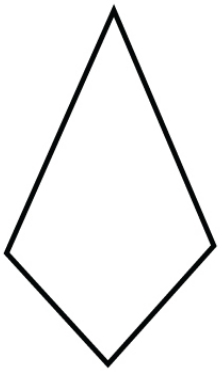

Kite

8

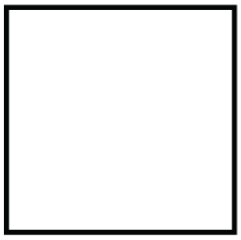

Square