Name : _____

Score : _____ Date : _____

MATH MONKS

Counting Squares Worksheet

Find the area of each shape by counting the squares □ = 1 in^2

1

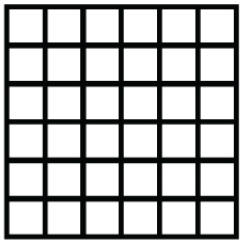

Area = _____

2

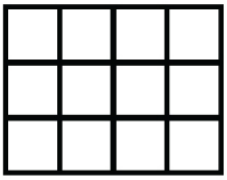

Area = _____

3

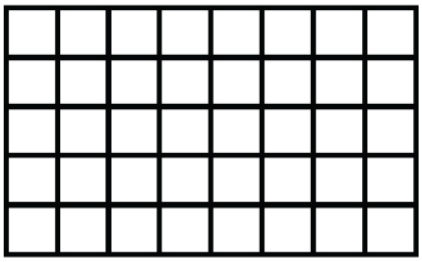

Area = _____

4

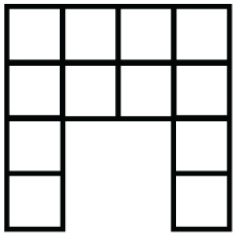

Area = _____

5

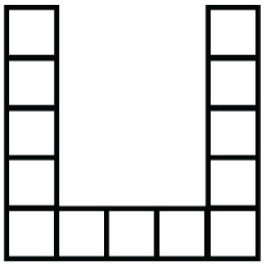

Area = _____

6

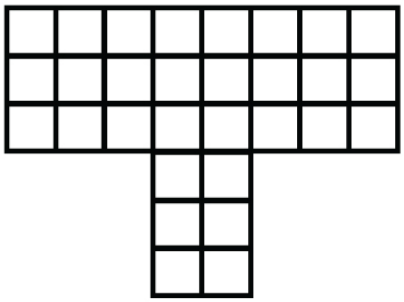

Area = _____

Find the perimeter of each shape

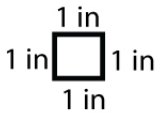

7

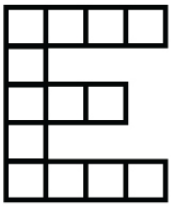

Perimeter = _____

8

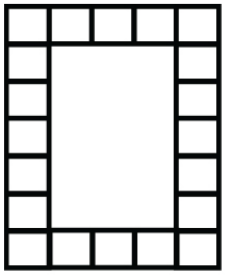

Perimeter = _____

Name : _____

Score : _____ Date : _____

MATH MONKS

Counting Squares Worksheet

Answers

1

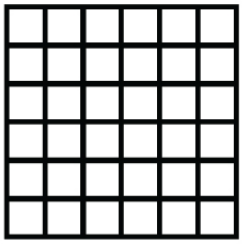

Area = 36 in^2

2

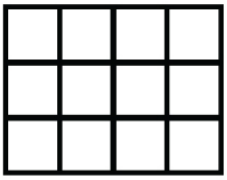

Area = 12 in^2

3

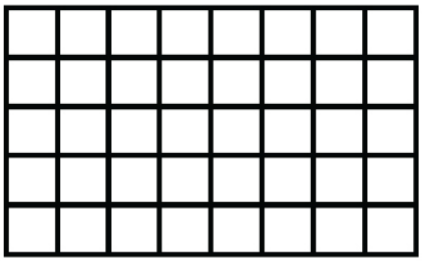

Area = 40 in^2

4

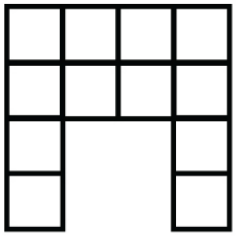

Area = 12 in^2

5

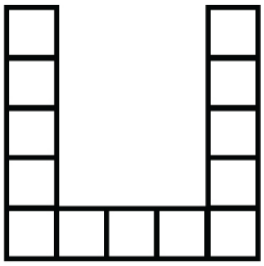

Area = 13 in^2

6

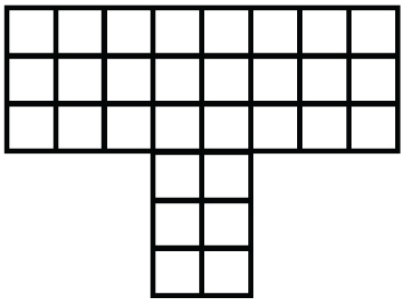

Area = 30 in^2

Find the perimeter of each shape

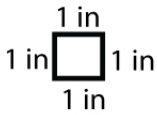

7

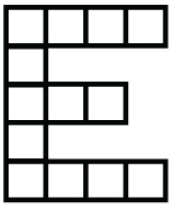

Perimeter = 28 in

8

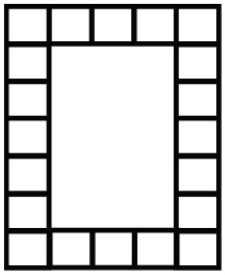

Perimeter = 40 in