Name : _____

Score : _____ Date : _____

MATH MONKS

Square Worksheet

1

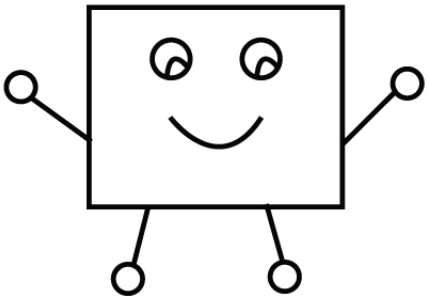

All about shapes

A square has _____ sides.

A square has _____ edges.

A square has _____ equal angles.

2

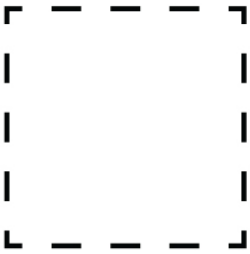

Trace the shape

3

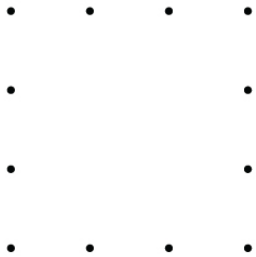

Complete the shape

4 Draw the shape

5 Color the square-shaped objects

a)

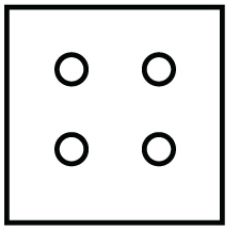

b)

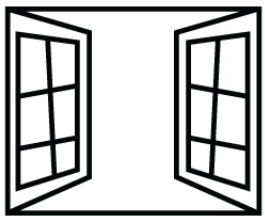

c)

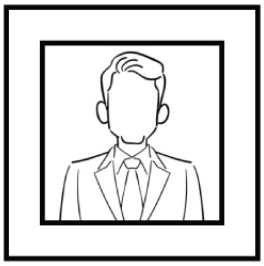

d)

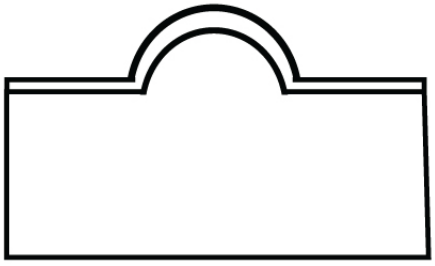

e)

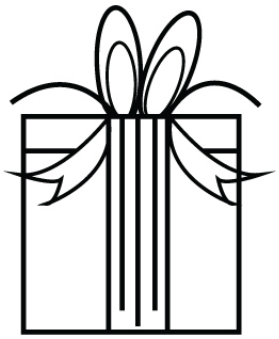

f)

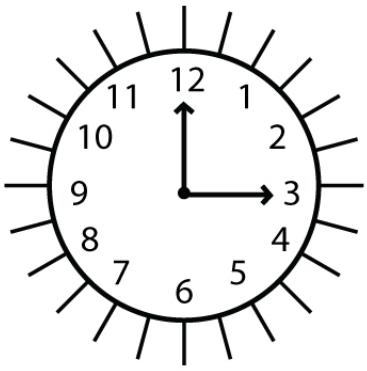

Name : _____

Score : _____ Date : _____

MATH MONKS

Square Worksheet

Answers

1

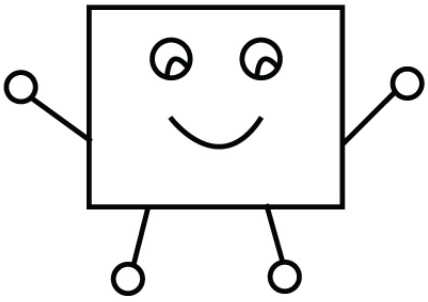

All about shapes

A square has ___4___ sides.

A square has ___4___ edges.

A square has ___4___ equal angles.

2

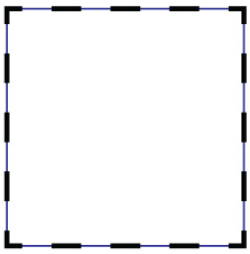

Trace the shape

3

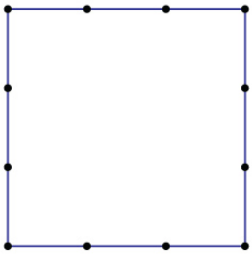

Complete the shape

4

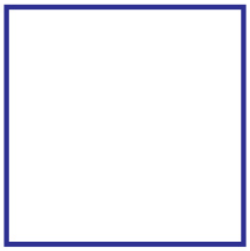

Draw the shape

5 Color the square-shaped objects

a)

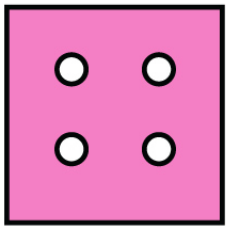

b)

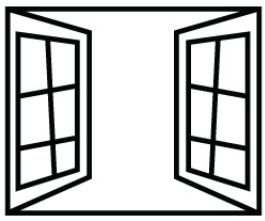

c)

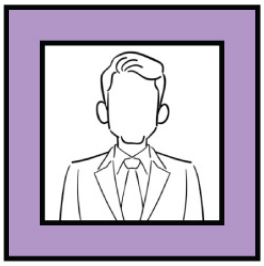

d)

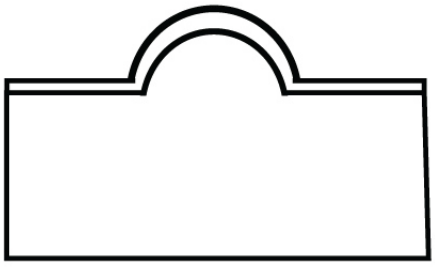

e)

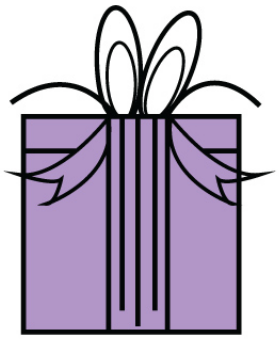

f)

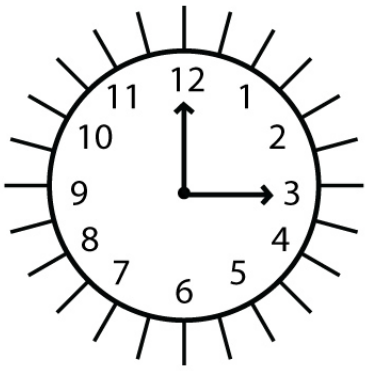