


Name : _____

Date : _____

Greater Than Less Than Worksheet

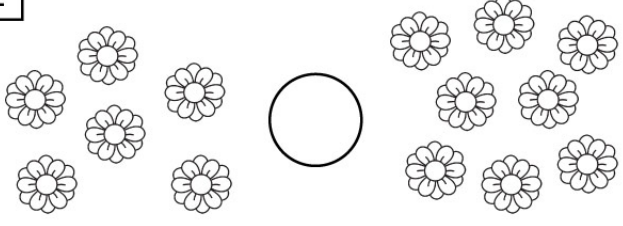
Use symbol $<$, $>$ or $=$ in the box to make the problem true .

1




5 cars \bigcirc 3 cars

2




6 flowers \bigcirc 9 flowers

3




9 fish \bigcirc 6 fish

4




8 oranges \bigcirc 9 oranges

5



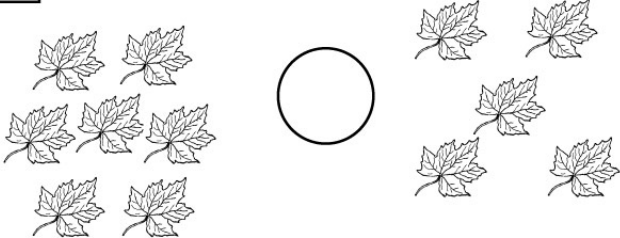
3 stars \bigcirc 2 stars

6




7 teddy bears \bigcirc 9 teddy bears

7



10 leaves \bigcirc 6 leaves

8



9 trees \bigcirc 11 trees

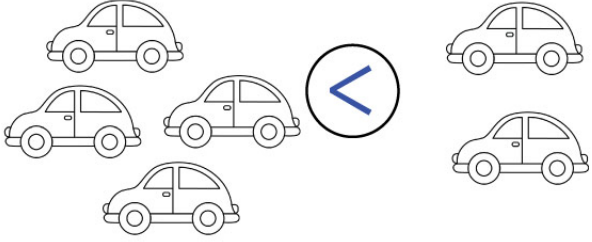
Name : _____

Date : _____

Greater Than Less Than Worksheet

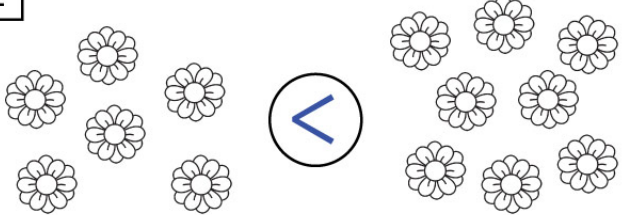
Answers

1




5 cars are shown on the left and 3 cars are shown on the right. A less than sign (<) is in the center.

2




7 flowers are shown on the left and 9 flowers are shown on the right. A less than sign (<) is in the center.

3




8 fish are shown on the left and 6 fish are shown on the right. A greater than sign (>) is in the center.

4




9 oranges are shown on the left and 7 oranges are shown on the right. A greater than sign (>) is in the center.

5



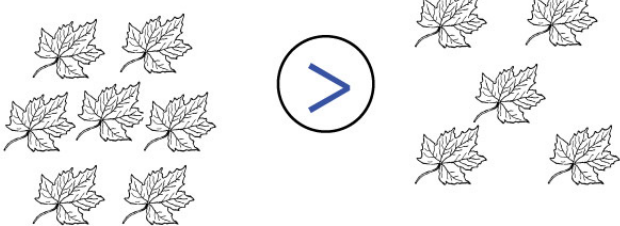
3 stars are shown on the left and 2 stars are shown on the right. A greater than sign (>) is in the center.

6



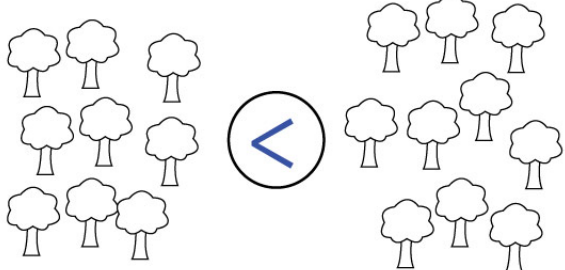
8 teddy bears are shown on the left and 6 teddy bears are shown on the right. A greater than sign (>) is in the center.

7



9 leaves are shown on the left and 6 leaves are shown on the right. A greater than sign (>) is in the center.

8



8 trees are shown on the left and 10 trees are shown on the right. A less than sign (<) is in the center.