Name : _____

Date : _____

MATH MONKS

Greater Than Less Than Worksheet

Use Symbol (<), (>) or (=) in the box to make the problem true .

1

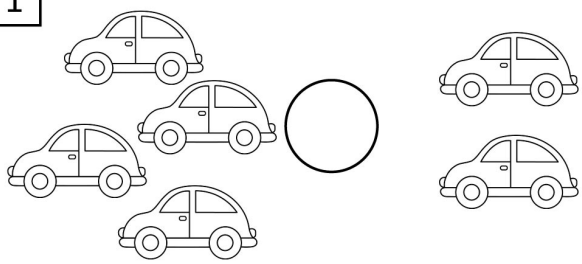

2

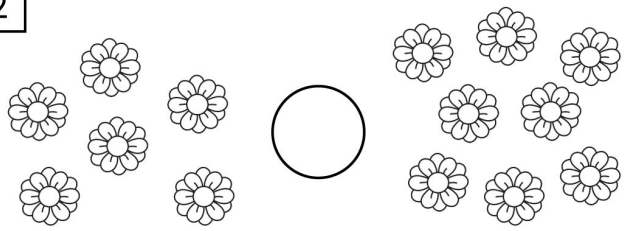

3

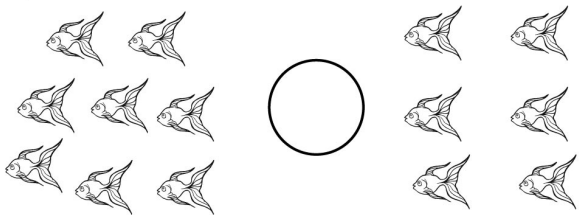

4

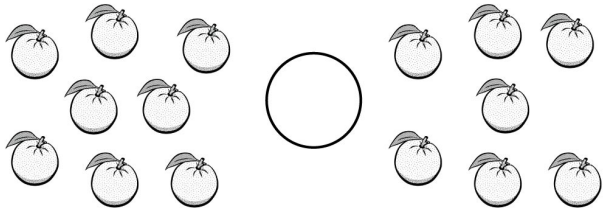

5

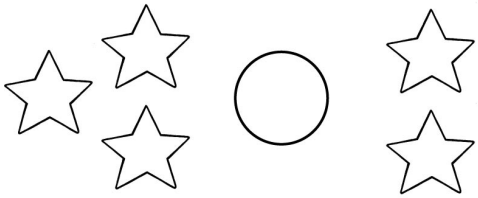

6

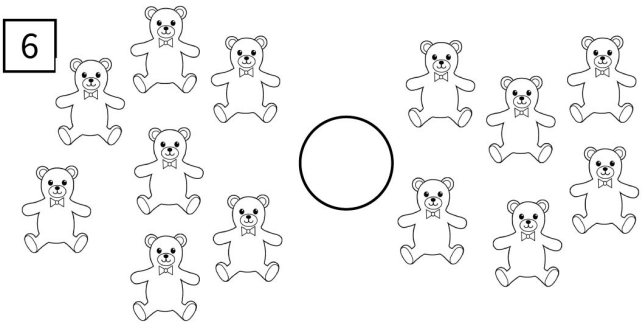

7

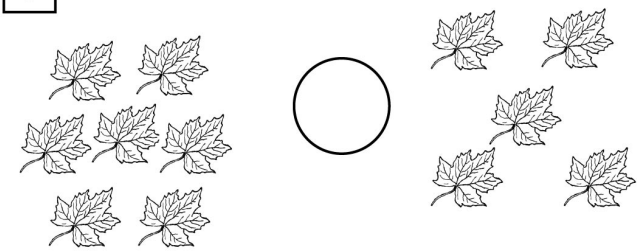

8

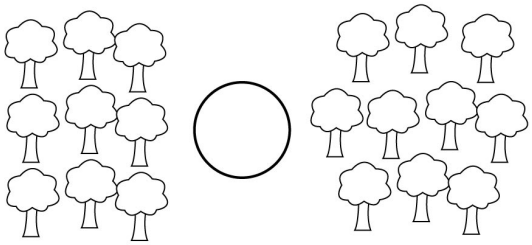