Name : _____

MATH MONKS

Matching Equivalent Fractions Worksheet

Draw a line to match equivalent fractions.

1) 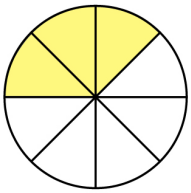

2) 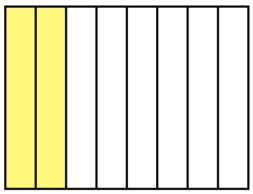

3) 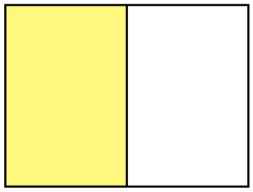

4) 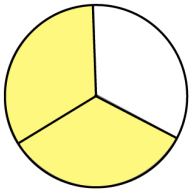

5) 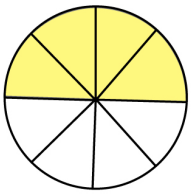

6) 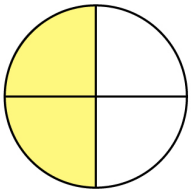

7) 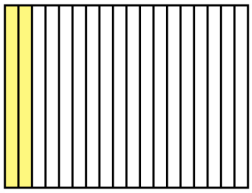

a) 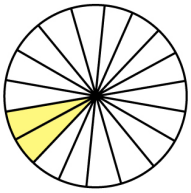

b) 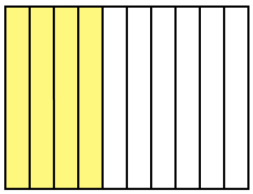

c) 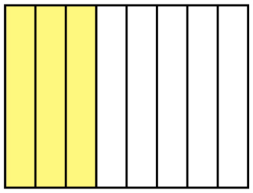

d) 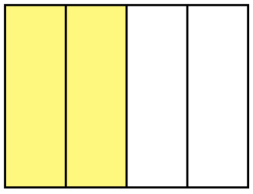

e) 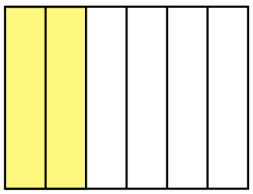

f) 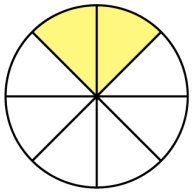

g) 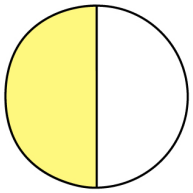