Name: _____

Date: _____ Score: _____

MATH MONKS

FUN ADDITION

Count the objects and write the total in the empty box

1

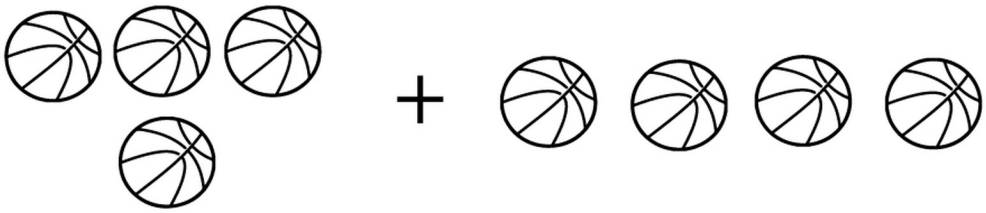

2

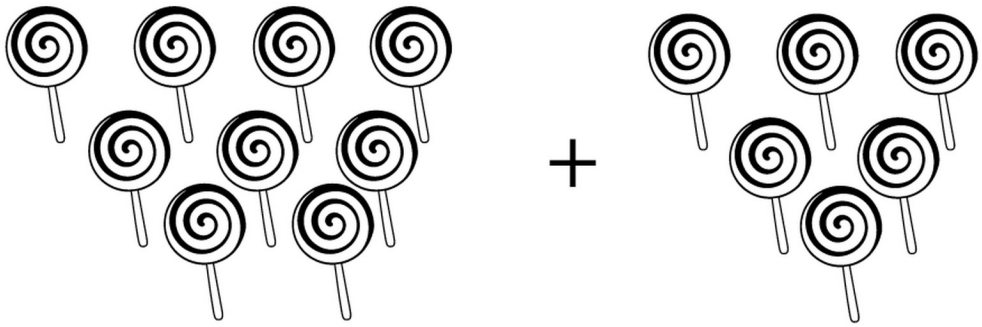

3

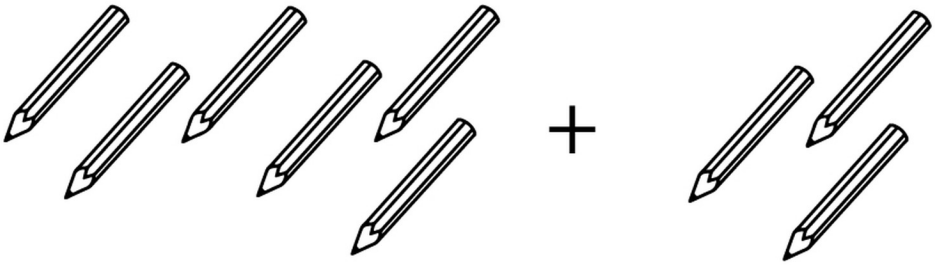

4

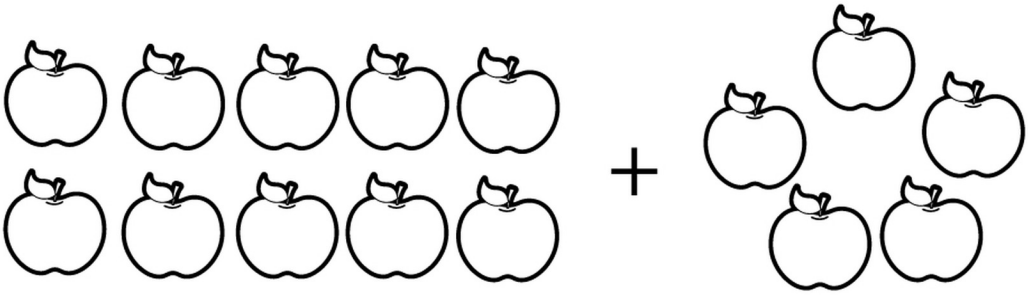

5

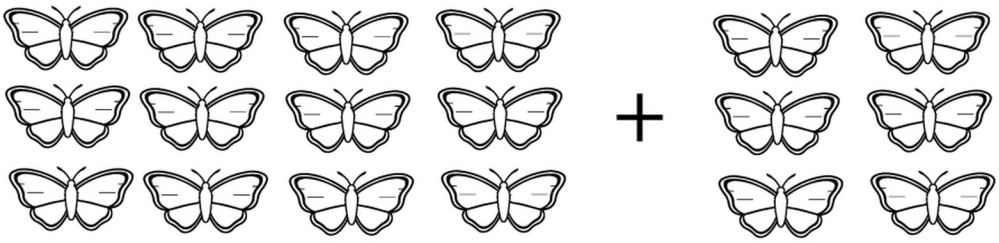

Name: _____

Date: _____ Score: _____

MATH MONKS

FUN ADDITION

Answers

1

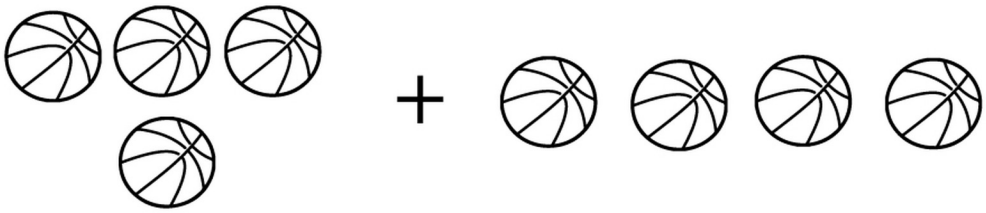

= 8

2

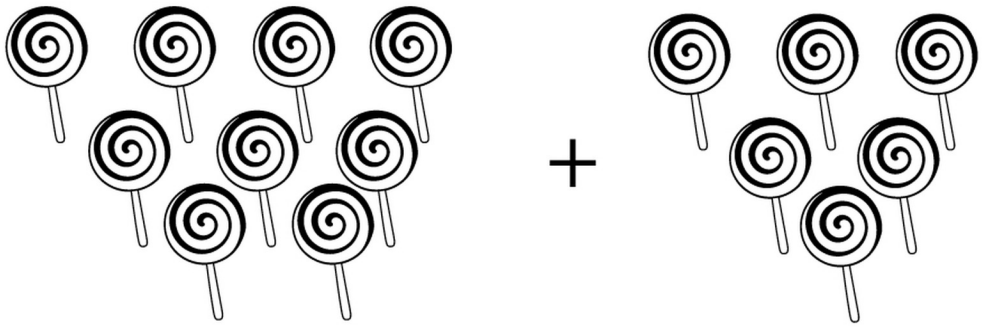

= 15

3

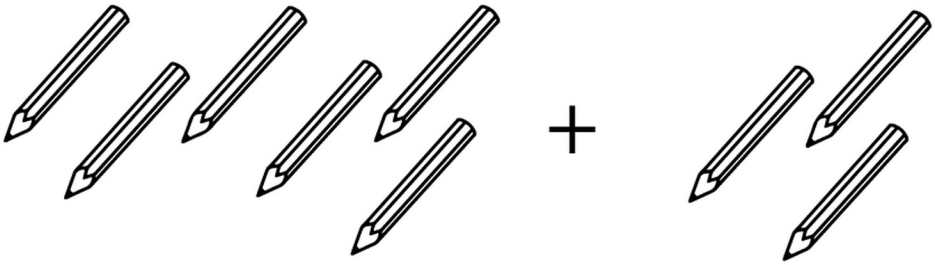

= 9

4

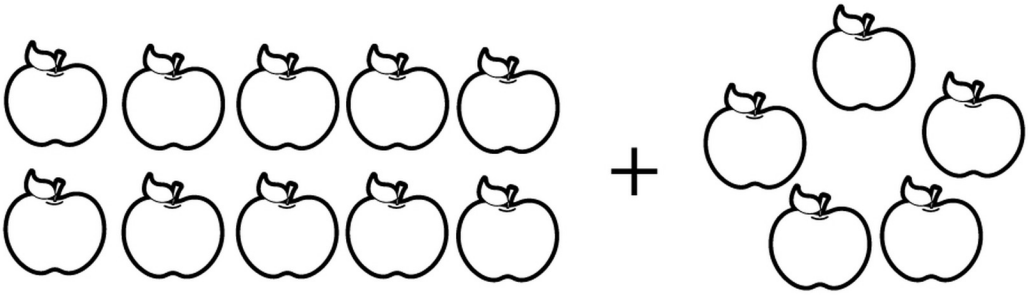

= 15

5

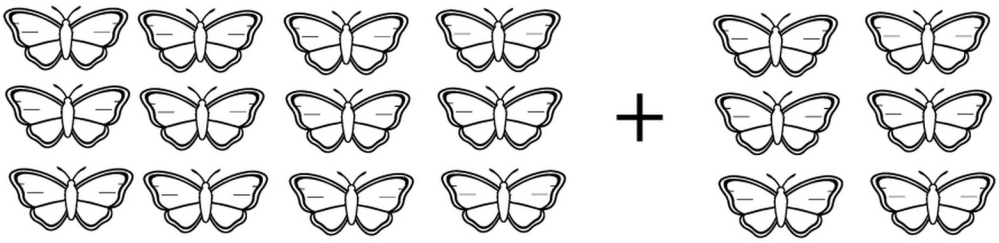

= 18