Name: .....

MATH MONKS

Adding & Subtracting with Pictures

Add or subtract the objects to get the result

1

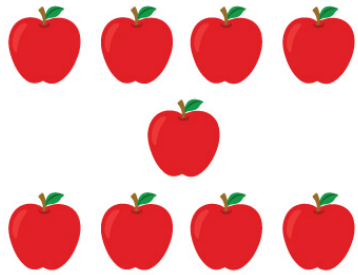

+

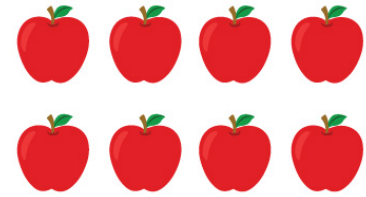

=

2

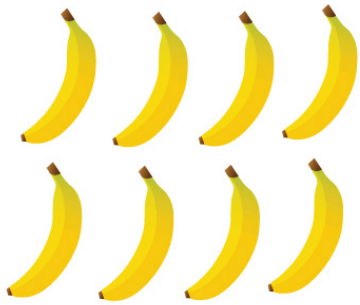

-

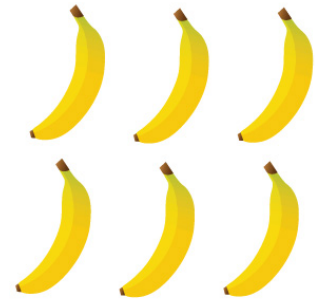

=

3

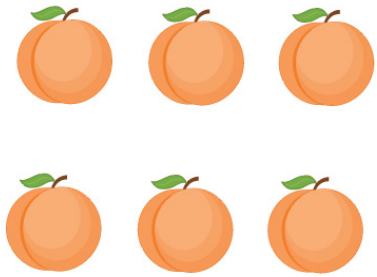

+

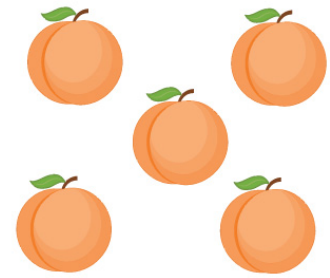

=

4

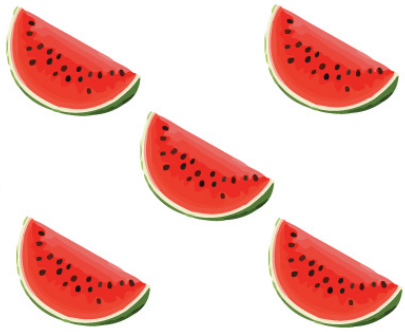

-

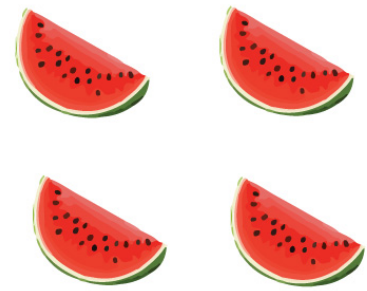

=

Name: .....

MATH MONKS

Adding & Subtracting with Pictures

Answers

1	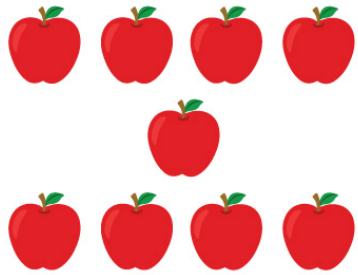	+	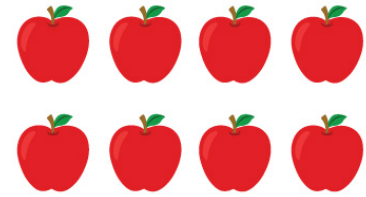	=	17
2	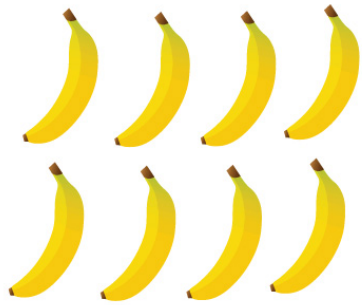	-	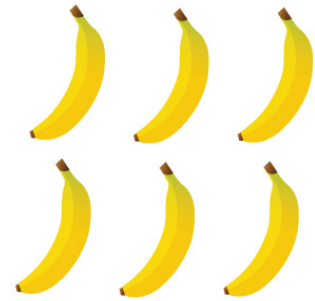	=	2
3	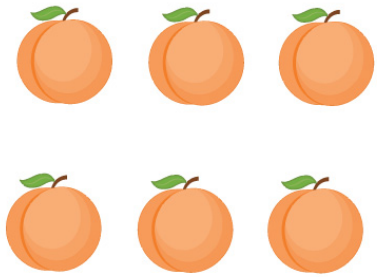	+	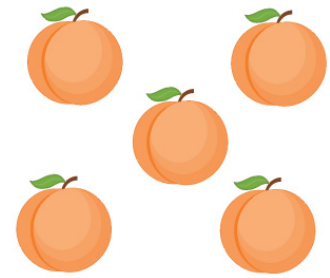	=	11
4	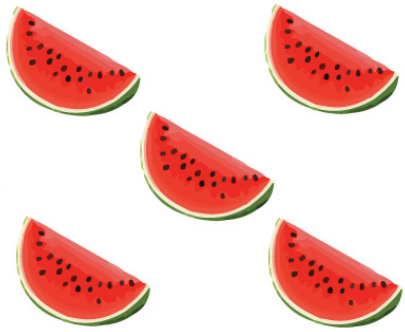	-	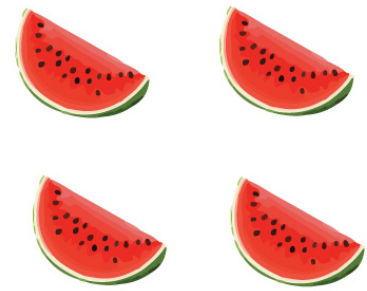	=	1