Easy Place Value Worksheet

MATH MONKS

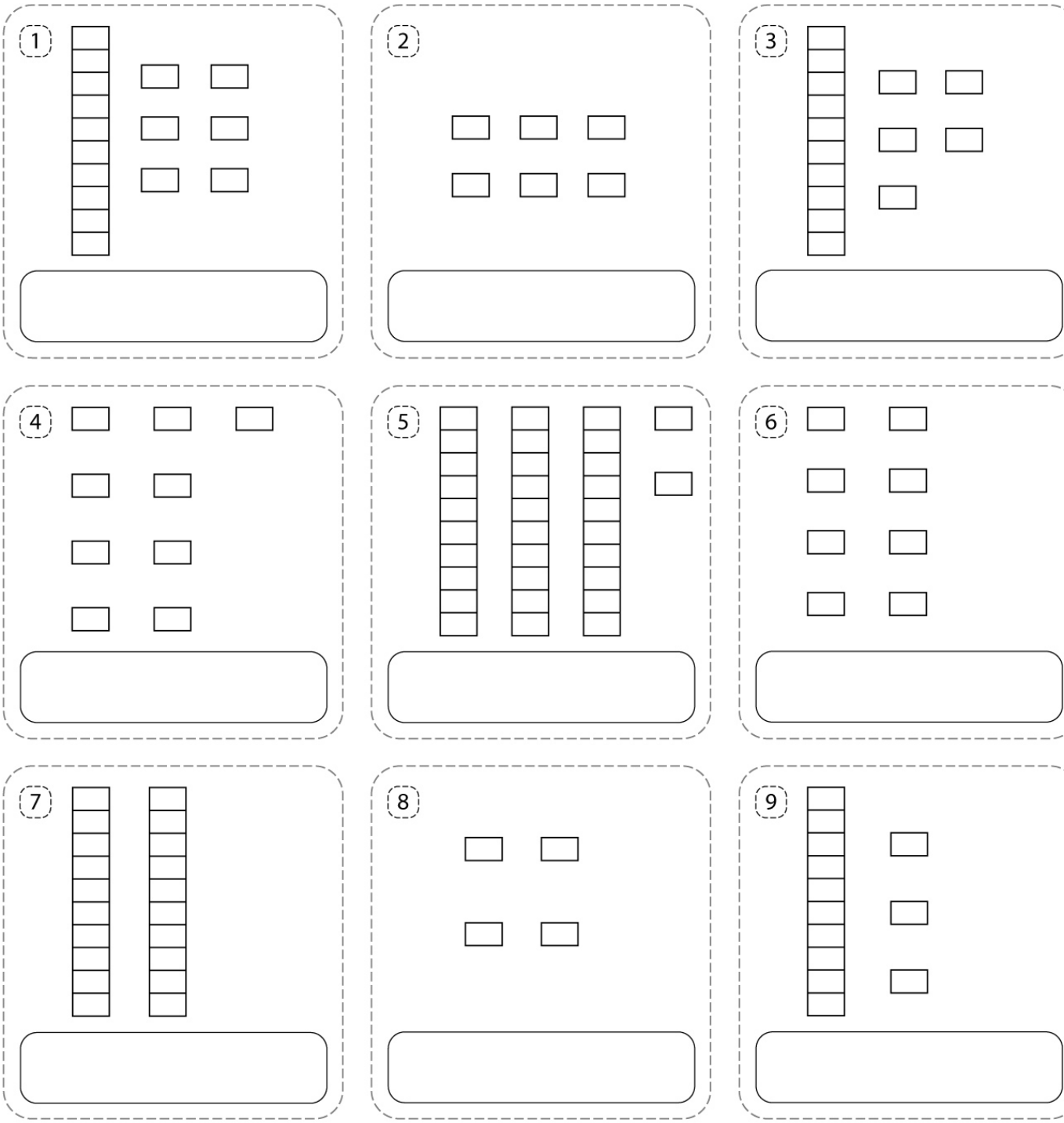

Count each set of blocks and choose the correct number of tens and ones values from the box given below.

1 tens 5 ones	1 tens 6 ones	3 tens 2 ones
4 ones	2 tens	1 tens 3 ones
8 ones	6 ones	9 ones

Easy Place Value Worksheet

MATH MONKS

Answers

1

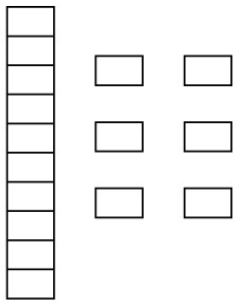

1 tens 6 ones

2

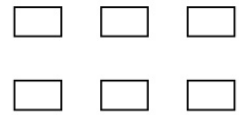

6 ones

3

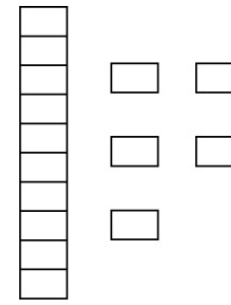

1 tens 5 ones

4

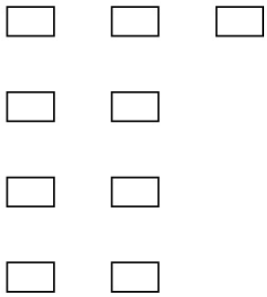

9 ones

5

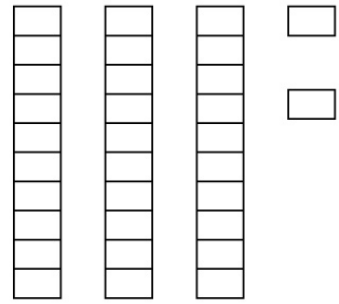

3 tens 2 ones

6

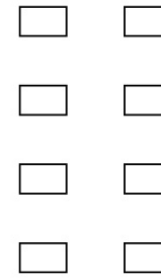

8 ones

7

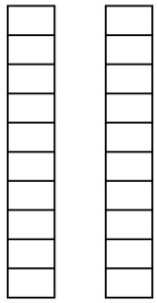

2 tens

8

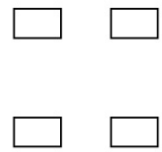

4 ones

9

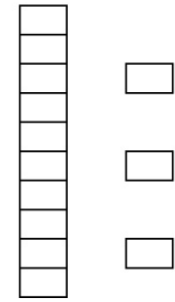

1 tens 3 ones