Name : _____

MATH MONKS

Learning to Tell Time

Write the time the clock is showing.

1

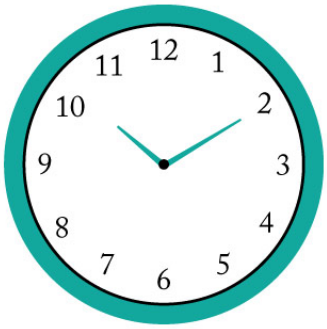

Time: _____

2

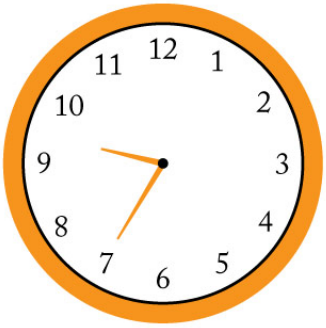

Time: _____

3

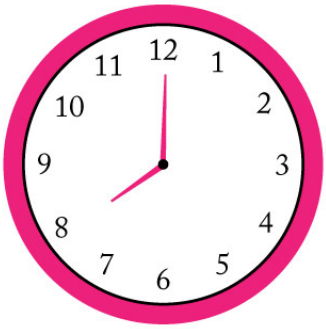

Time: _____

4

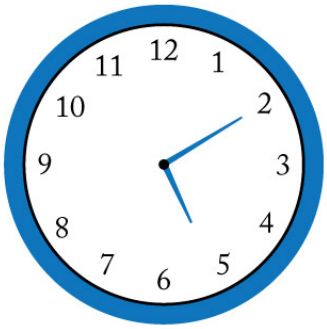

Time: _____

5

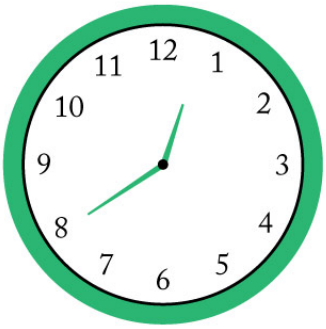

Time: _____

6

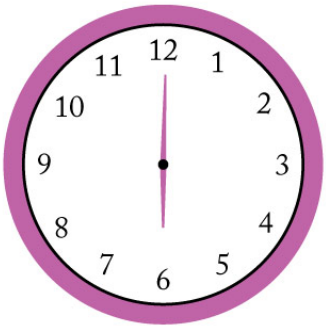

Time: _____

7

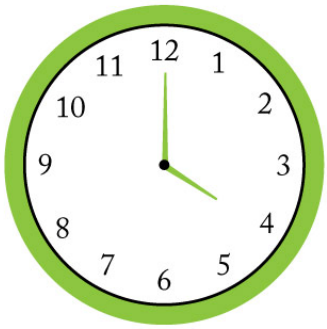

Time: _____

8

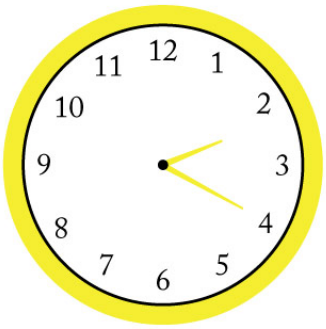

Time: _____

9

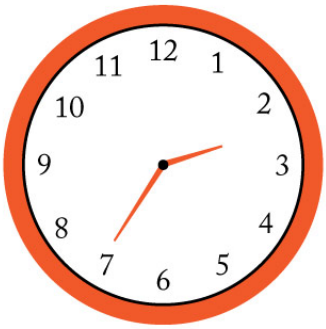

Time: _____

Name : _____

MATH MONKS

Learning to Tell Time

Answers

1

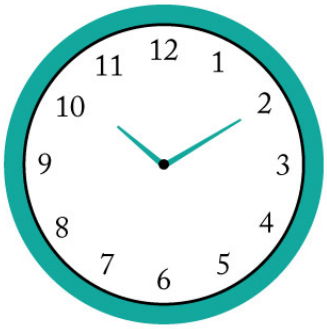

Time: 10 : 10

2

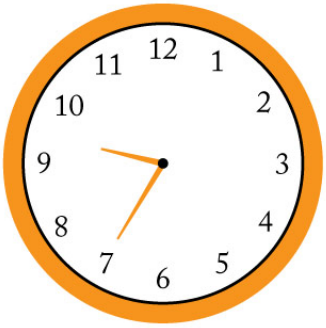

Time: 9 : 35

3

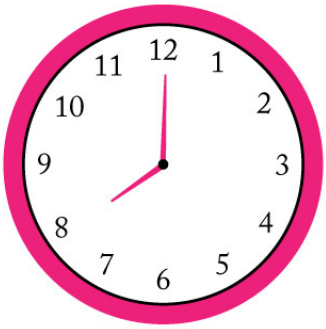

Time: 8 : 00

4

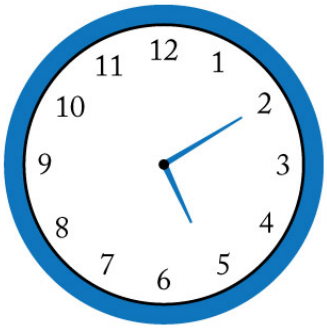

Time: 5 : 10

5

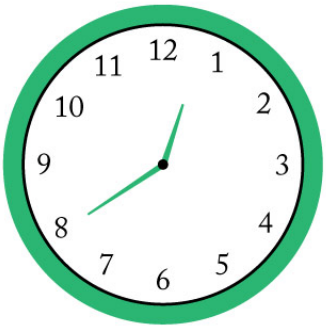

Time: 12 : 40

6

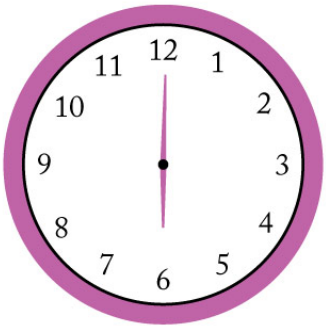

Time: 6 : 00

7

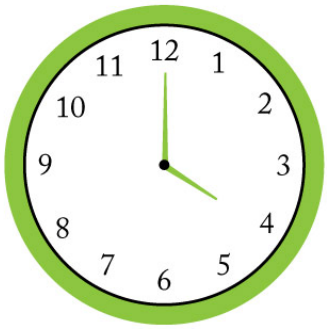

Time: 4 : 00

8

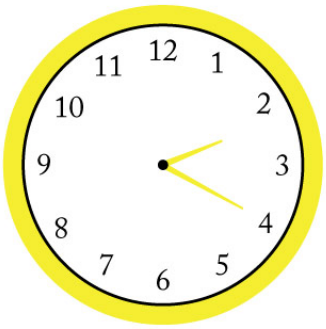

Time: 2 : 20

9

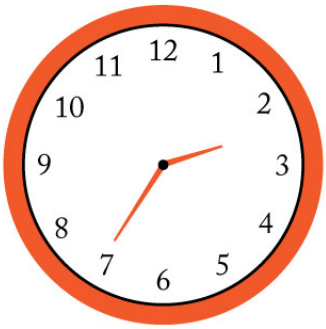

Time: 2 : 35