


Name : _____

Score : _____

Writing Time Worksheet

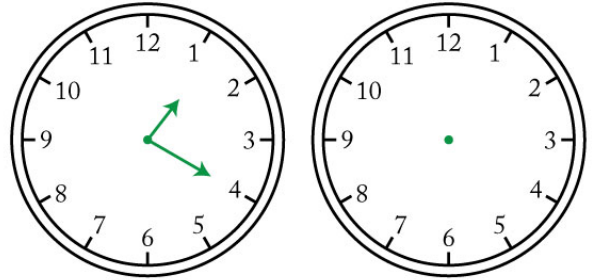
Draw the clock hands to answer the questions.

1




What was the time 2 hours 15 minutes before?

2




What time will it be after 5 hours 40 minutes?

3




What time will it be after 4 hours 55 minutes?

4



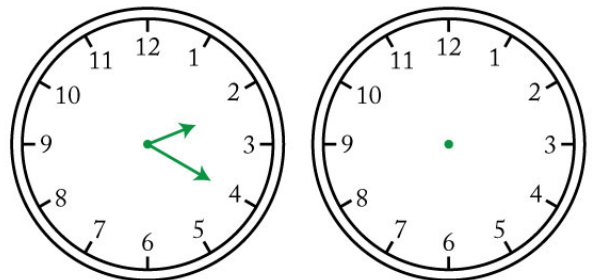
What was the time 6 hours 30 minutes before?

5



What time will it be after 6 hours 30 minutes?

6



What was the time 11 hours 30 minutes before?

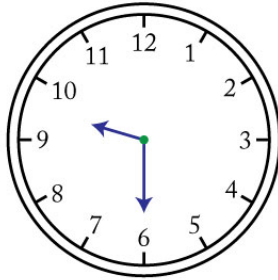

Name : _____

Score : _____

Writing Time Worksheet

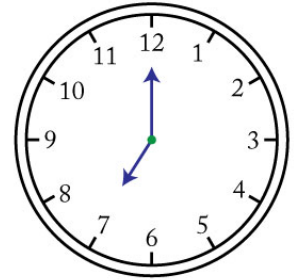
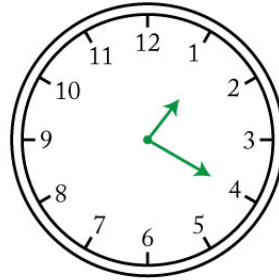
Answers

1



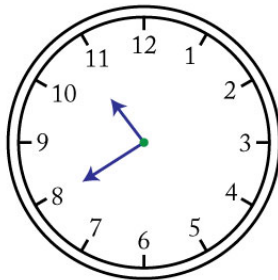
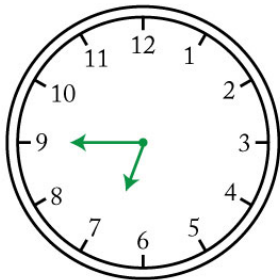
What was the time 2 hours 15 minutes before?

2



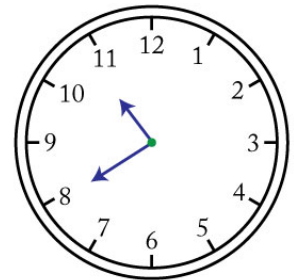
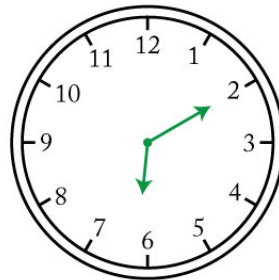
What time will it be after 5 hours 40 minutes?

3



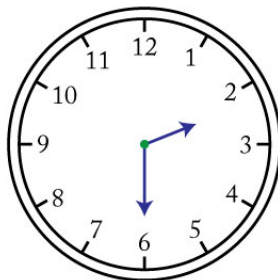
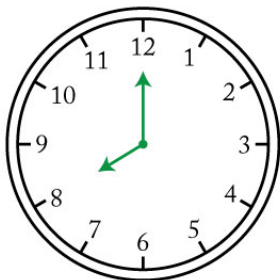
What time will it be after 4 hours 55 minutes?

4



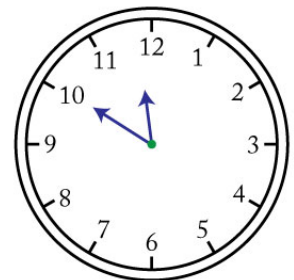
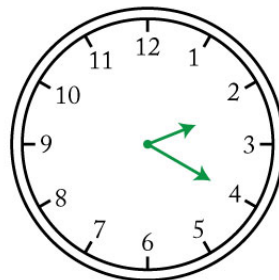
What was the time 6 hours 30 minutes before?

5



What time will it be after 6 hours 30 minutes?

6



What was the time 11 hours 30 minutes before?