Name : _____

Score : _____ Date : _____

MATH MONKS

Telling Time Worksheet

Look at each clock carefully and write the time below.

1

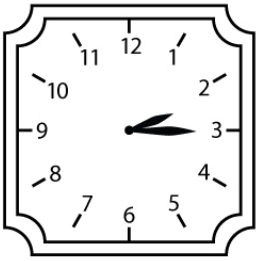

____ : ____

2

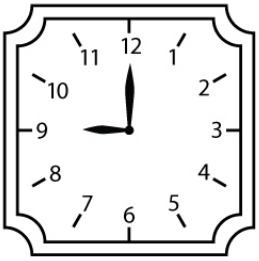

____ : ____

3

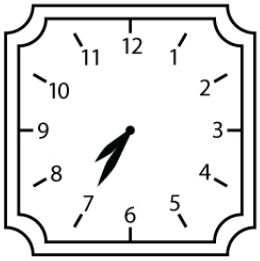

____ : ____

4

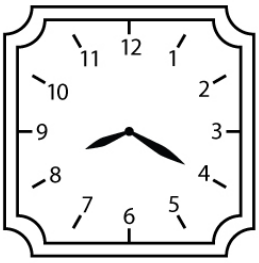

____ : ____

5

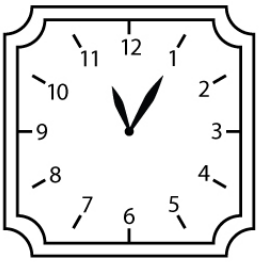

____ : ____

6

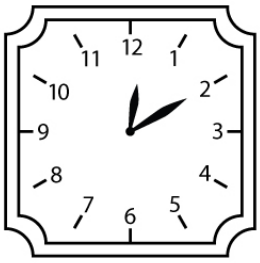

____ : ____

7

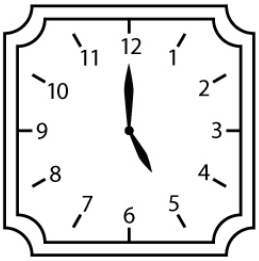

____ : ____

8

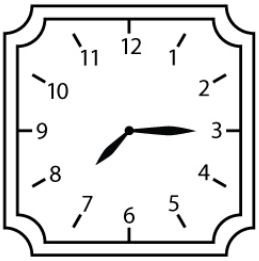

____ : ____

9

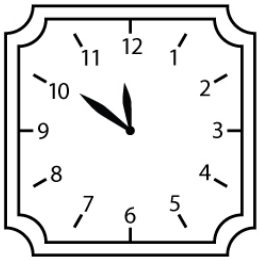

____ : ____

Name : _____

Score : _____ Date : _____

MATH MONKS

Telling Time Worksheet

Answers

1. 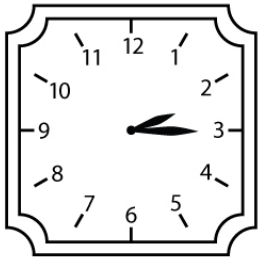

2 : 15

2. 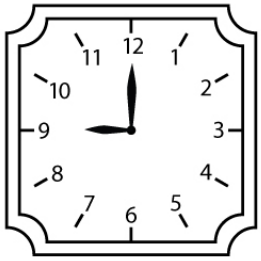

9 : 00

3. 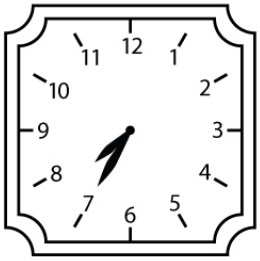

7 : 35

4. 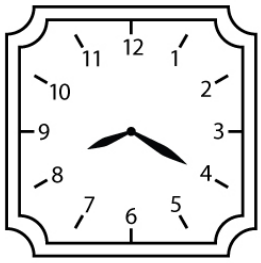

8 : 20

5. 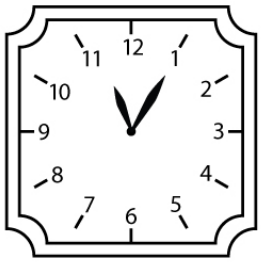

11 : 05

6. 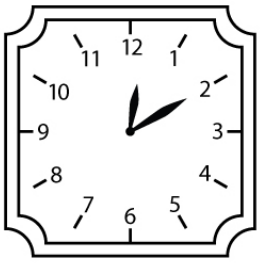

12 : 10

7. 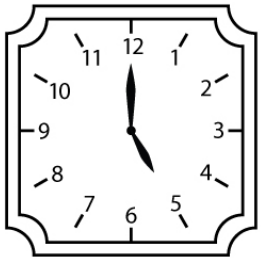

5 : 00

8. 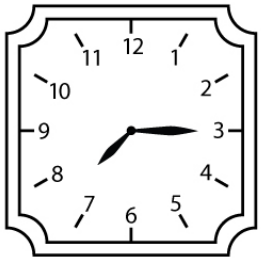

7 : 15

9. 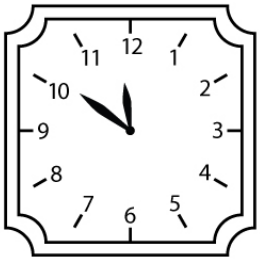

11 : 50