Fractions of a Set

MATH MONKS

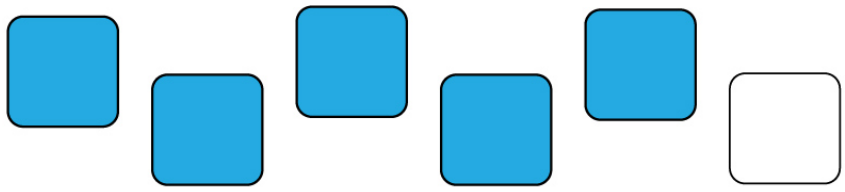

1 What fraction of the total number of squares are blue?

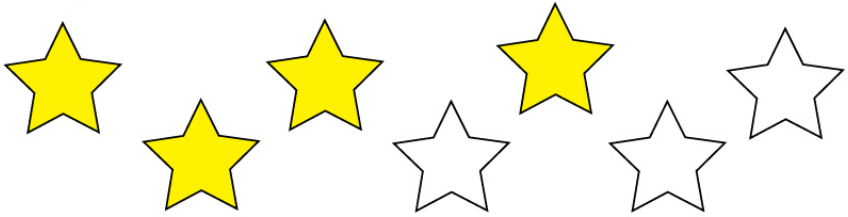

2 What fraction of the total number of stars are yellow?

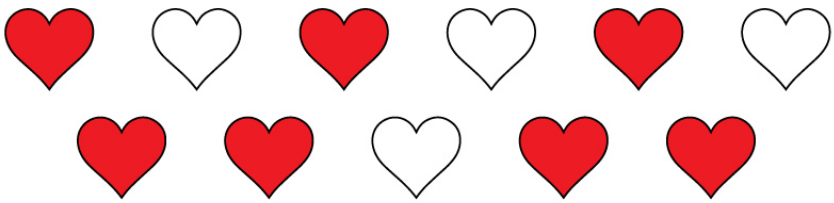

3 What fraction of the total number of hearts are red?

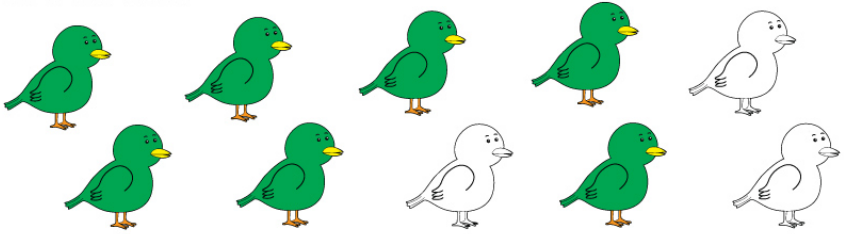

4 What fraction of the total number of birds are white?

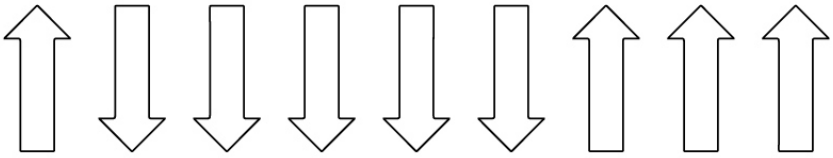

5 What fraction of the total number of arrows point up?

Fractions of a Set

MATH MONKS

Answers.

1 What fraction of the total number of squares are blue? 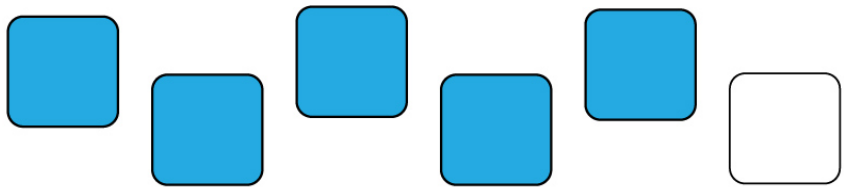	$\frac{5}{6}$
2 What fraction of the total number of stars are yellow? 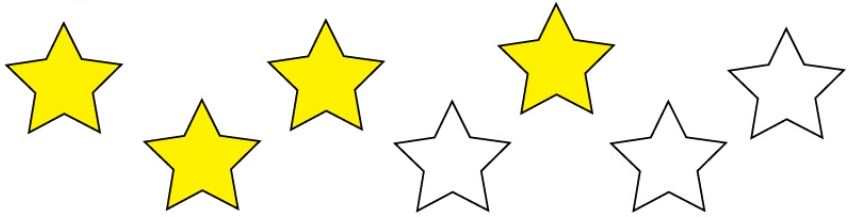	$\frac{4}{7}$
3 What fraction of the total number of hearts are red? 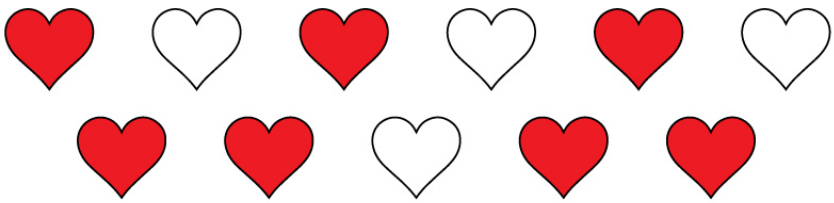	$\frac{7}{11}$
4 What fraction of the total number of birds are white? 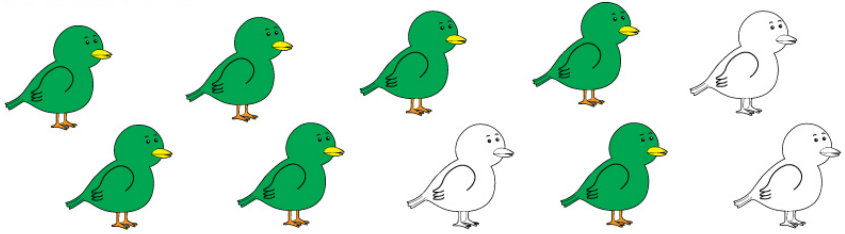	$\frac{7}{10}$
5 What fraction of the total number of arrows point up? 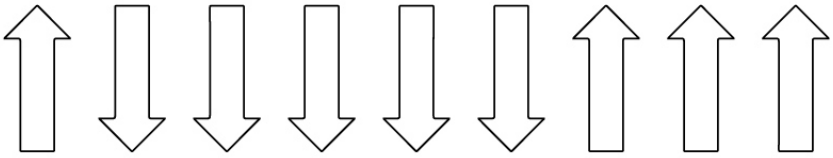	$\frac{4}{9}$