


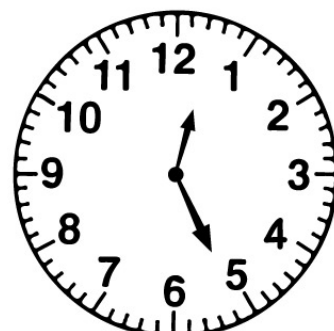






Name : _____

Score : _____

Reading the Clock to Tell the Time

Write the time below each clock.




Name : _____


Score : _____

Reading the Clock to Tell the Time

Answers




2 : 40



5 : 10




11 : 40




1 : 15




8 : 32



12 : 26



2 : 24



11 : 36



5 : 54