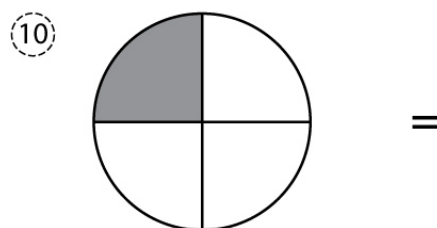
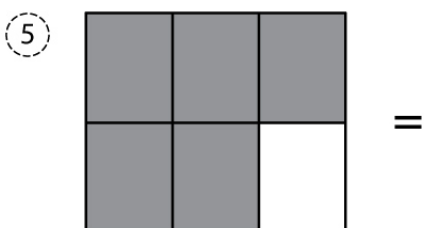
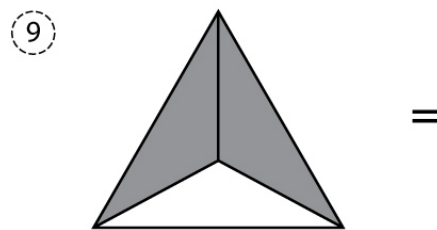
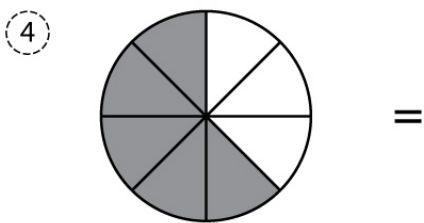
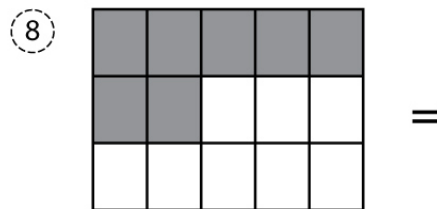
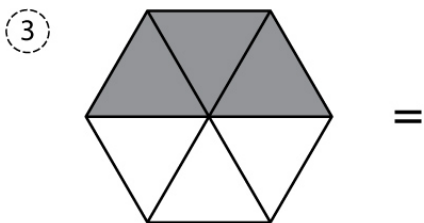

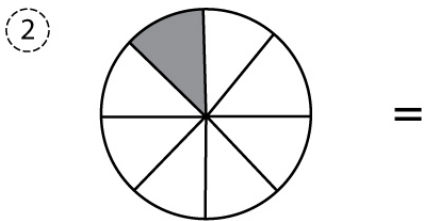
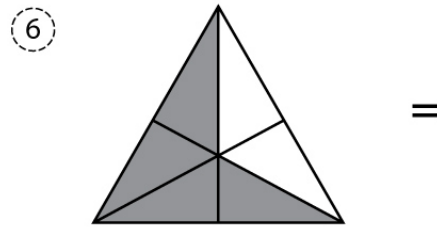
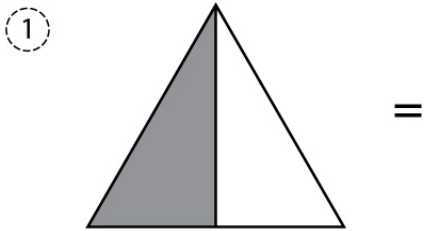


Name : _____

Score : _____

Writing Fractions

What fraction of each shape is grey?



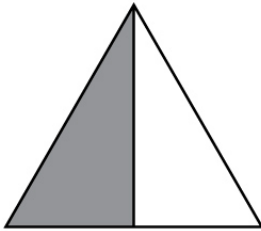
Name : _____

Score : _____

Writing Fractions

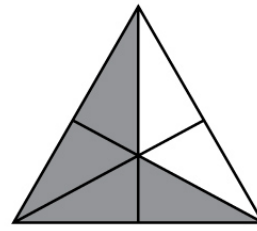
Answers.

①



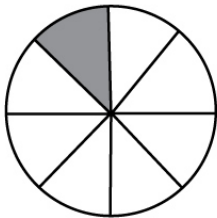
$$= \frac{1}{2}$$

⑥



$$= \frac{4}{6}$$

②



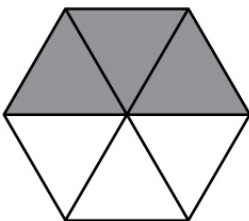
$$= \frac{1}{8}$$

⑦



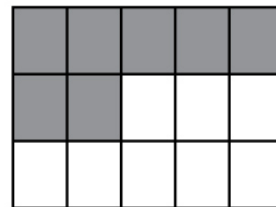
$$= \frac{3}{5}$$

③



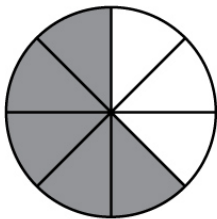
$$= \frac{3}{6}$$

⑧



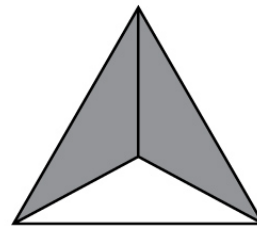
$$= \frac{7}{15}$$

④



$$= \frac{5}{8}$$

⑨



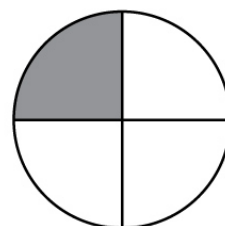
$$= \frac{2}{3}$$

⑤



$$= \frac{5}{6}$$

⑩



$$= \frac{1}{4}$$