Name : _____

MATH MONKS

# Telling Time-Worksheet

Read the time under the clock and draw the hands on the clock.

1

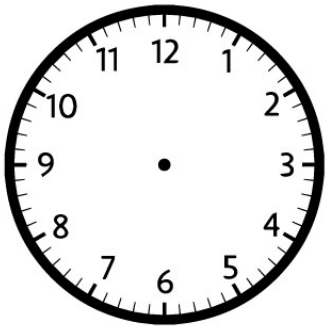

7 : 30

2

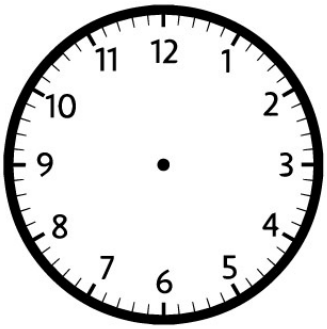

2 : 30

3

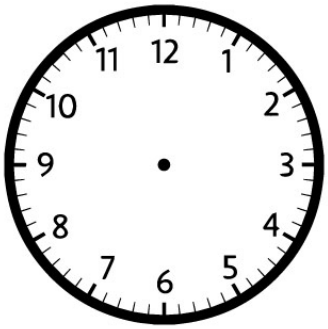

3 : 15

4

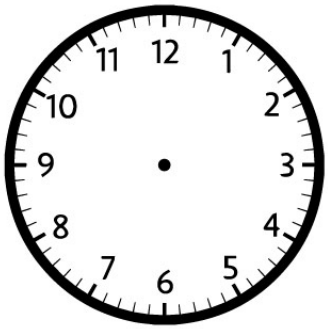

9 : 15

5

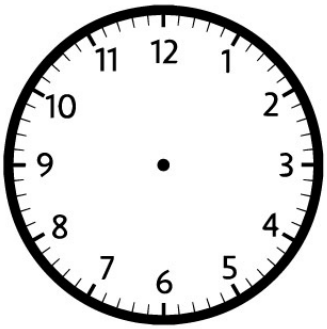

5 : 55

6

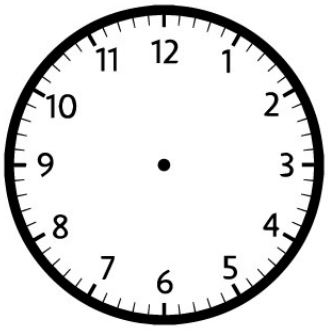

6 : 50

7

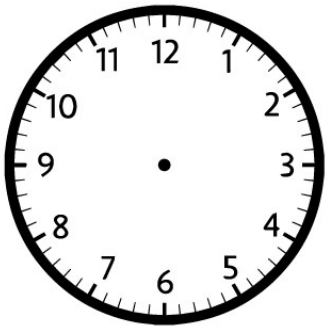

4 : 10

8

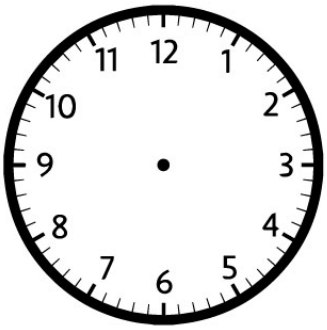

1 : 05

9

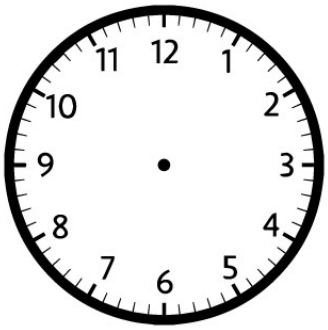

8 : 20

Name : _____

MATH MONKS

# Telling Time-Worksheet

## Answers

1

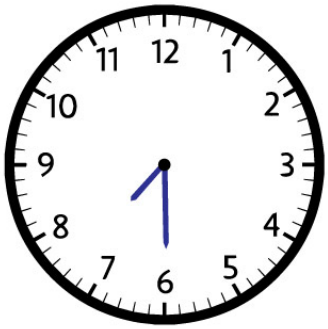

7 : 30

2

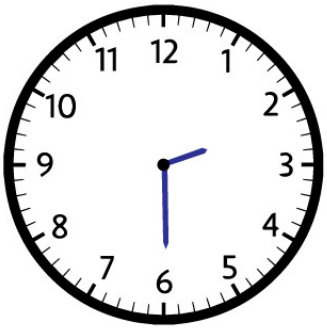

2 : 30

3

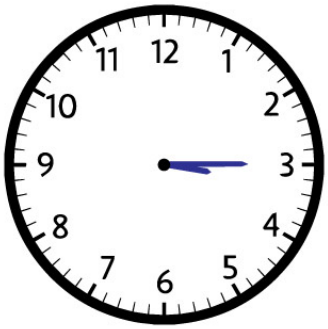

3 : 15

4

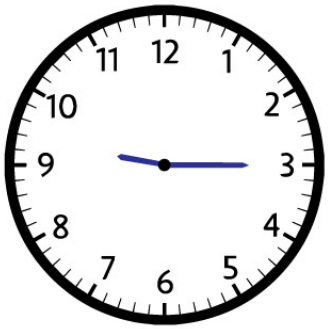

9 : 15

5

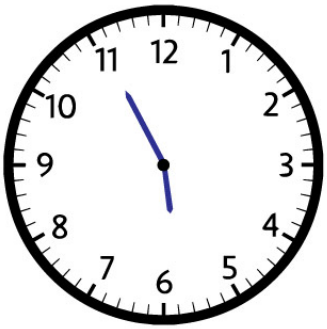

5 : 55

6

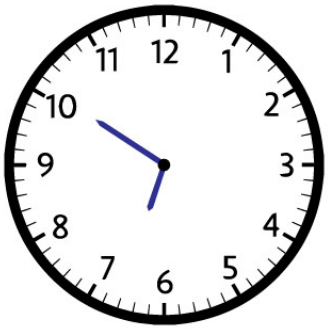

6 : 50

7

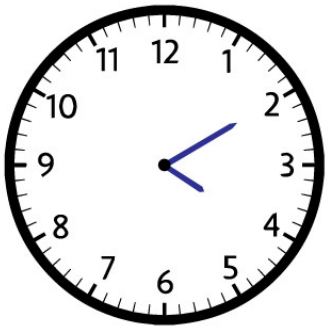

4 : 10

8

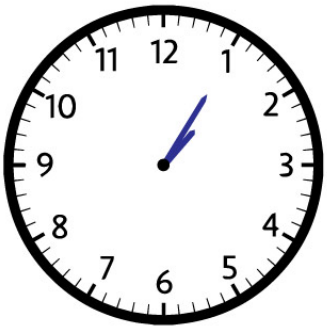

1 : 05

9

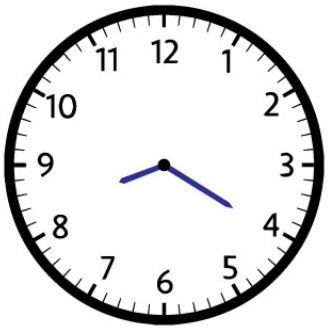

8 : 20