Name : _____

MATH MONKS

Telling Time Worksheet

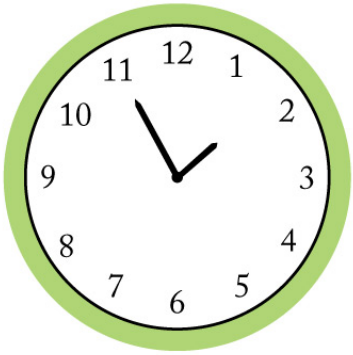

Write the time below each clock.

:

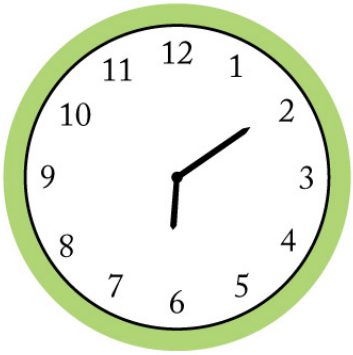

:

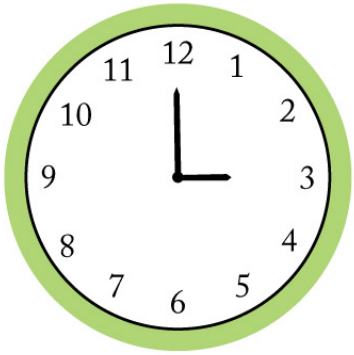

:

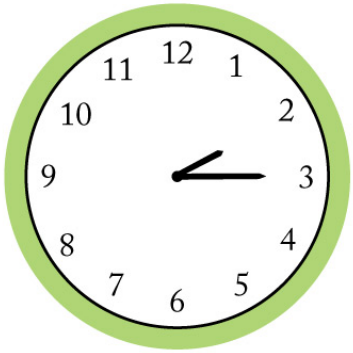

:

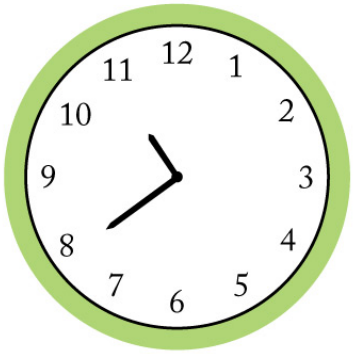

:

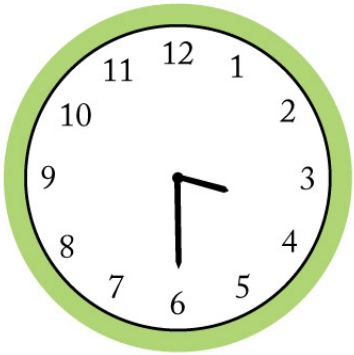

:

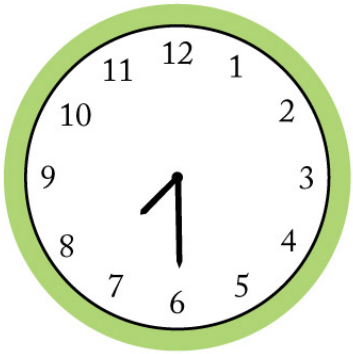

:

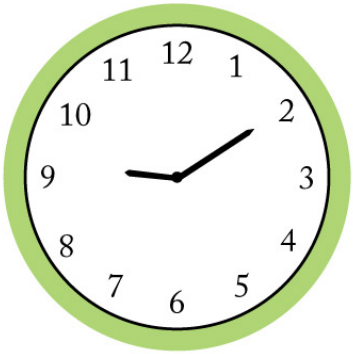

:

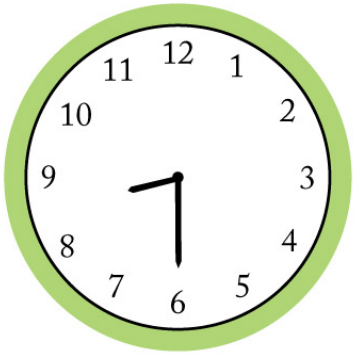

:

Name : _____

MATH MONKS

Telling Time Worksheet

Answers

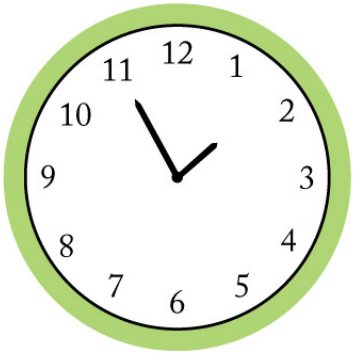

1:55

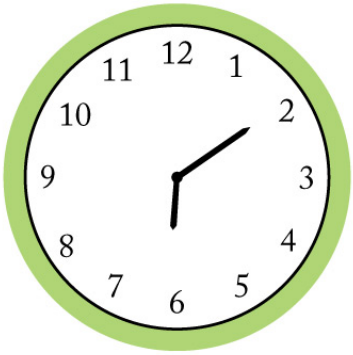

6:10

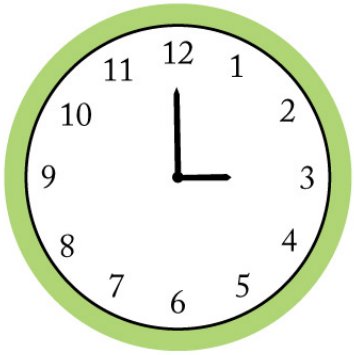

3:00

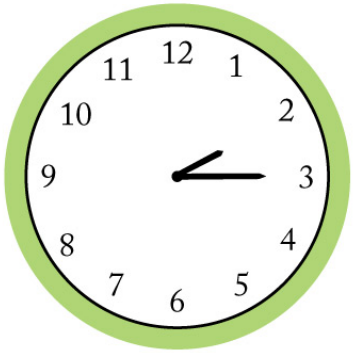

2:15

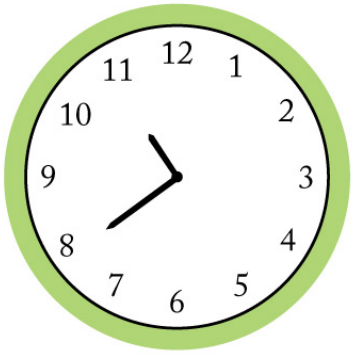

10:40

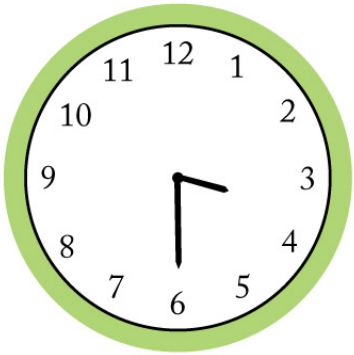

3:30

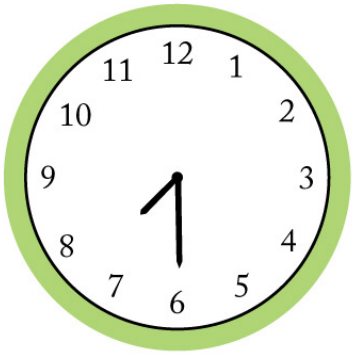

7:30

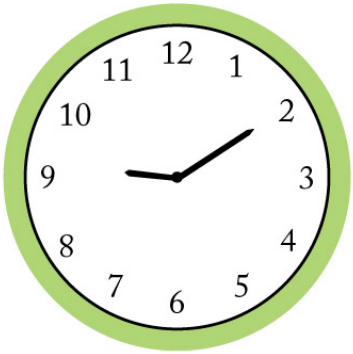

9:10

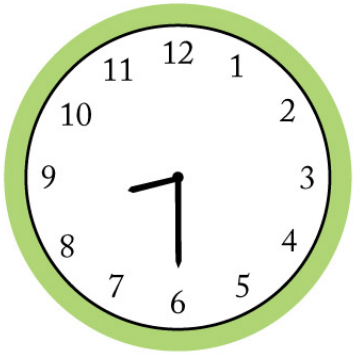

8:30