Name : _____ Date : _____

MATH MONKS

Telling Time to the Hour and Half Hour

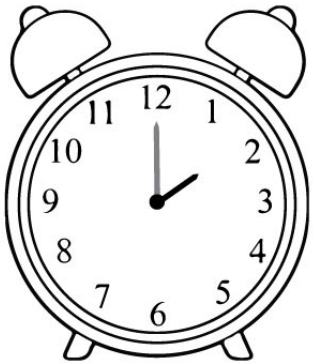

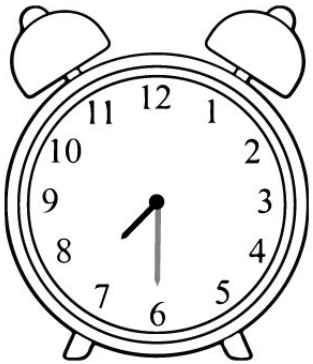

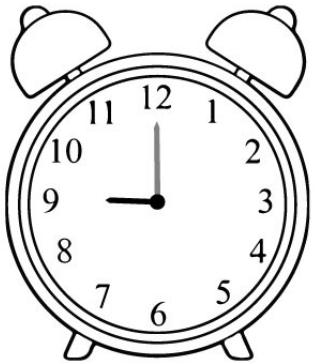

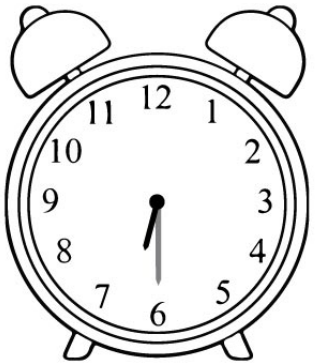

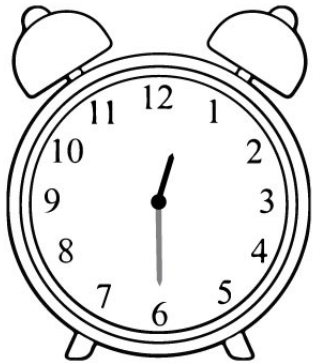

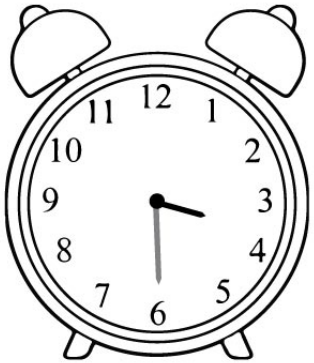

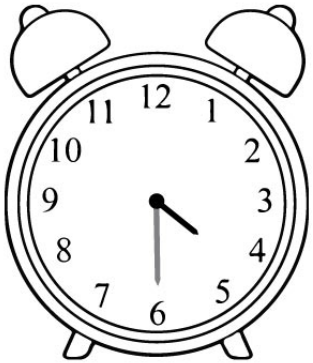

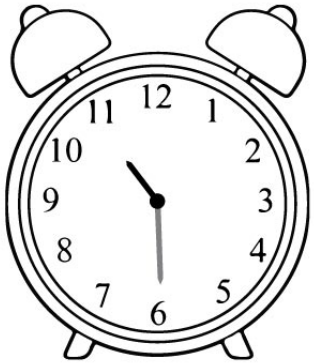

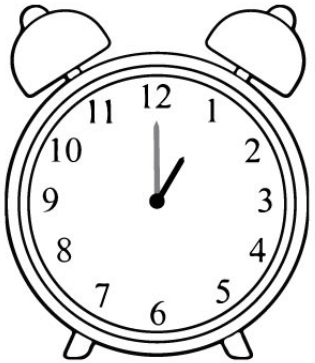

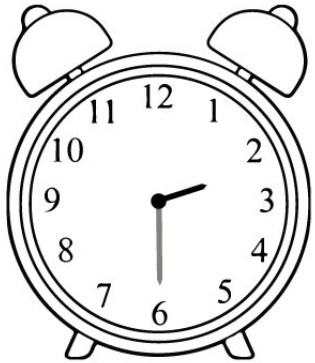

Name : _____ Date : _____

MATH MONKS

Telling Time to the Hour and Half Hour

Answers

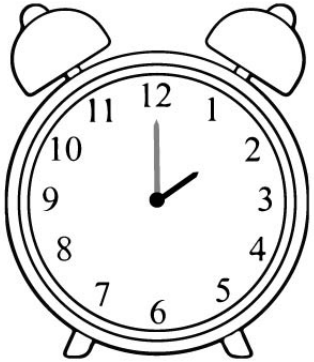

2 : 00

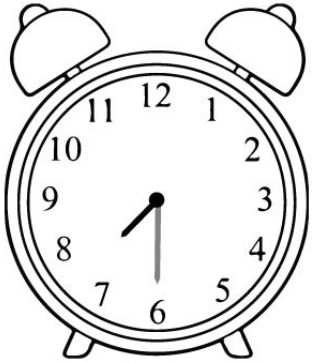

7 : 30

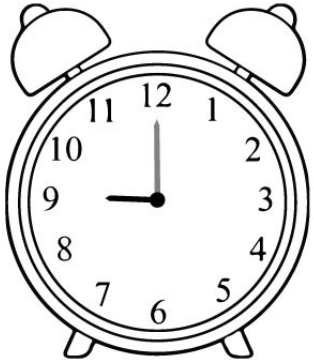

9 : 00

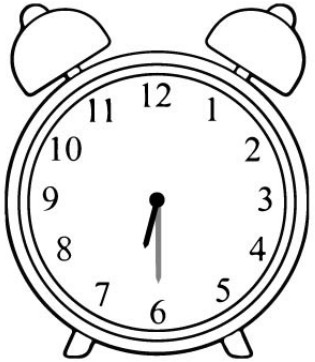

6 : 30

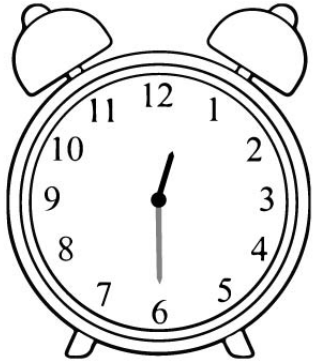

12 : 30

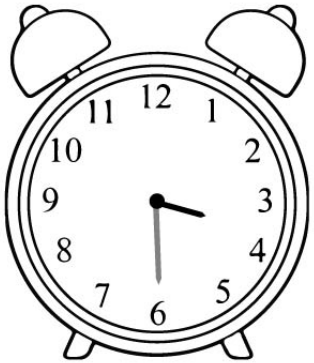

3 : 30

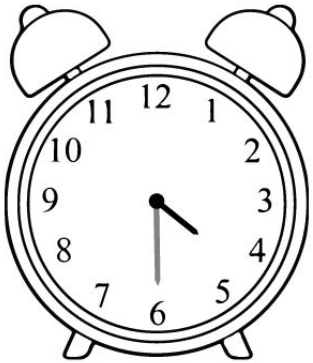

4 : 30

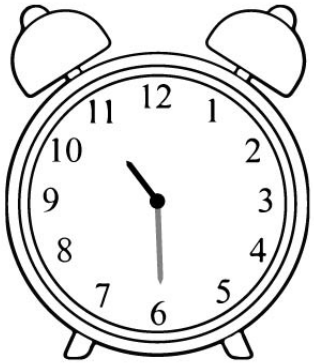

10 : 30

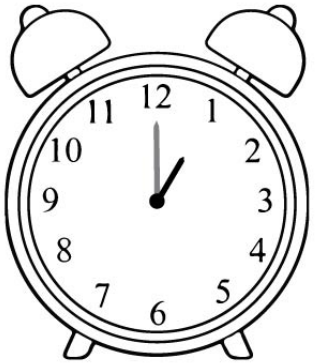

1 : 00

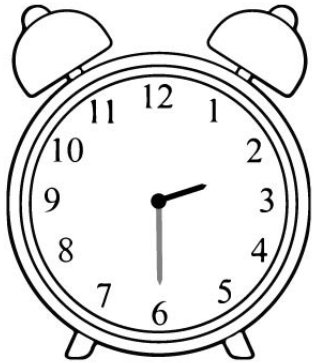

2 : 30