Understanding & Coloring Fractions

MATH MONKS

Color the parts of each shape corresponding to the given fraction.

$\frac{1}{3}$ 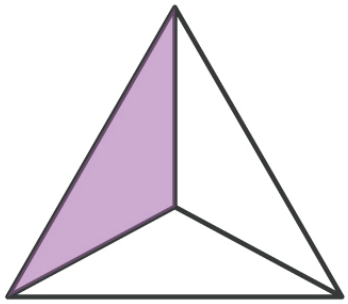	$\frac{3}{8}$ 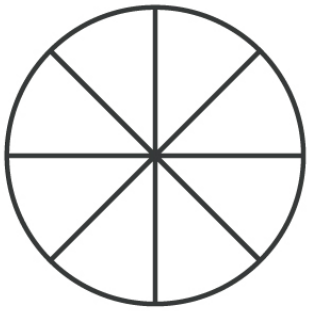
$\frac{5}{8}$ 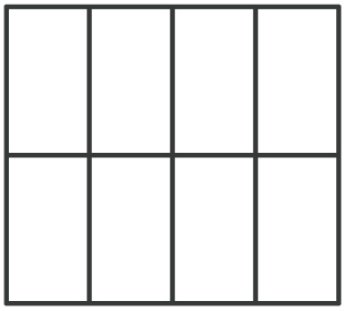	$\frac{2}{6}$ 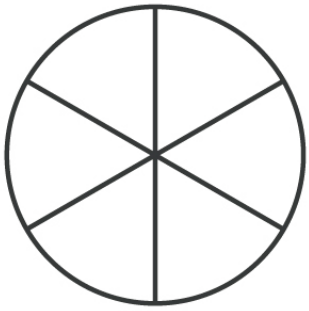
$\frac{1}{4}$ 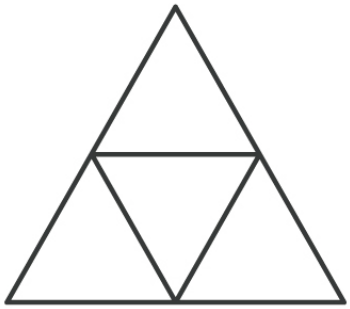	$\frac{4}{7}$ 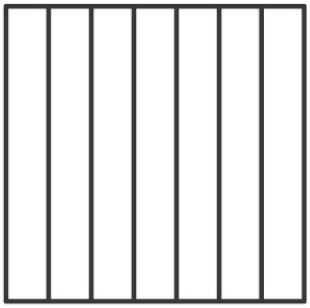
$\frac{4}{6}$ 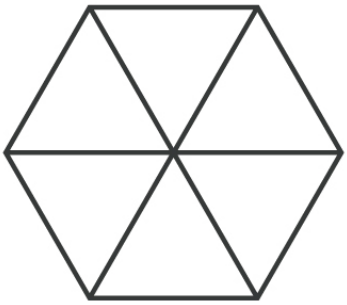	$\frac{2}{8}$ 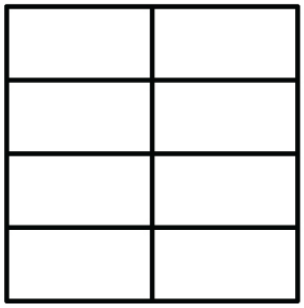
$\frac{6}{10}$ 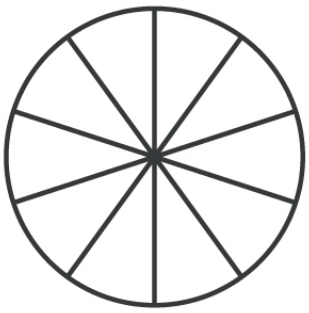	$\frac{5}{6}$ 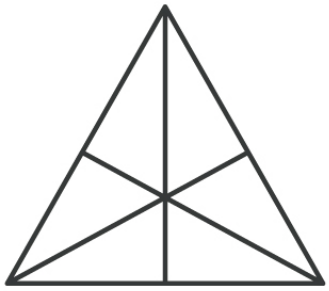

Understanding & Coloring Fractions

MATH MONKS

Answers

$\frac{1}{3}$ 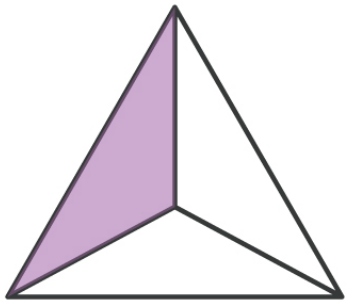	$\frac{3}{8}$ 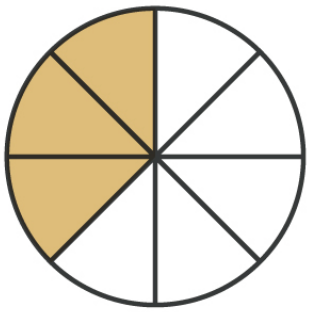
$\frac{5}{8}$ 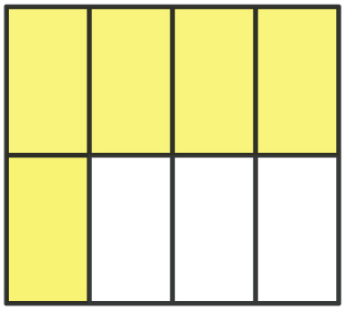	$\frac{2}{6}$ 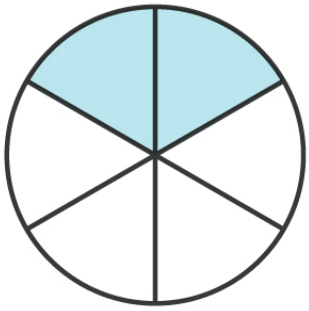
$\frac{1}{4}$ 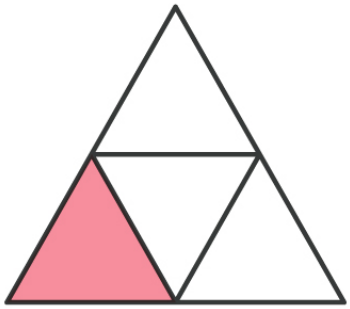	$\frac{4}{7}$ 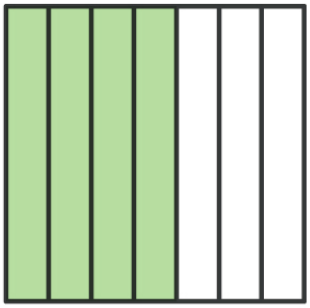
$\frac{4}{6}$ 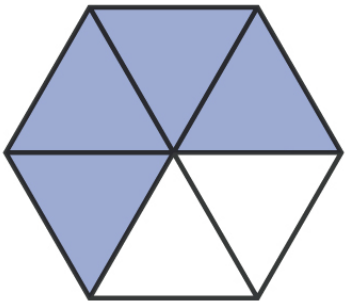	$\frac{2}{8}$ 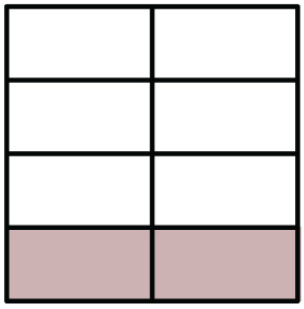
$\frac{6}{10}$ 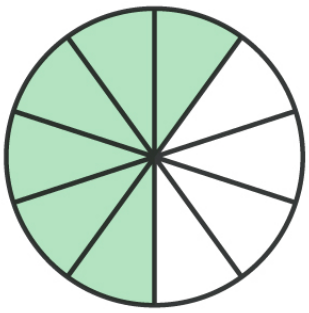	$\frac{5}{6}$ 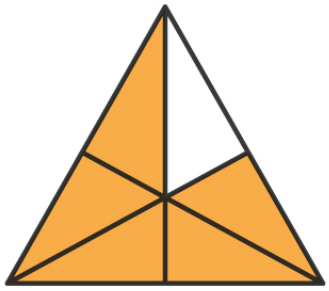