Fractions Greater Than 1

MATH MONKS

Look at the fraction models and write the corresponding improper fractions and mixed numbers.

Fraction Model	Mixed Number	Improper Fraction
Example: 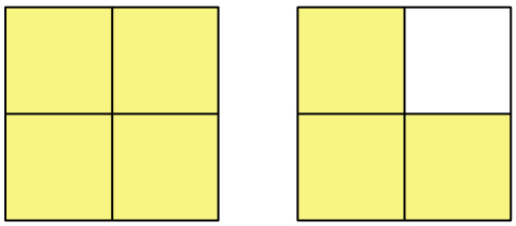	$1\frac{3}{4}$	$\frac{7}{4}$
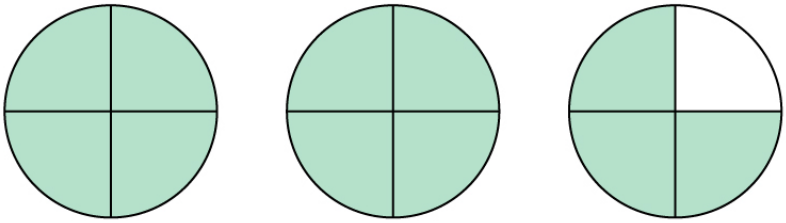		
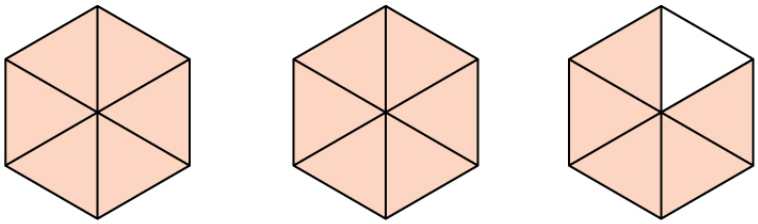		
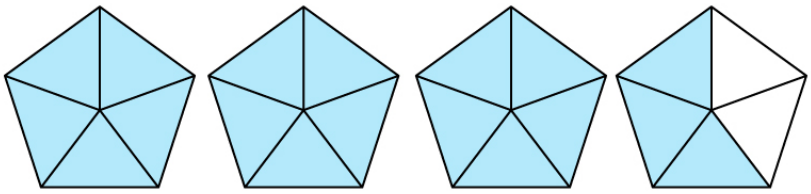		
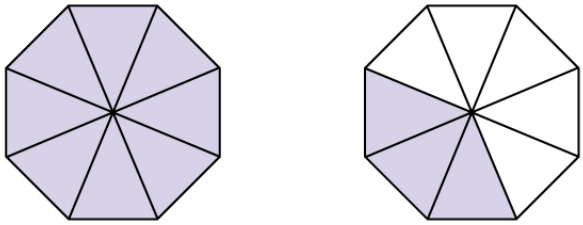		

Fractions Greater Than 1

MATH MONKS

Answers

Fraction Model	Mixed Number	Improper Fraction
Example: 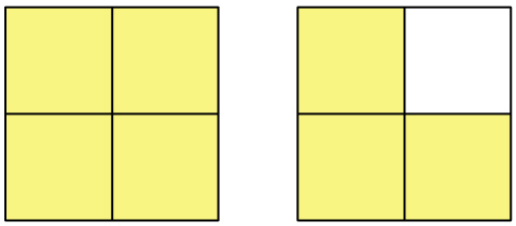	$1\frac{3}{4}$	$\frac{7}{4}$
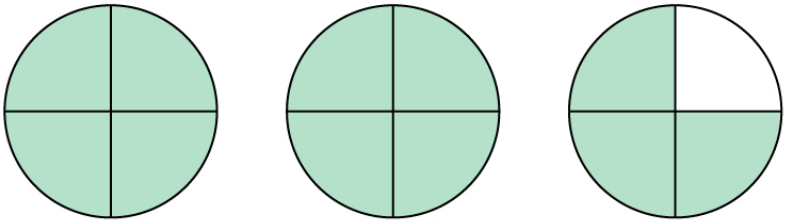	$2\frac{3}{4}$	$\frac{11}{4}$
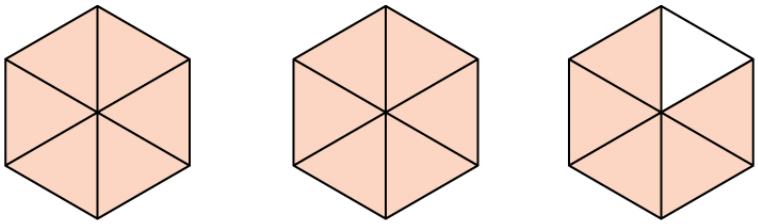	$2\frac{5}{6}$	$\frac{17}{6}$
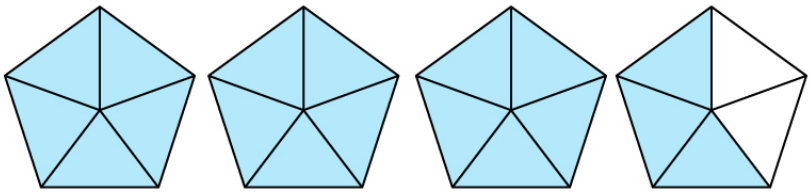	$3\frac{3}{5}$	$\frac{18}{5}$
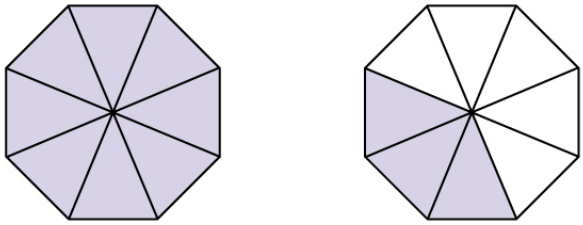	$1\frac{3}{8}$	$\frac{11}{8}$