Name : _____

Score : _____

MATH MONKS

Fractional Part of a Set

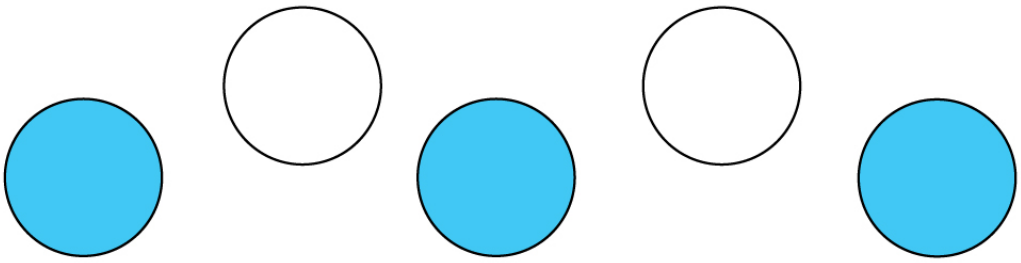

What fraction of the circles are blue?

$\frac{3}{5}$

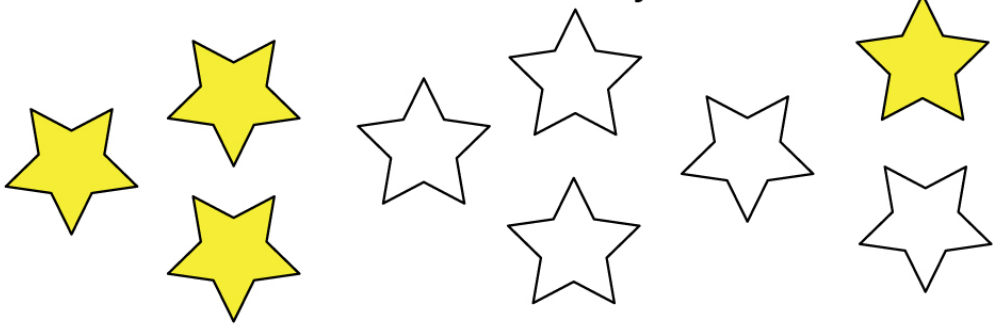

What fraction of the stars are yellow?

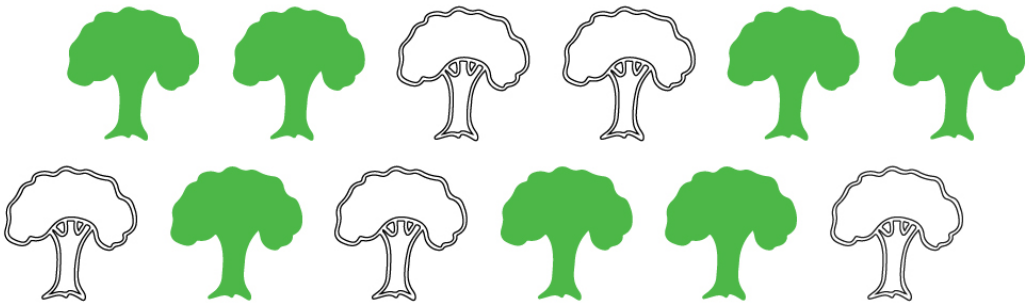

What fraction of the trees are green?

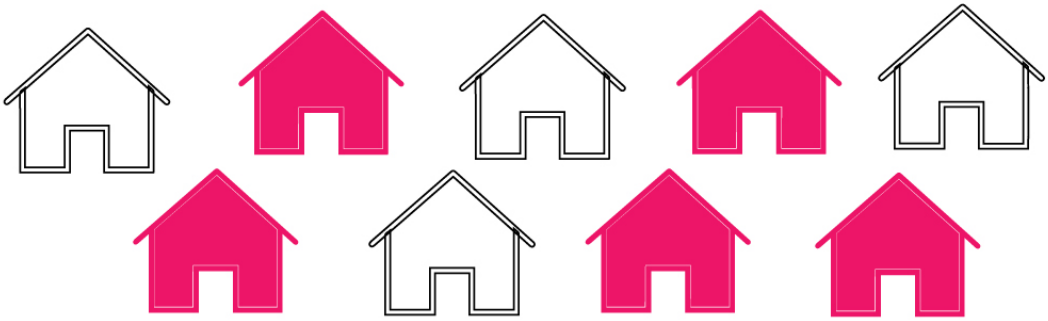

What fraction of the houses are pink?

Name : _____

Score : _____

MATH MONKS

Fractional Part of a Set

Answers

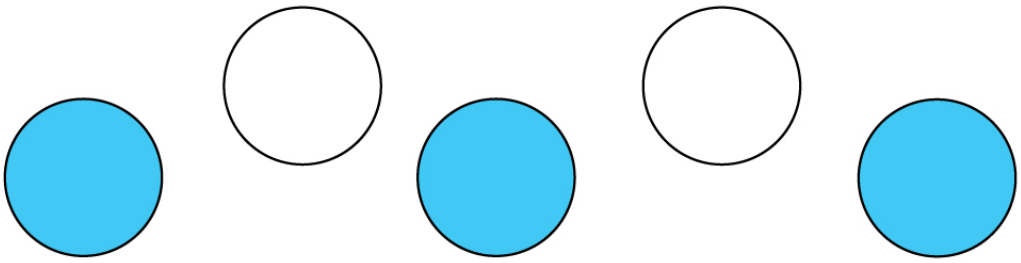

What fraction of the circles are blue?

$\frac{3}{5}$

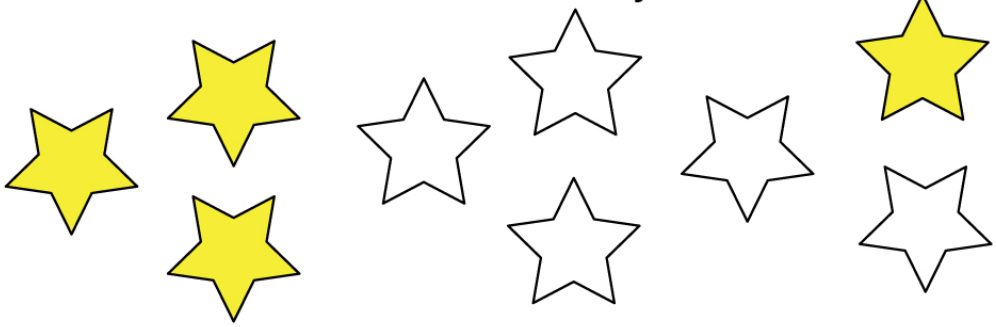

What fraction of the stars are yellow?

$\frac{4}{9}$

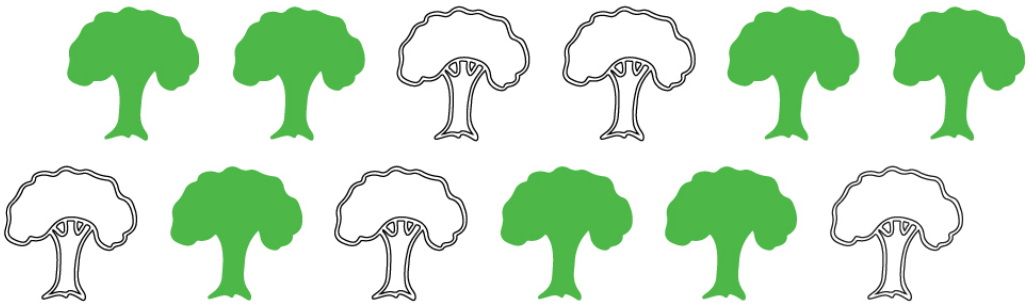

What fraction of the trees are green?

$\frac{7}{12}$

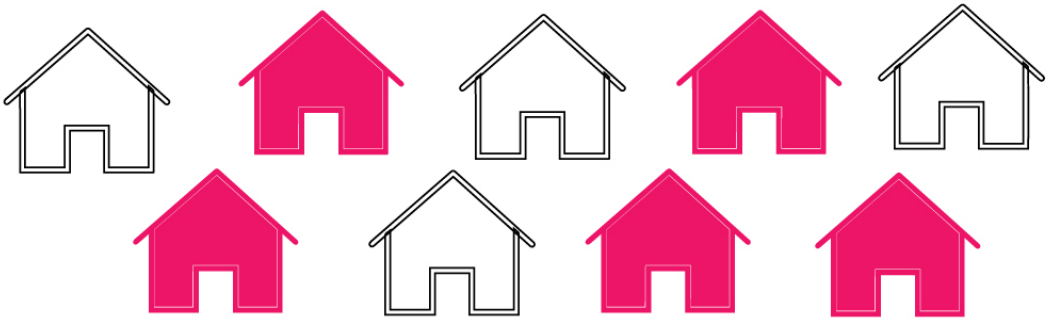

What fraction of the houses are pink?

$\frac{5}{9}$