Elapsed Time

MATH MONKS

Complete the table by writing the time shown on the two clocks and then filling in the elapsed time between them.

Start Time	End Time	Elapsed Time
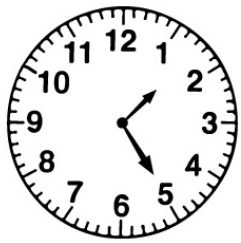 _____	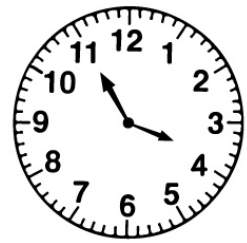 _____	_____
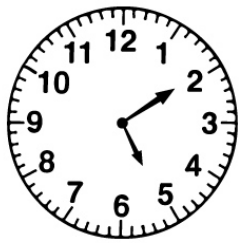 _____	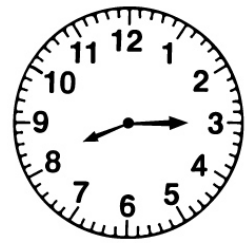 _____	_____
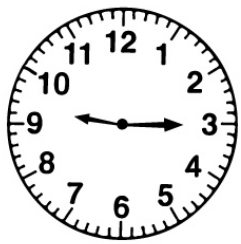 _____	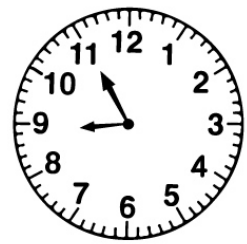 _____	_____
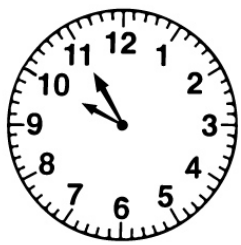 _____	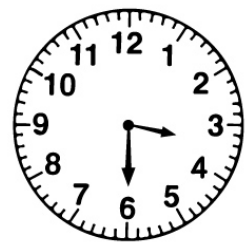 _____	_____

Elapsed Time

Answers

Start Time	End Time	Elapsed Time
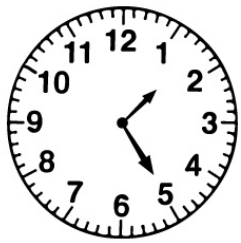 1 : 25	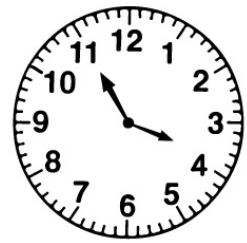 3 : 55	2 : 30
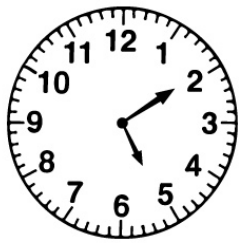 5 : 10	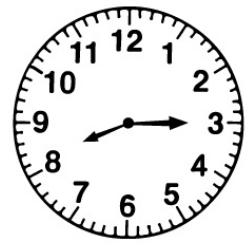 8 : 15	3 : 05
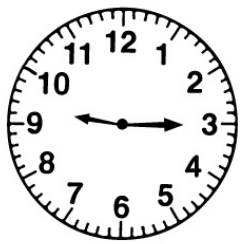 9 : 15	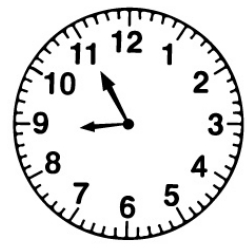 8 : 55	11 : 40
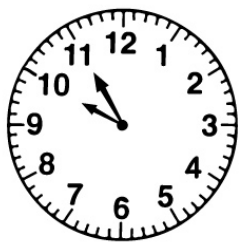 9 : 55	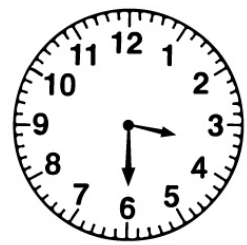 3 : 30	5 : 35