Elapsed Time - Within an Hour

MATH MONKS

Work out the elapsed time between each pair of clocks.

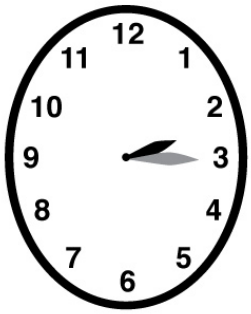

and

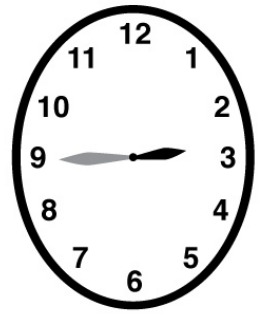

_____ minutes

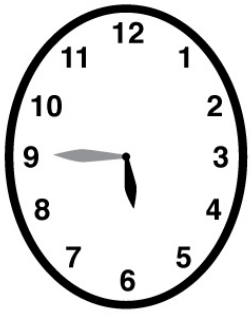

and

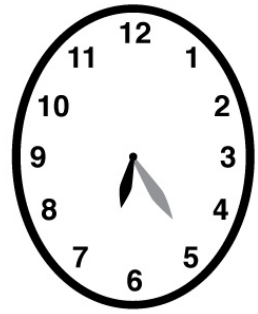

_____ minutes

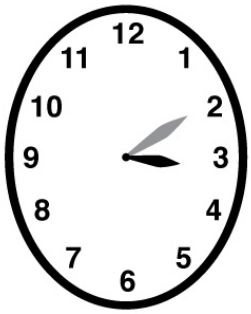

and

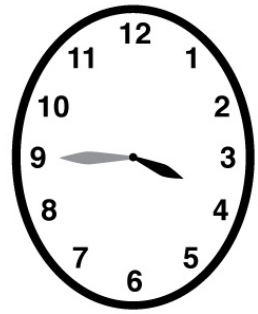

_____ minutes

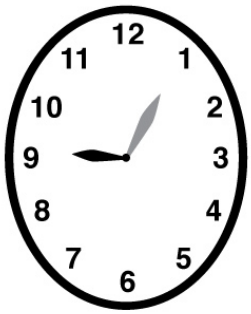

and

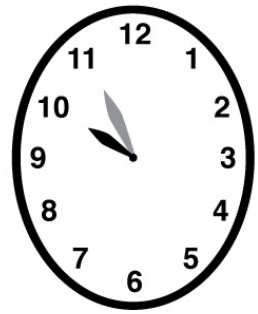

_____ minutes

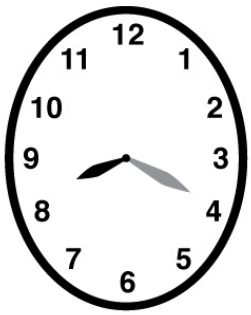

and

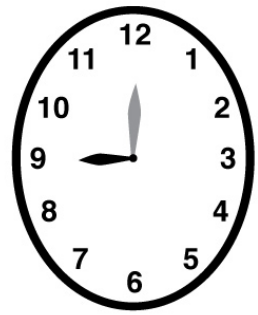

_____ minutes

Elapsed Time - Within an Hour

MATH MONKS

Answers

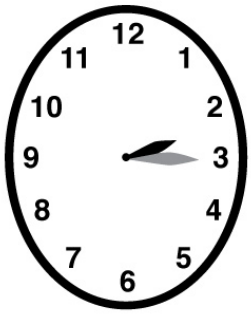

and

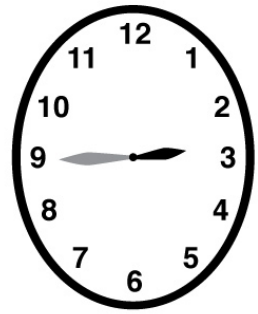

30 minutes

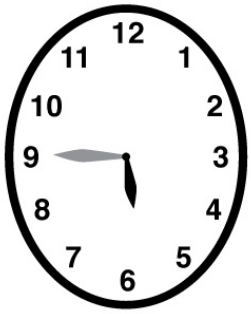

and

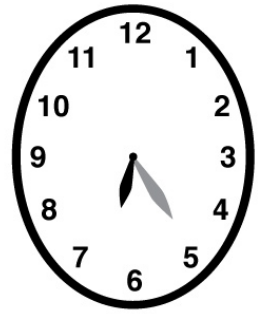

40 minutes

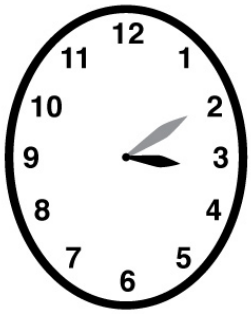

and

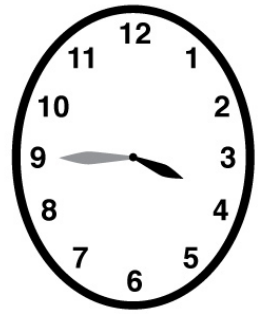

35 minutes

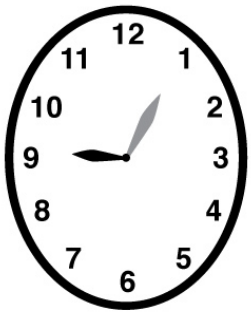

and

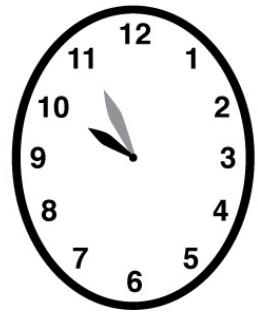

50 minutes

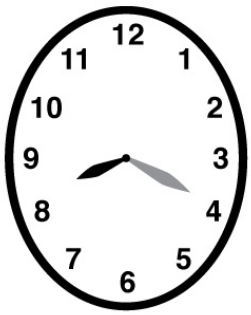

and

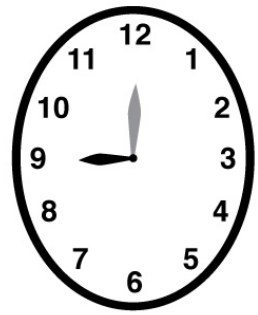

40 minutes