Name : _____

MATH MONKS

Calculating Elapsed Time

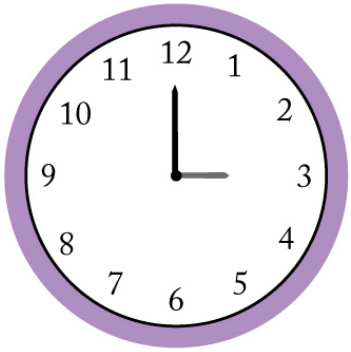

Write the time difference between 'NOW' and 'LATER.'

NOW

LATER

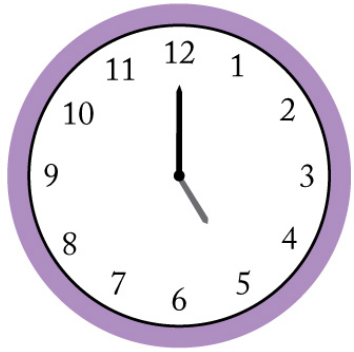

Elapsed Time

_____

____ o'clock

____ o'clock

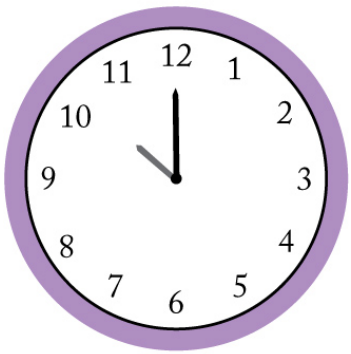

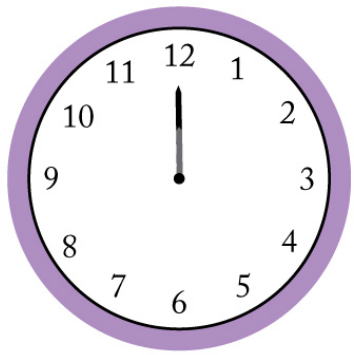

Elapsed Time

_____

____ o'clock

____ o'clock

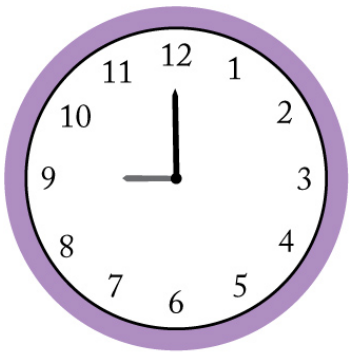

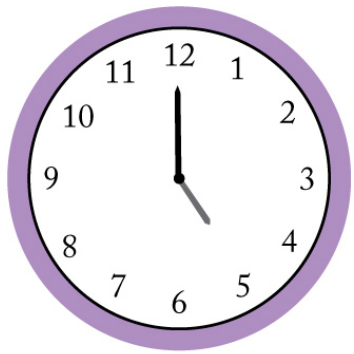

Elapsed Time

_____

____ o'clock

____ o'clock

Name : _____

MATH MONKS

Calculating Elapsed Time

Answers

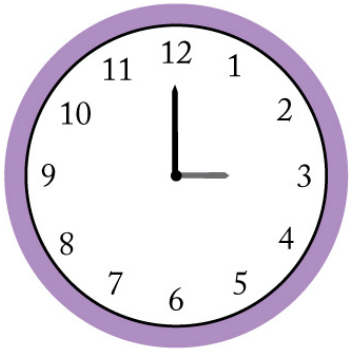

NOW

3 o'clock

Elapsed Time

2 hours

LATER

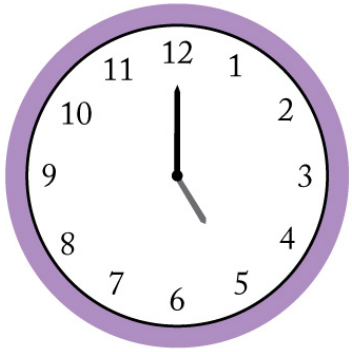

5 o'clock

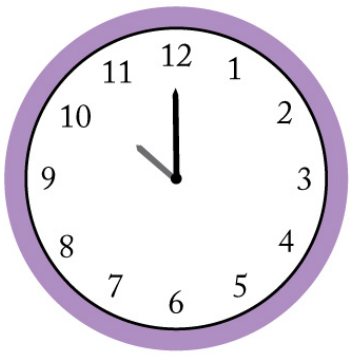

10 o'clock

Elapsed Time

2 hours

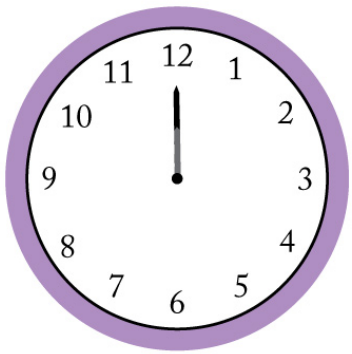

12 o'clock

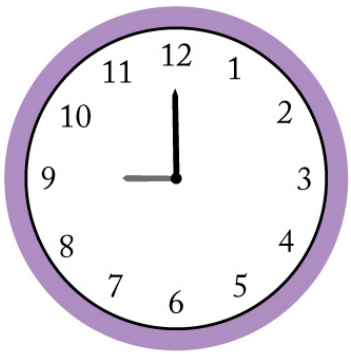

9 o'clock

Elapsed Time

8 hours

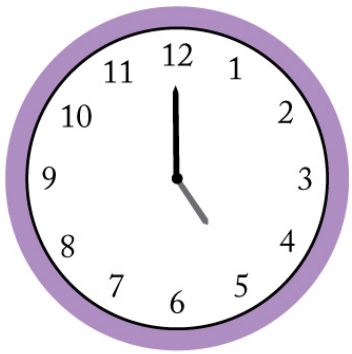

5 o'clock