Finding Missing Numbers in a Sequence

MATH MONKS

Write the missing numbers.

2			5				9		11
14				18			21		
20			23			26	27		29
39				43	44			47	
58			61	62		64			
83			86			89			92
12							19		21
25		27		29					

Finding Missing Numbers in a Sequence

MATH MONKS

Answers

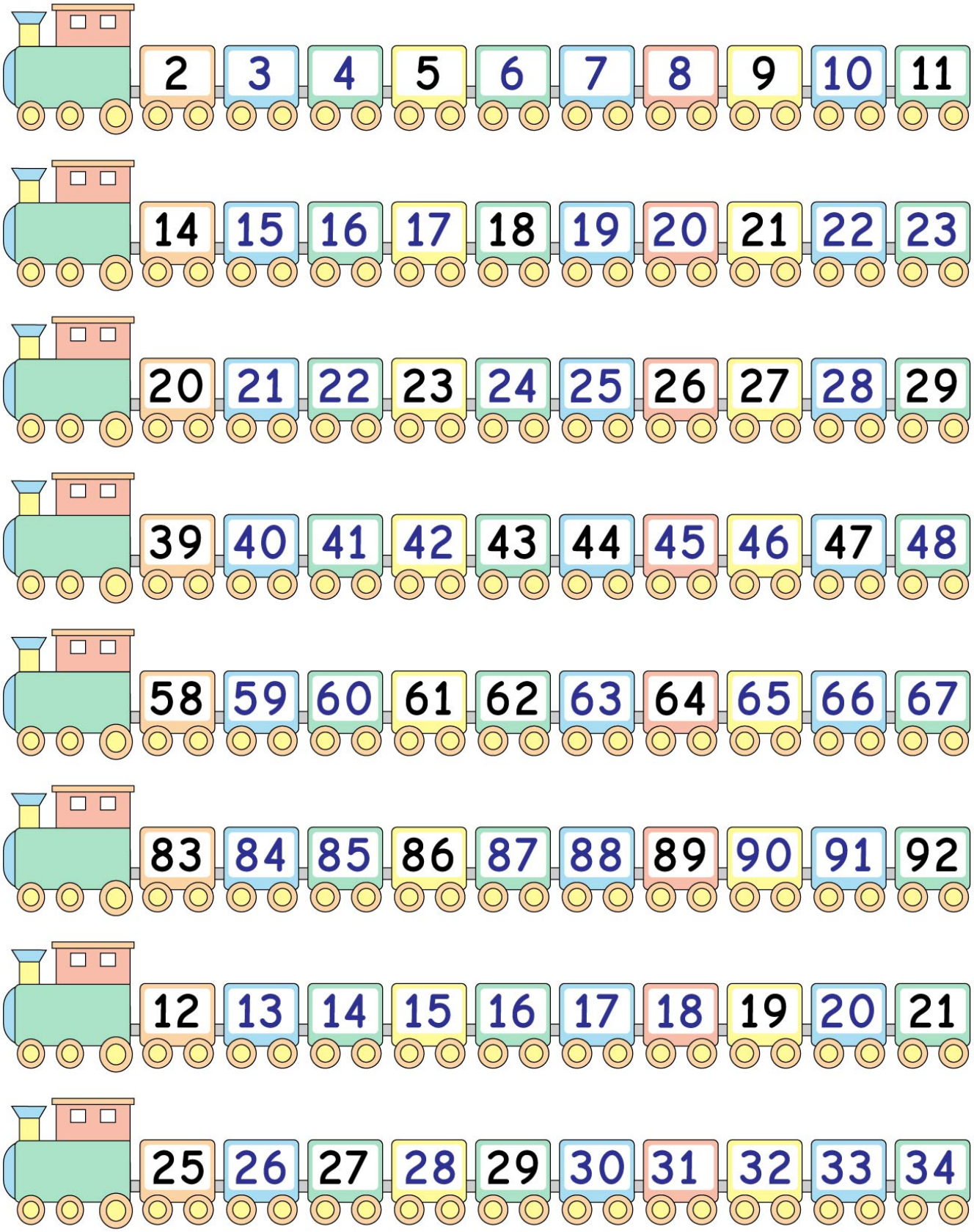