Name : _____

MATH MONKS

Counting Coins

Count each set of coins and write the total amount in the box.

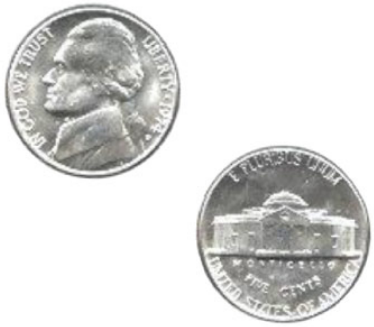

¢

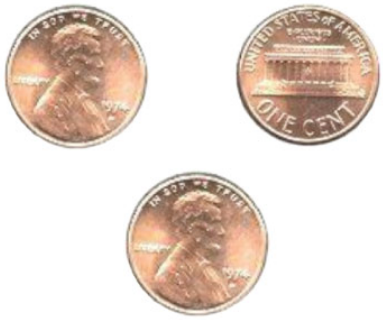

¢

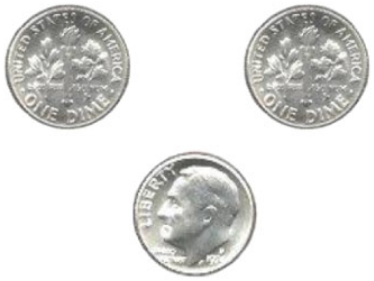

¢

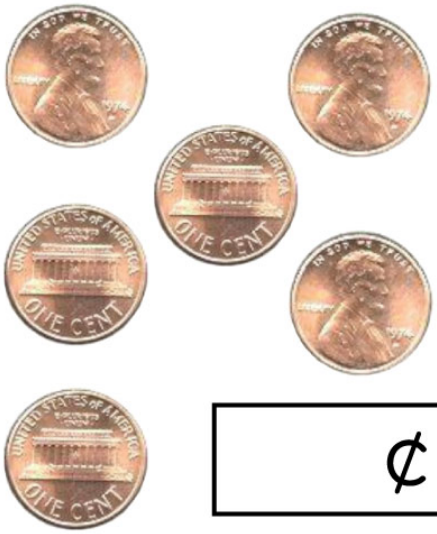

¢

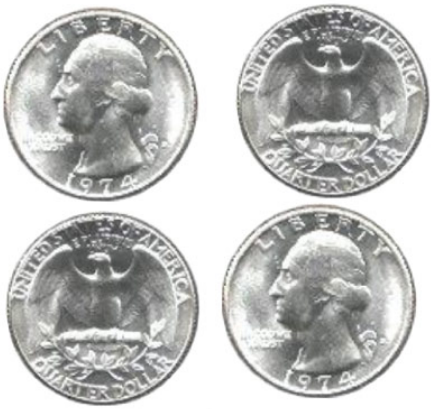

¢

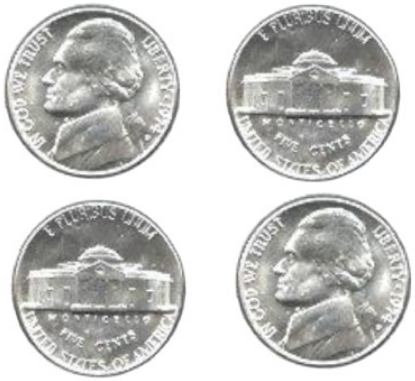

¢

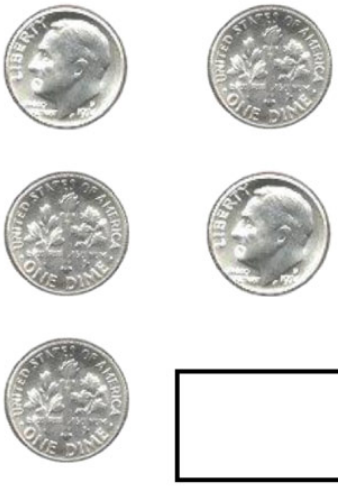

¢

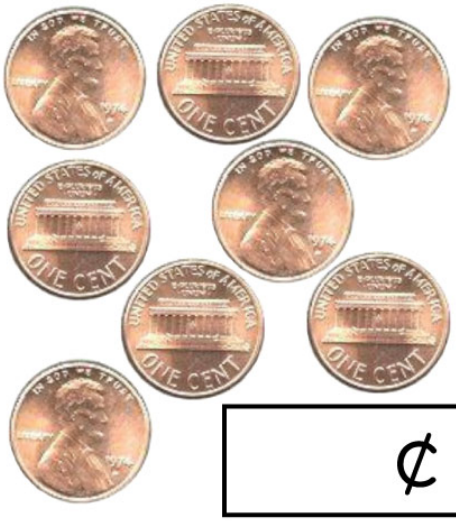

¢

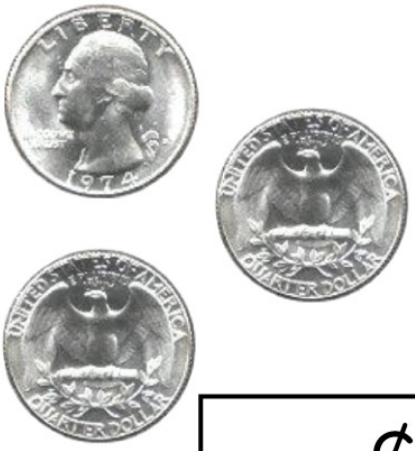

¢

Name : _____

MATH MONKS

Counting Coins

Answers

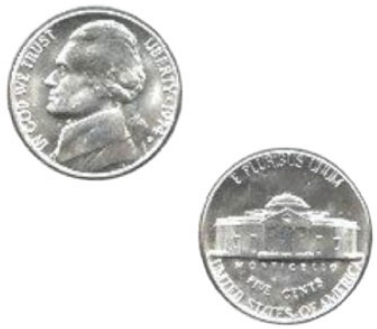

10¢

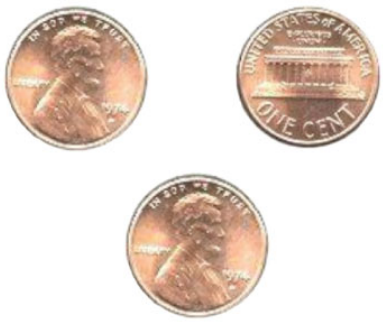

3¢

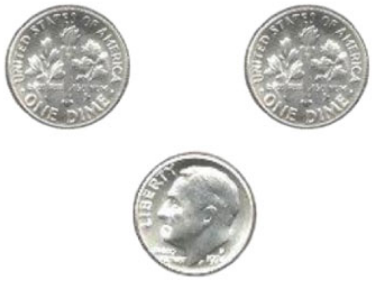

30¢

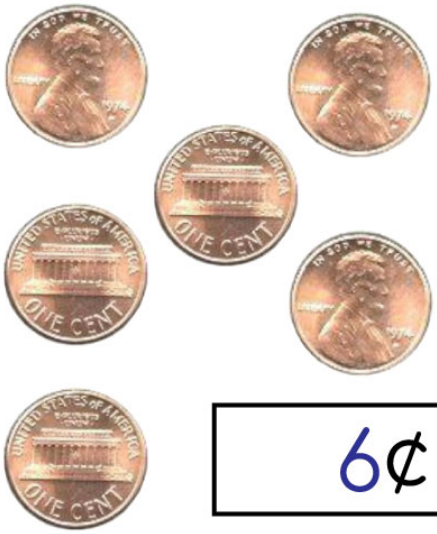

6¢

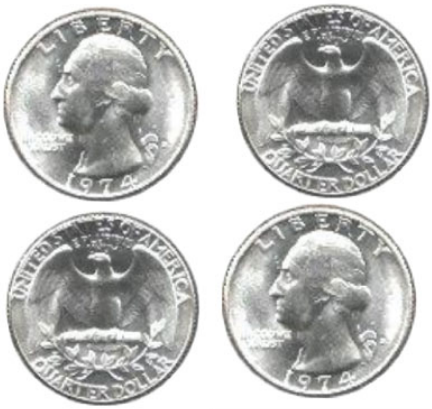

100¢

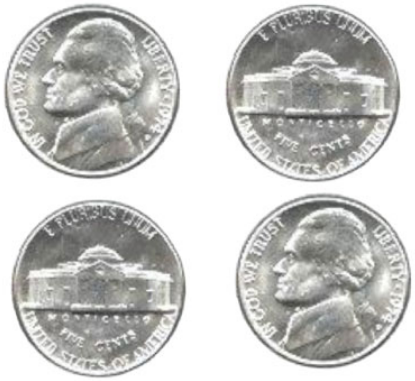

20¢

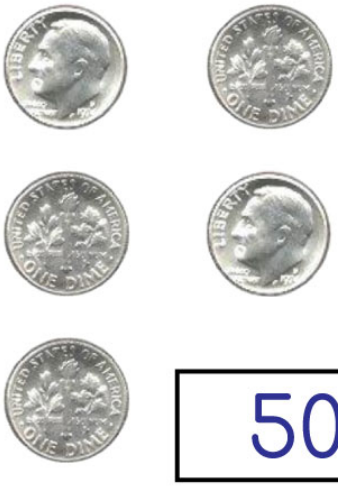

50¢

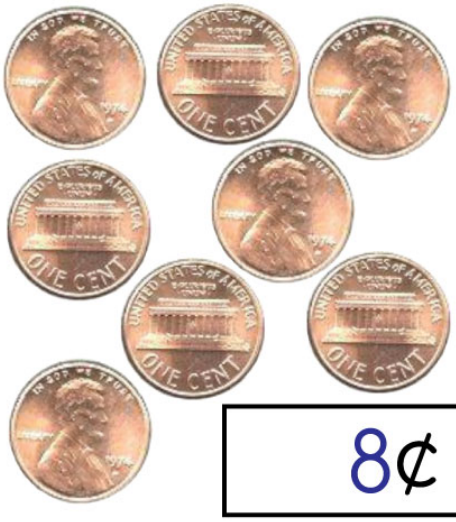

8¢

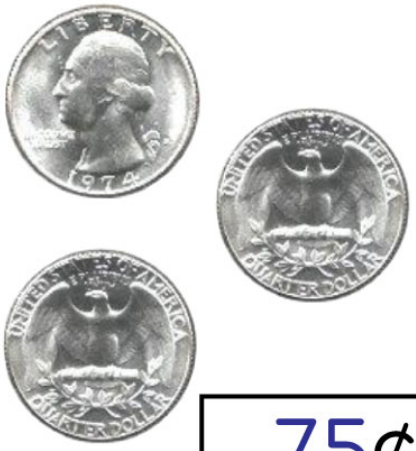

75¢