Learning to Count Money

MATH MONKS

Count the coins and tick the correct answer based on their values.

1

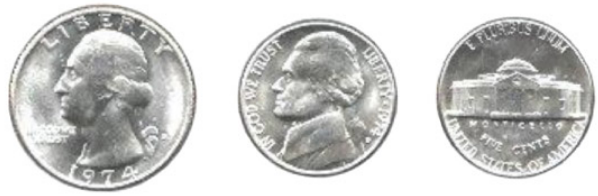

25¢	35¢	30¢

2

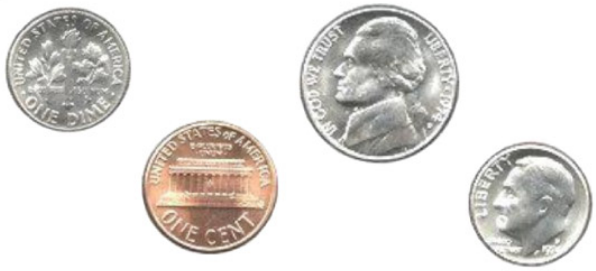

25¢	27¢	26¢

3

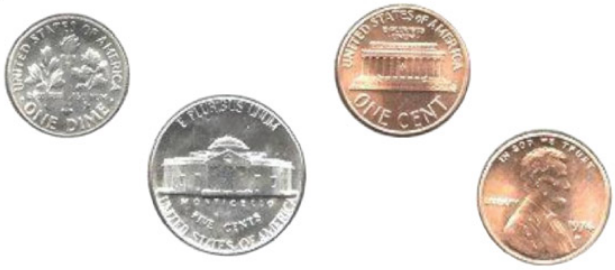

17¢	19¢	15¢

4

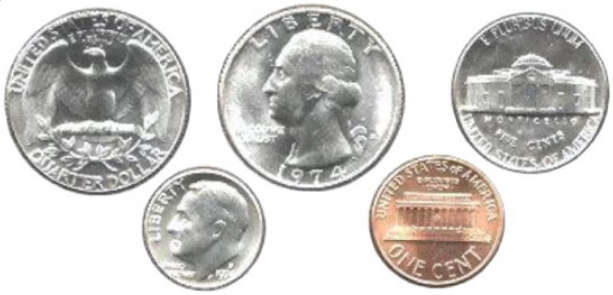

60¢	66¢	68¢

5

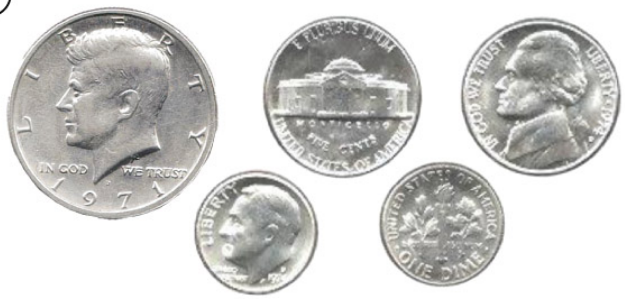

80¢	66¢	69¢

Learning to Count Money

MATH MONKS

Answers

1

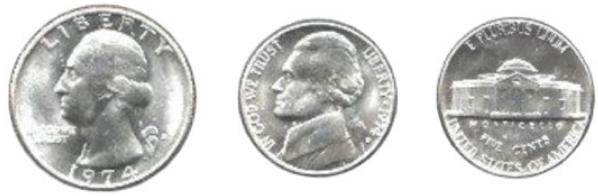

25¢ | 35¢ ✓ | 30¢

2

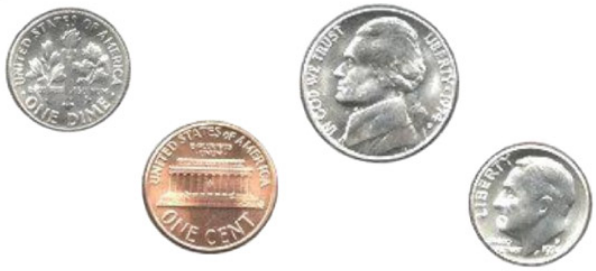

25¢ | 27¢ | 26¢ ✓

3

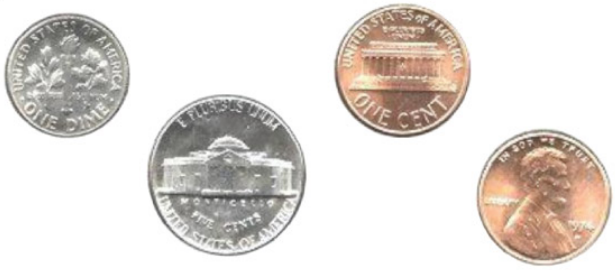

17¢ ✓ | 19¢ | 15¢

4

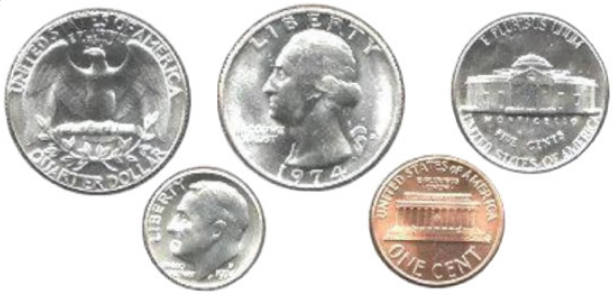

60¢ | 66¢ ✓ | 68¢

5

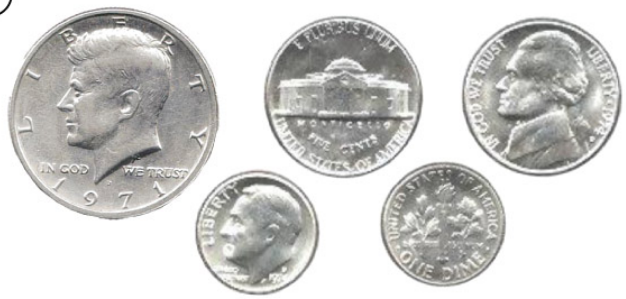

80¢ ✓ | 66¢ | 69¢