Identifying Coins

MATH MONKS

Name each coin using the word bank below.

Quarter Dime Nickel Penny

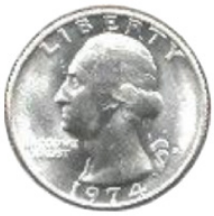	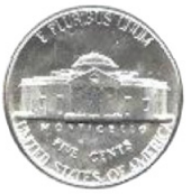	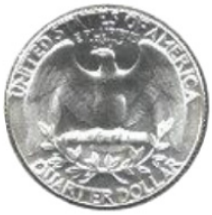	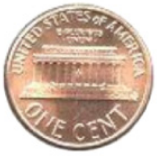
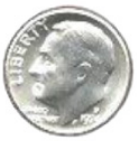	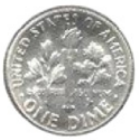	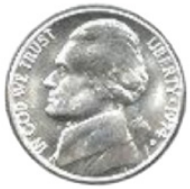	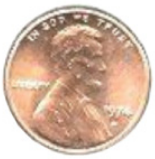

What is the value of each given coin in cents (¢)?

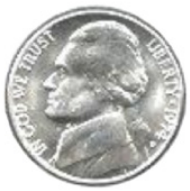	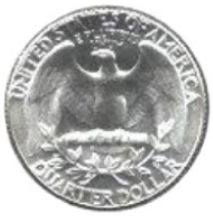	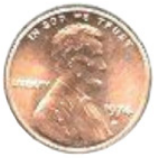	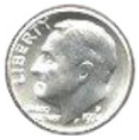
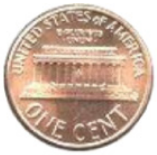	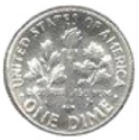	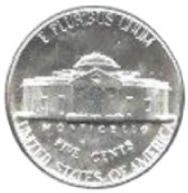	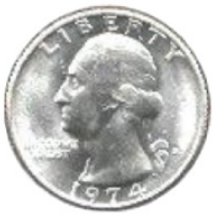

Identifying Coins

MATH MONKS

Answers

Quarter Dime Nickel Penny

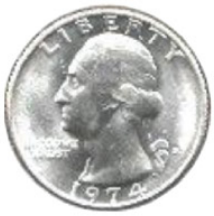	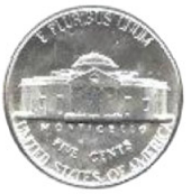	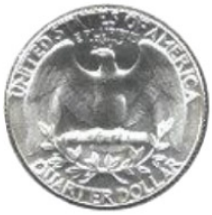	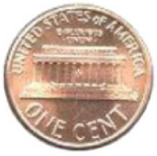
Quarter	Nickel	Quarter	Penny
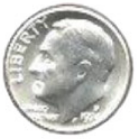	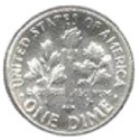	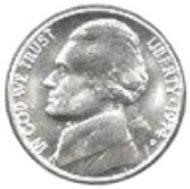	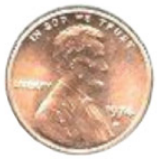
Dime	Dime	Nickel	Penny

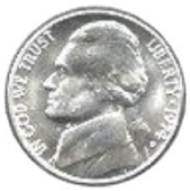	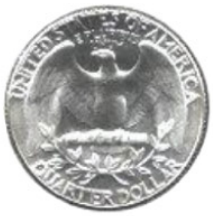	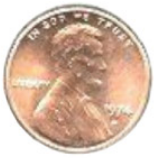	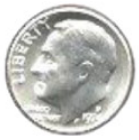
5¢	25¢	1¢	10¢
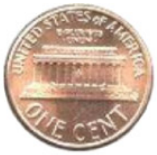	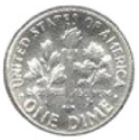	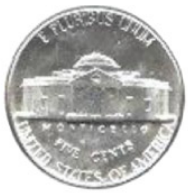	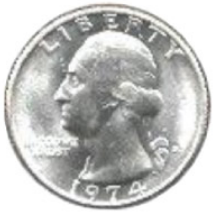
1¢	10¢	5¢	25¢