Counting Money

Coins and Bills

Calculate the amount of money shown in each group.

Money	Cents (¢)	Dollar ($)
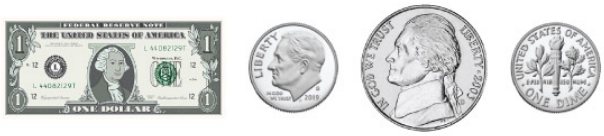		
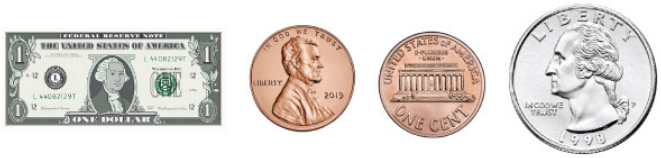		
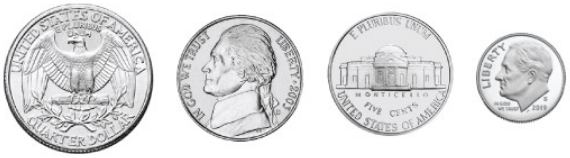		
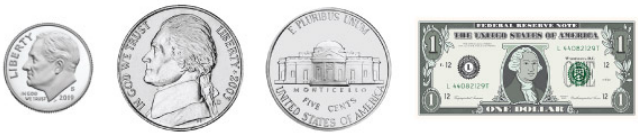		
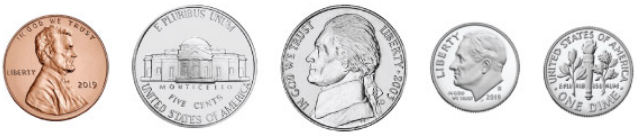		
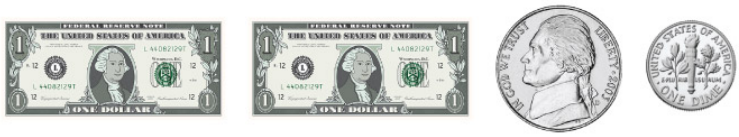		
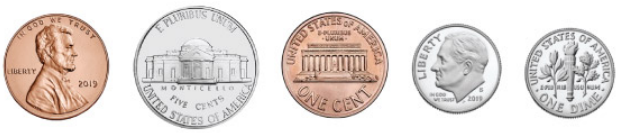		
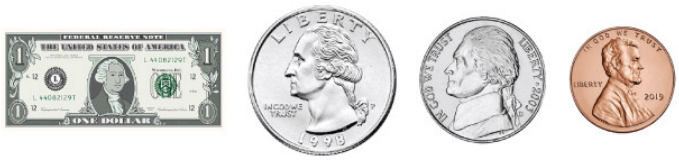		

Counting Money

Coins and Bills

Answers

Money	Cents (¢)	Dollar ($)
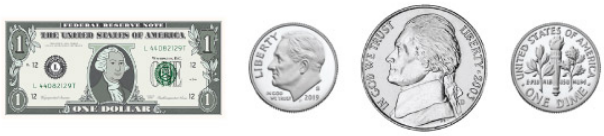	125¢	$1.25
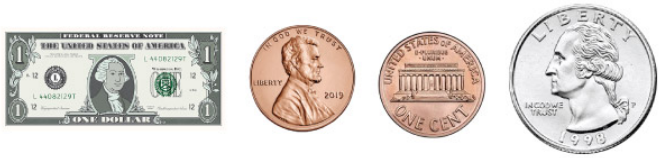	127¢	$1.27
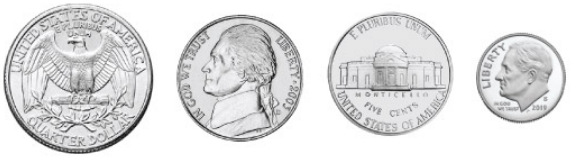	45¢	$0.45
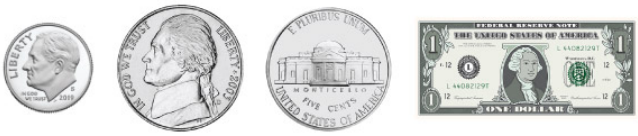	120¢	$1.20
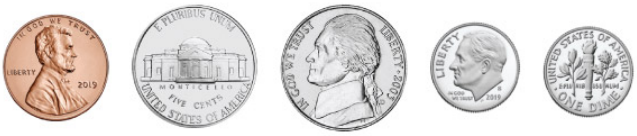	31¢	$0.31
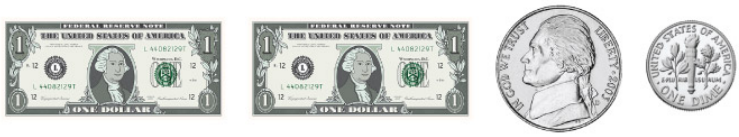	215¢	$2.15
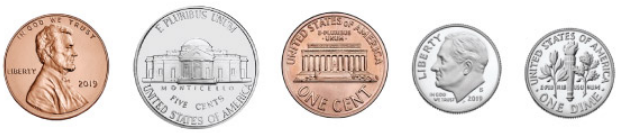	27¢	$0.27
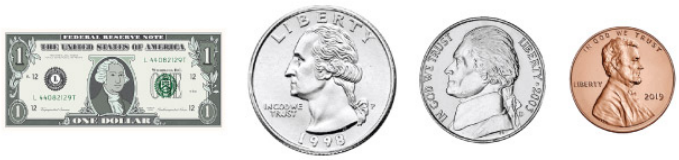	131¢	$1.31