Counting **Quarters**

MATH MONKS

Count the quarters and then work out the total amount in dollars and cents.

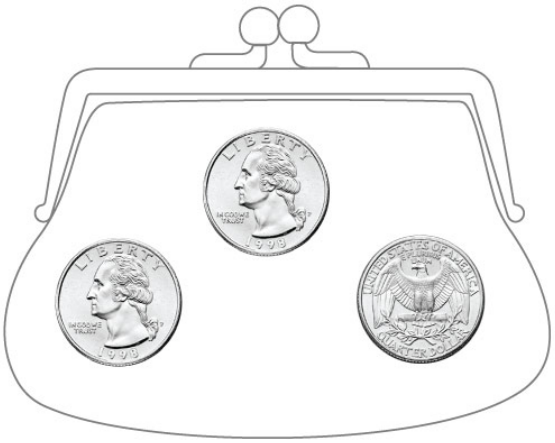

$ _____ _____ ¢

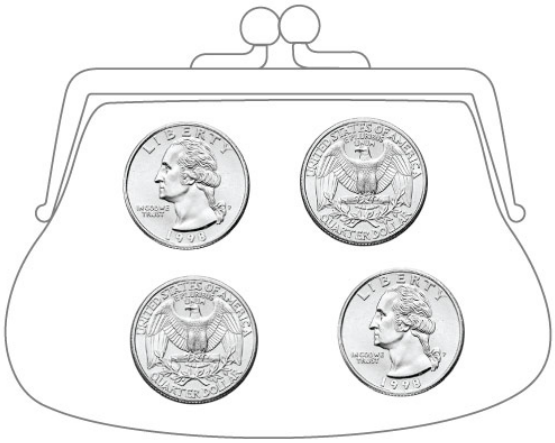

$ _____ _____ ¢

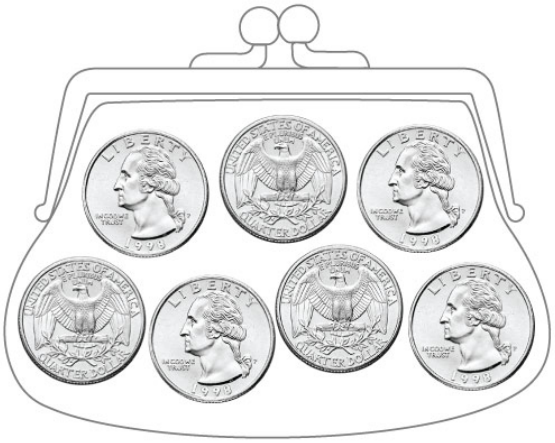

$ _____ _____ ¢

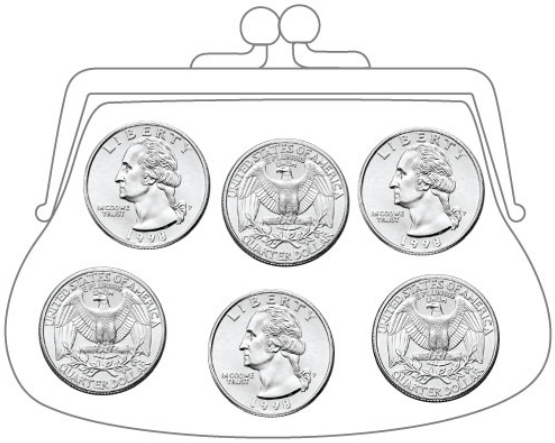

$ _____ _____ ¢

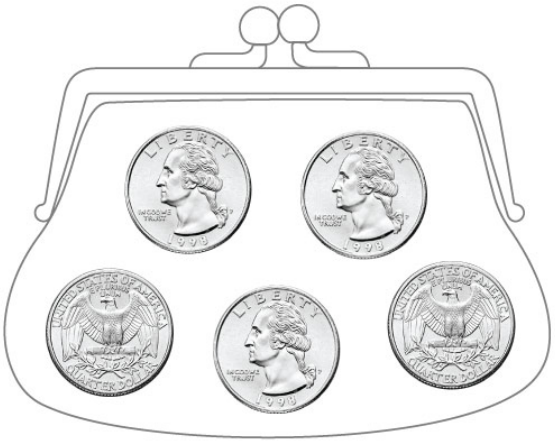

$ _____ _____ ¢

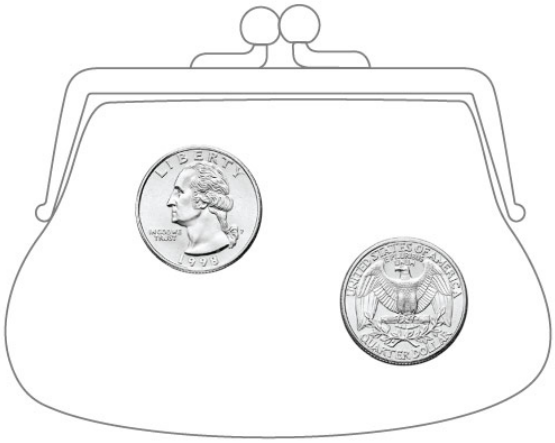

$ _____ _____ ¢

Counting **Quarters**

MATH MONKS

Answers

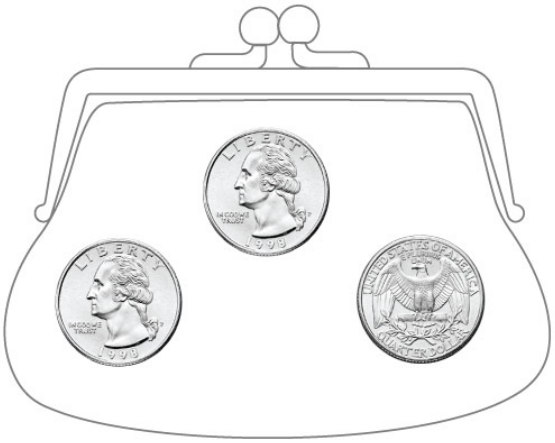

$0.75 75¢

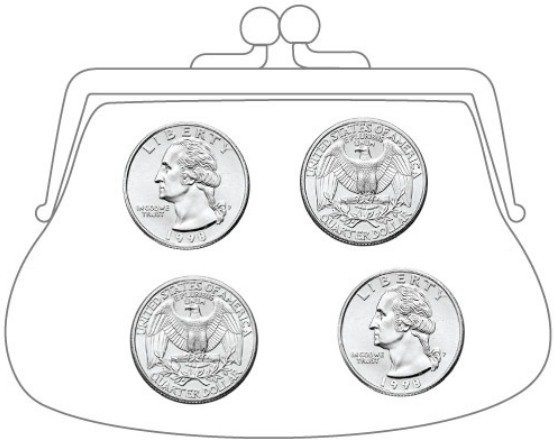

$1.00 100¢

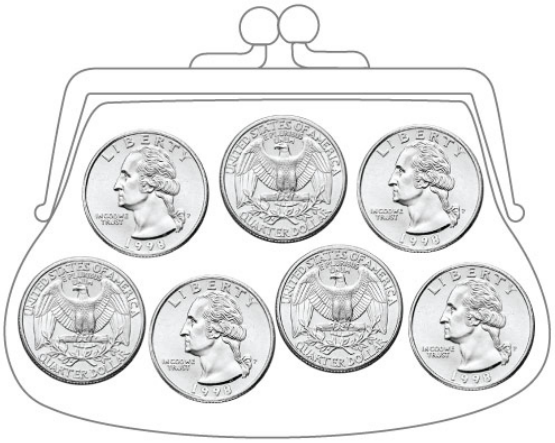

$1.75 175¢

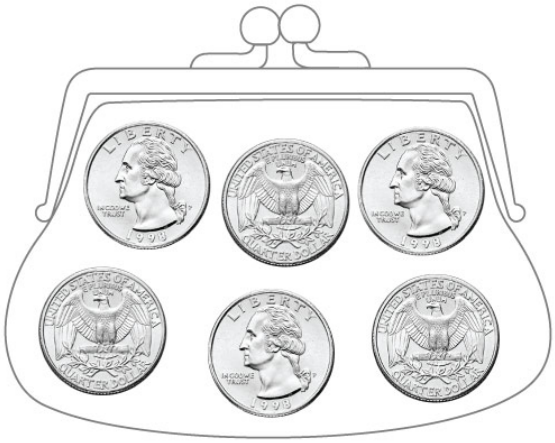

$1.50 150¢

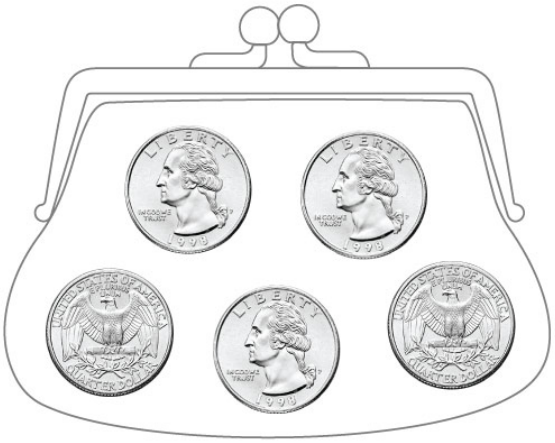

$1.25 125¢

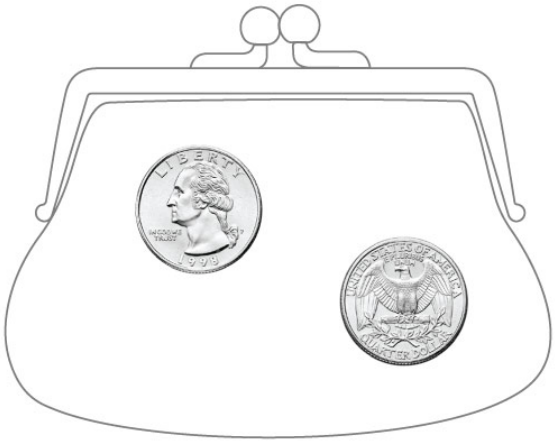

$0.50 50¢