Counting Coins

Count the coins and then find the total value for each set.

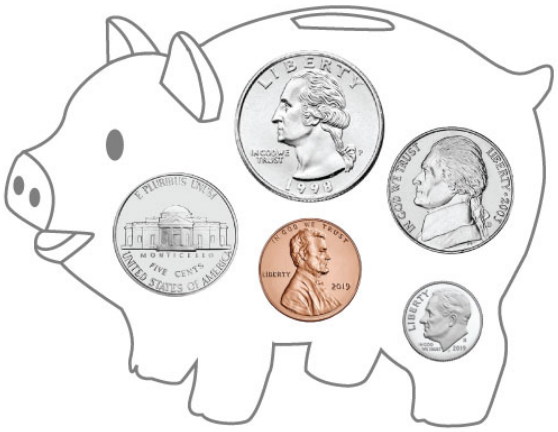

= _____ ¢

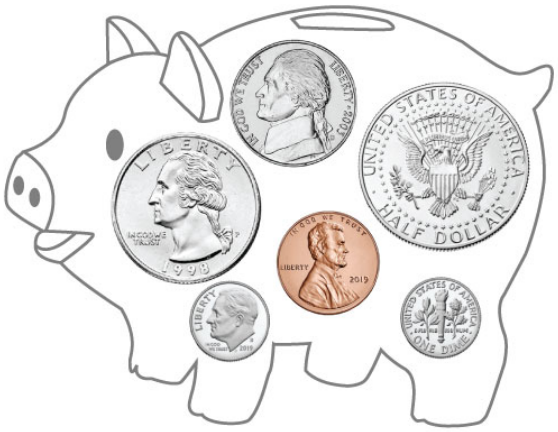

= _____ ¢

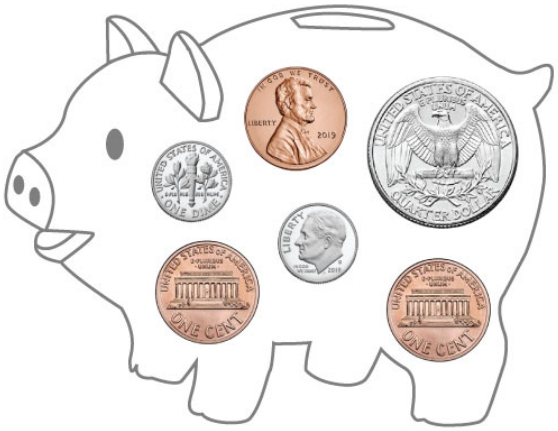

= _____ ¢

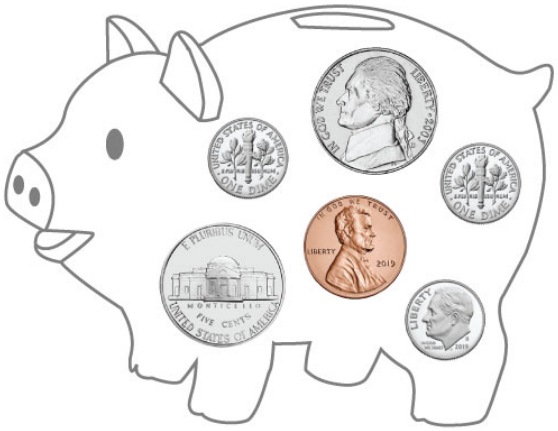

= _____ ¢

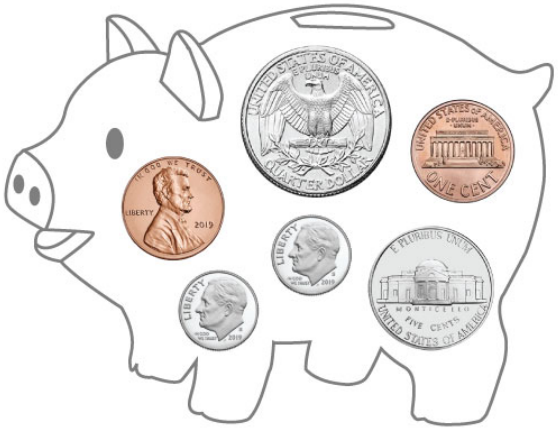

= _____ ¢

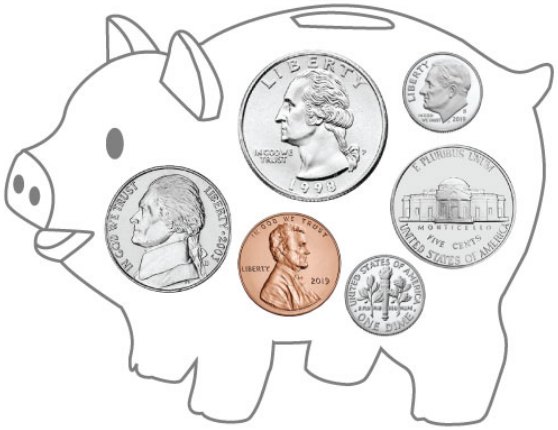

= _____ ¢

Counting Coins

Answers

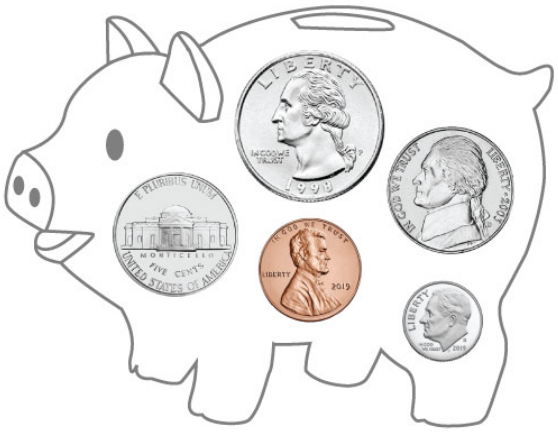

= 46 ¢

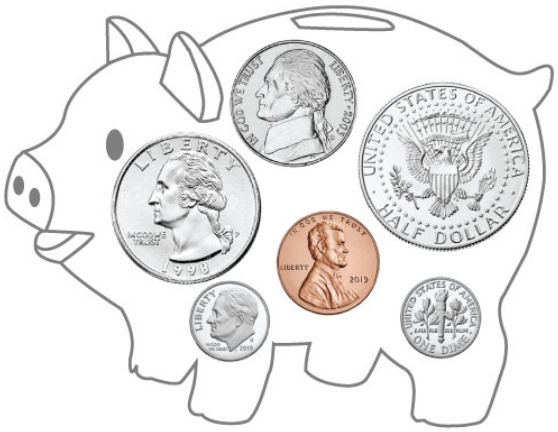

= 101 ¢

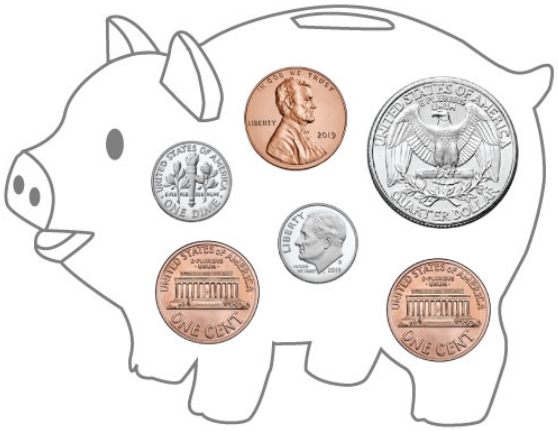

= 48 ¢

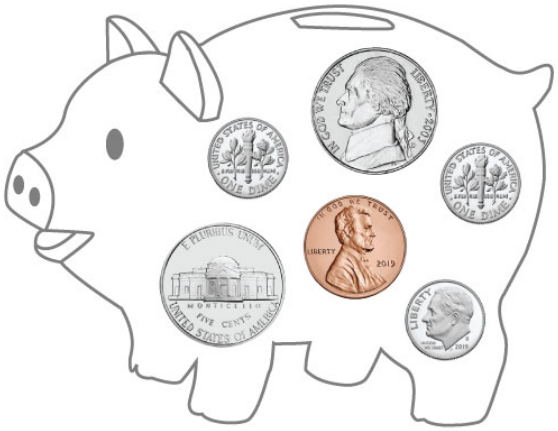

= 41 ¢

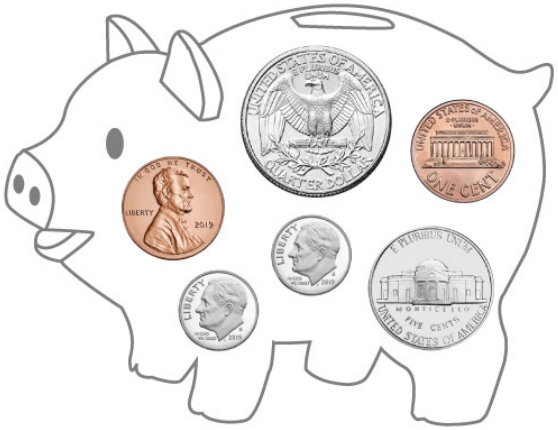

= 52 ¢

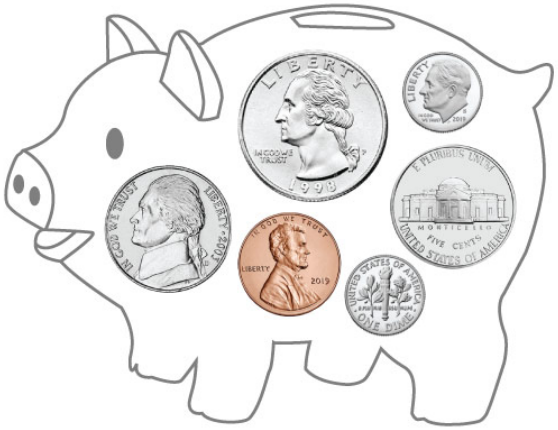

= 56 ¢