# Making Change Worksheet

MATH MONKS

Count the money and write the change after each purchase.

| You Purchased | You have | Change |
|---|---|---|
| 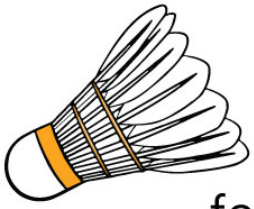 for $3.55 | 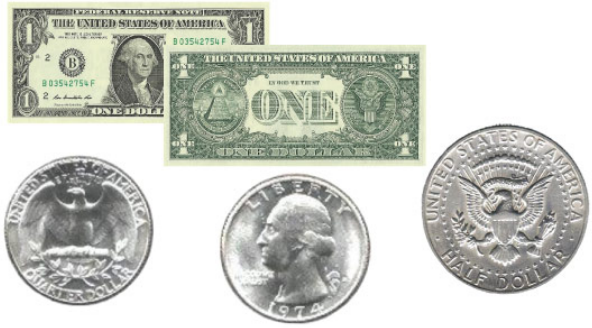 | $_____ |
| 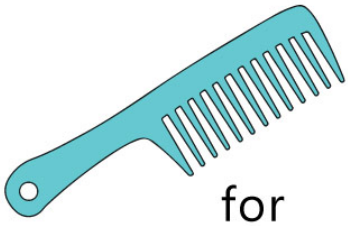 for $1.85 | 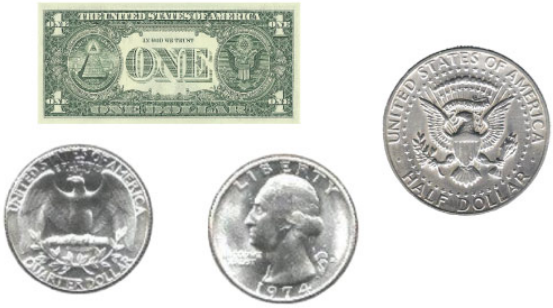 | $_____ |
| 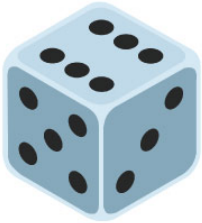 for $2.10 | 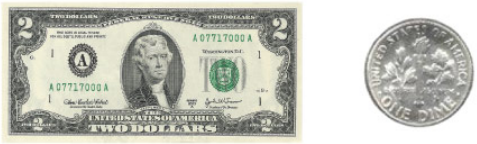 | $_____ |
| 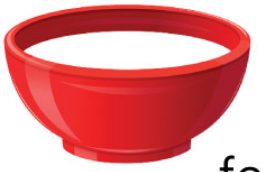 for $4.10 | 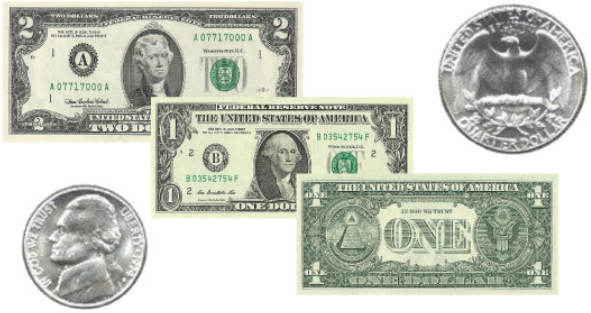 | $_____ |
| 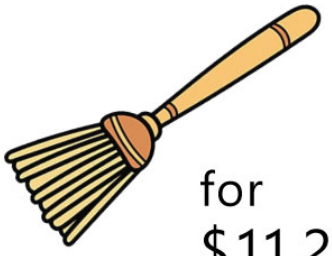 for $11.25 | 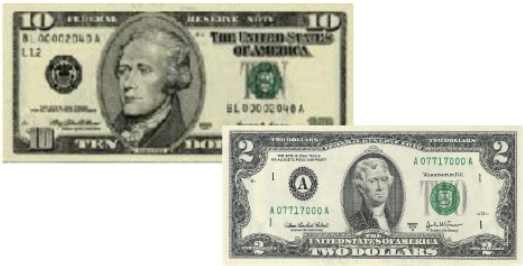 | $_____ |

# Making Change Worksheet

MATH MONKS

## Answers

| You Purchased | You have | Change |
|---|---|---|
| 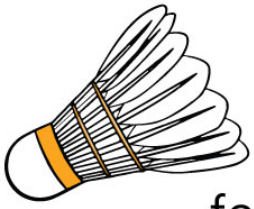 for $3.55 | 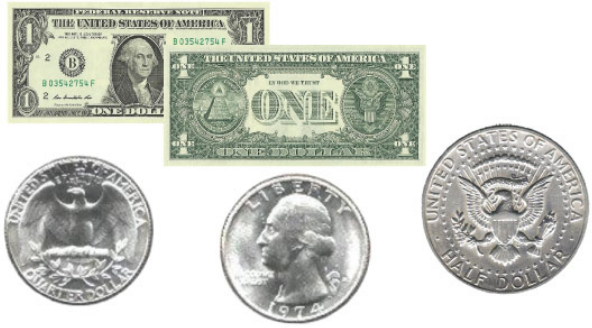 | $0.55 |
| 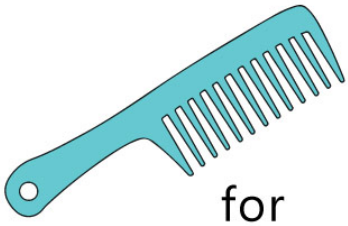 for $1.85 | 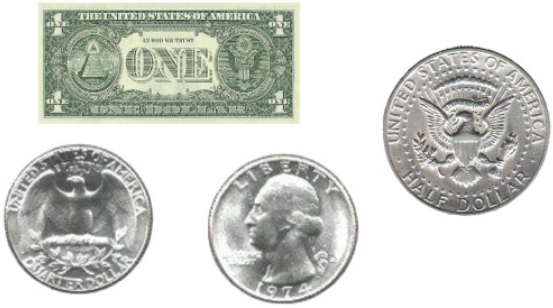 | $0.15 |
| 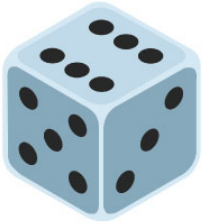 for $2.10 | 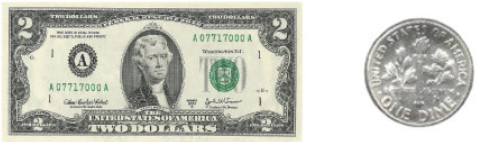 | $0.00 |
| 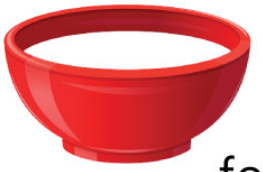 for $4.10 | 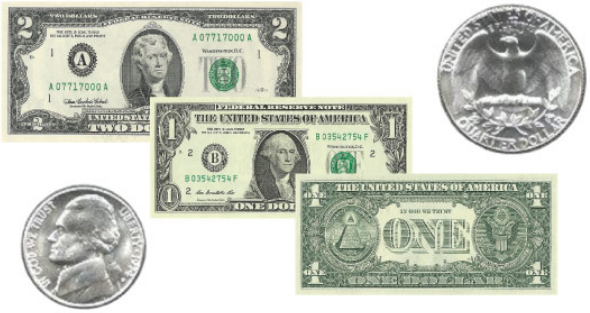 | $0.20 |
| 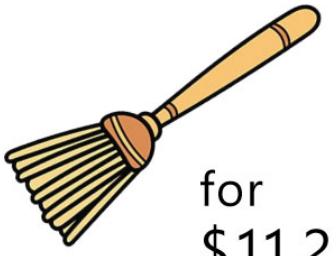 for $11.25 | 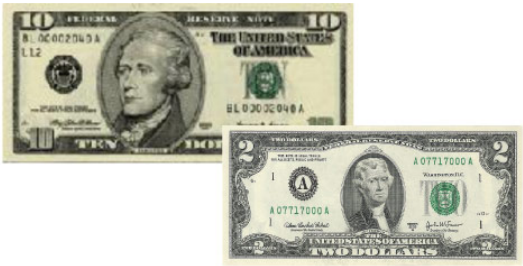 | $0.75 |