Name : _____ Date : _____

MATH MONKS

Counting Money in a Grid

Count the quarters, dimes, nickels, and pennies in the grid to find the total value in ¢.

×	1	2	3	4	5	6	7	8	Total amount
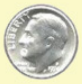 10¢	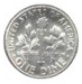	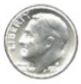	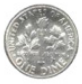	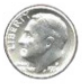					40¢
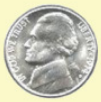 5¢	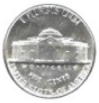	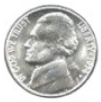	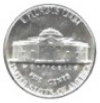	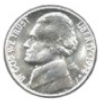	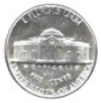	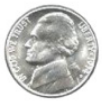			
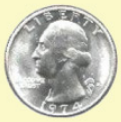 25¢	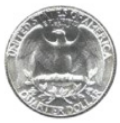	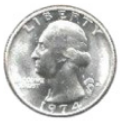							
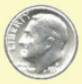 10¢	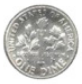	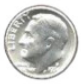	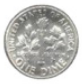	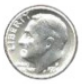	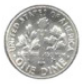	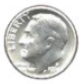	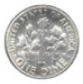	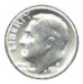	
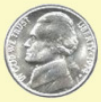 5¢	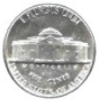	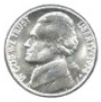	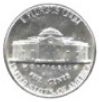						
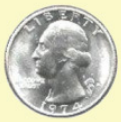 25¢	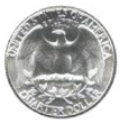	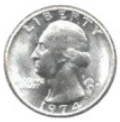	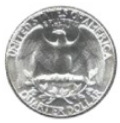	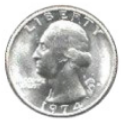	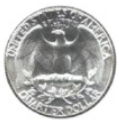				

Name : _____ Date : _____

MATH MONKS

Counting Money in a Grid

Answers

×	1	2	3	4	5	6	7	8	Total amount
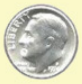 10¢	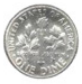	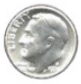	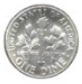	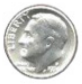					40¢
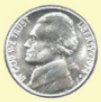 5¢	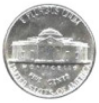	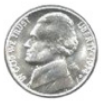	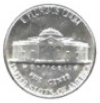	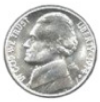	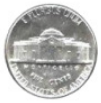	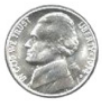			30¢
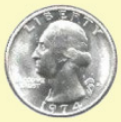 25¢	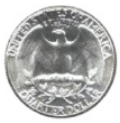	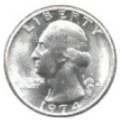							50¢
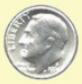 10¢	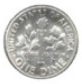	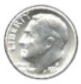	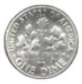	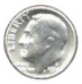	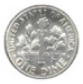	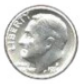	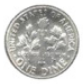	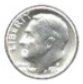	80¢
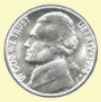 5¢	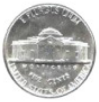	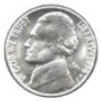	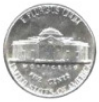						15¢
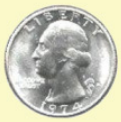 25¢	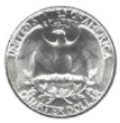	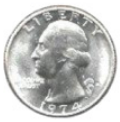	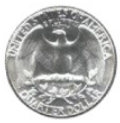	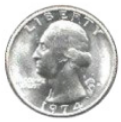	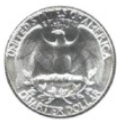				125¢