Counting Money

MATH MONKS

1. How many 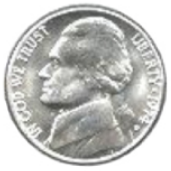 make $0.45? _____

2. How many 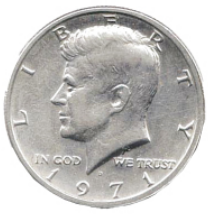 make $2.50? _____

3. How many 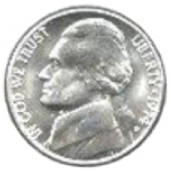 make $0.75? _____

4. How many 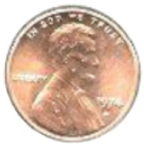 make 21¢? _____

5. How many 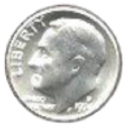 make $1.10? _____

6. How many 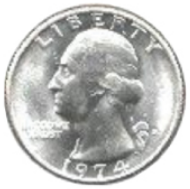 make $5.75? _____

7. How many 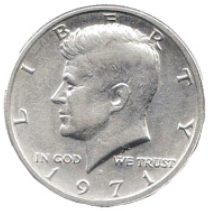 make 250¢? _____

8. How many 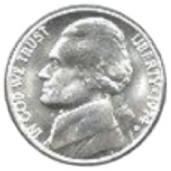 make 10¢? _____

Counting Money

Answers

1. How many 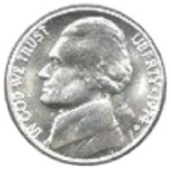 make $0.45? 9

2. How many 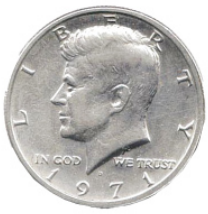 make $2.50? 5

3. How many 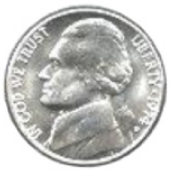 make $0.75? 15

4. How many 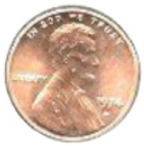 make 21¢? 21

5. How many 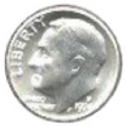 make $1.10? 11

6. How many 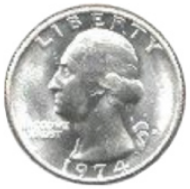 make $5.75? 23

7. How many 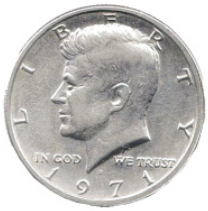 make 250¢? 5

8. How many 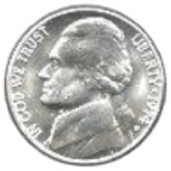 make 10¢? 2