Name : _____

MATH MONKS

Counting Backwards

Count backwards by 2s

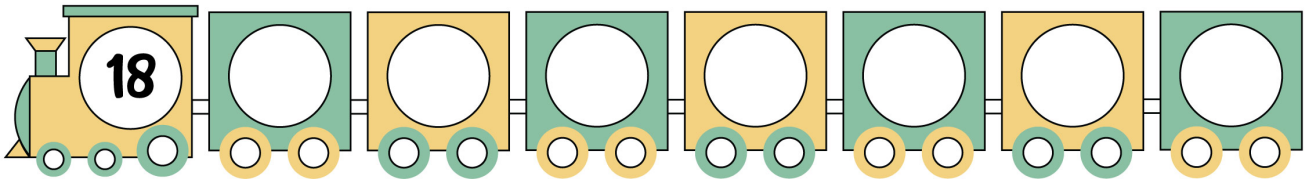

Count backwards by 3s

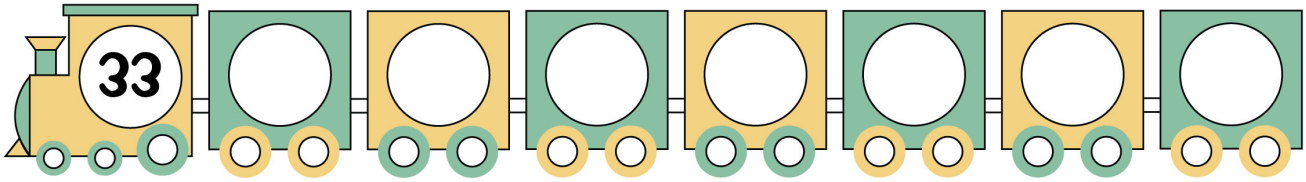

Count backwards by 4s

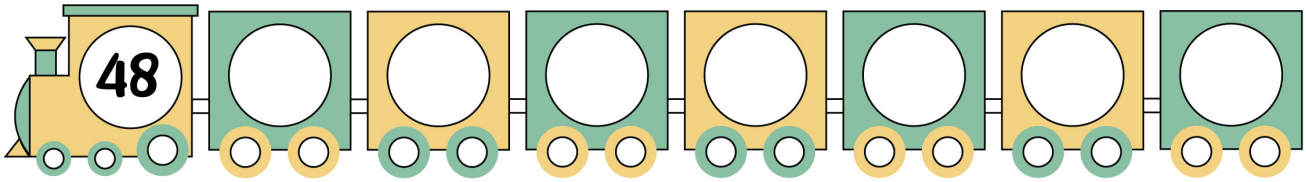

Count backwards by 5s

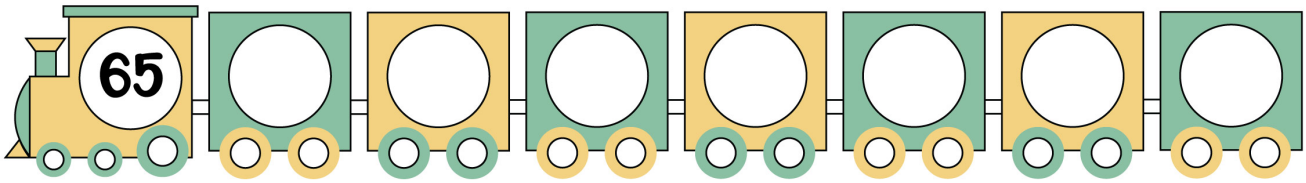

Count backwards by 6s

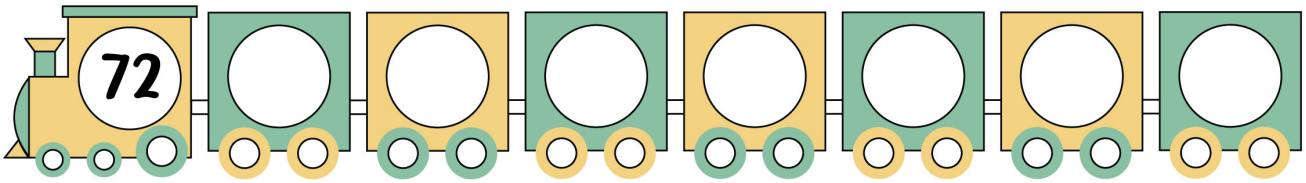

Count backwards by 10s

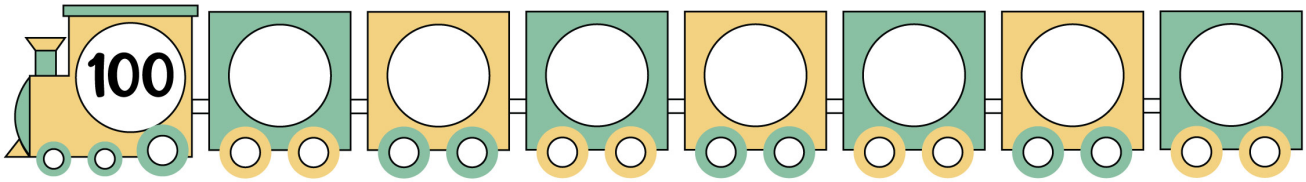

Name : _____

MATH MONKS

Counting Backwards

Answer

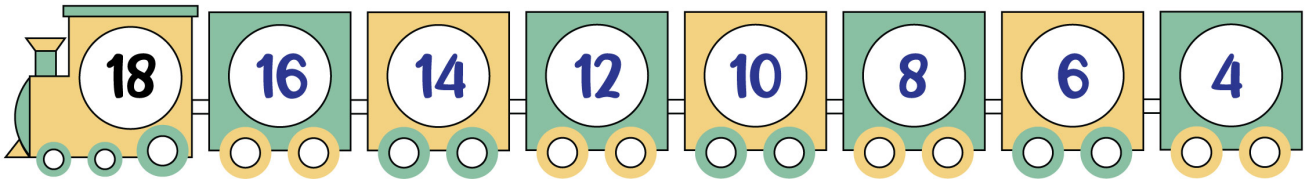

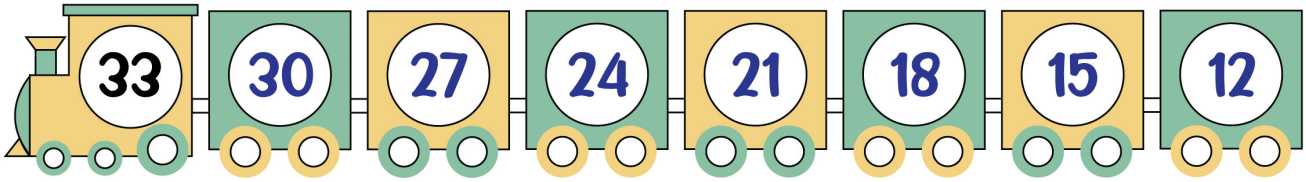

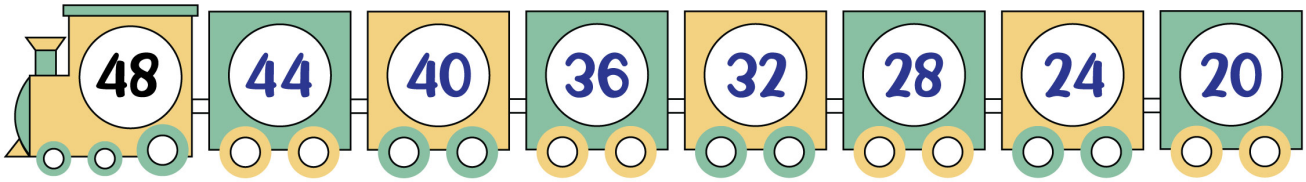

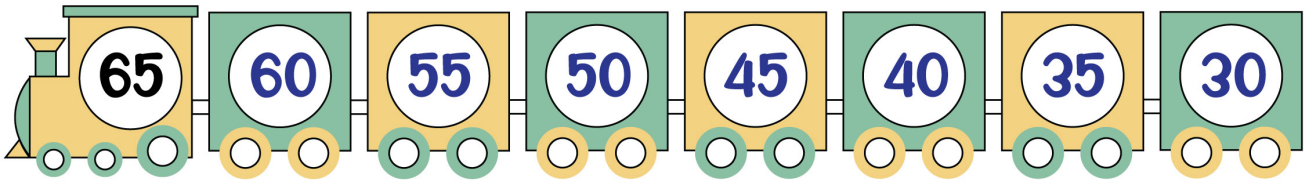

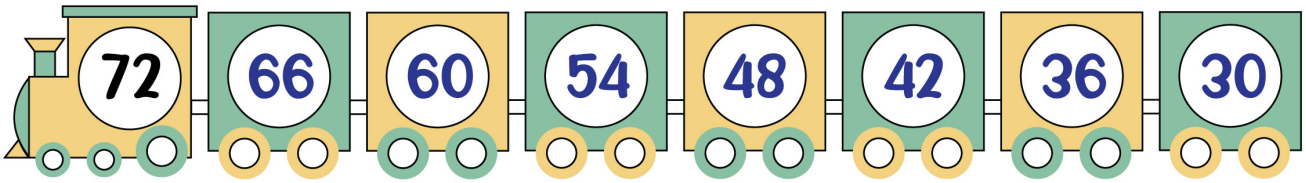

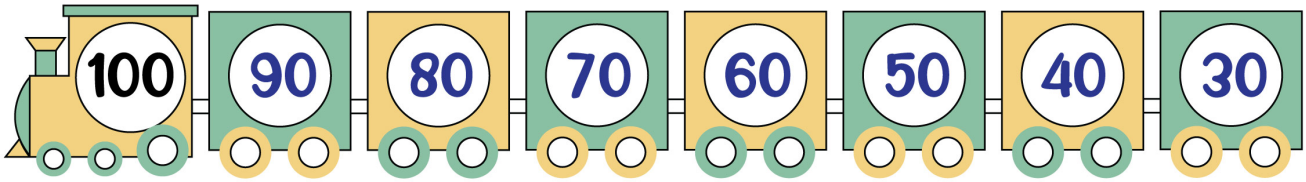