Name : _____

MATH MONKS

Identifying Improper Fractions

See the fraction diagrams and then find their corresponding mixed numbers and improper fractions. One is done for you.

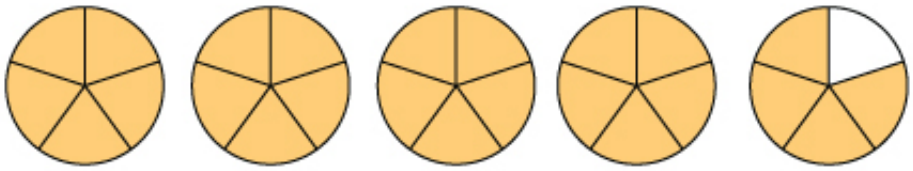

$= 4\frac{4}{5} = \frac{24}{5}$

1

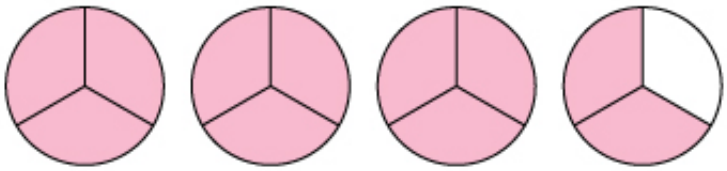

= ___ = ___

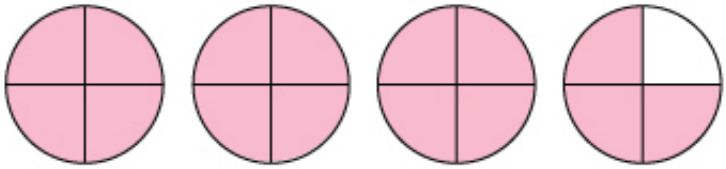

2

= ___ = ___

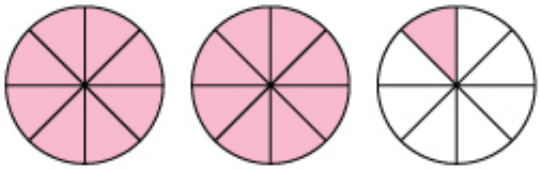

3

= ___ = ___

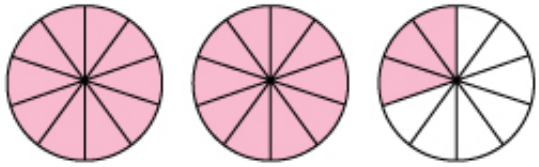

4

= ___ = ___

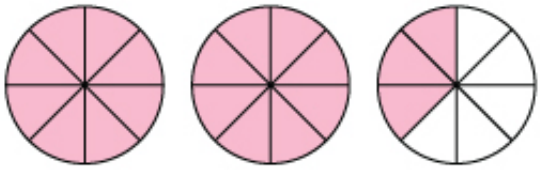

5

= ___ = ___

Name : _____

MATH MONKS

Identifying Improper Fractions

Answers

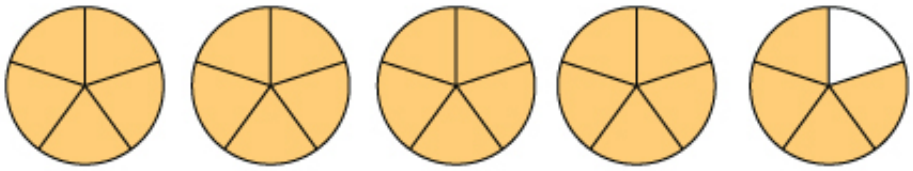

$= 4\frac{4}{5} = \frac{24}{5}$

1

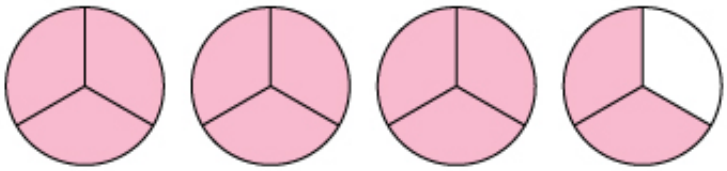

$= 3\frac{2}{3} = \frac{11}{3}$

2

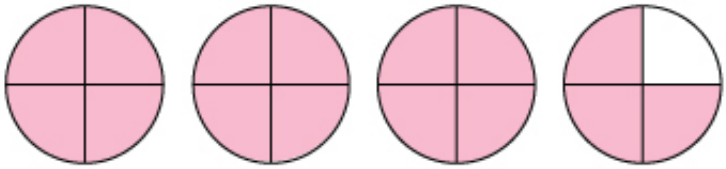

$= 3\frac{3}{4} = \frac{15}{4}$

3

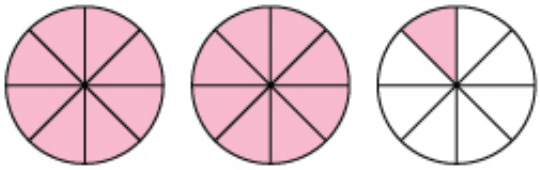

$= 2\frac{1}{8} = \frac{17}{8}$

4

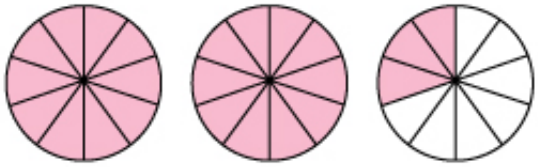

$= 2\frac{3}{10} = \frac{23}{10}$

5

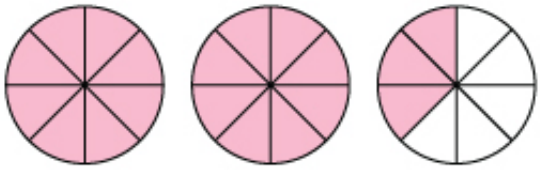

$= 2\frac{3}{8} = \frac{19}{8}$