Name :_____

MATH MONKS

Counting to 20

Count the number of objects in each question, and circle the correct number.

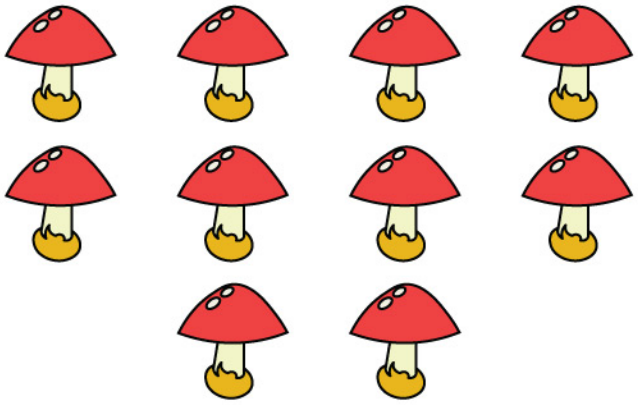

14 12 10

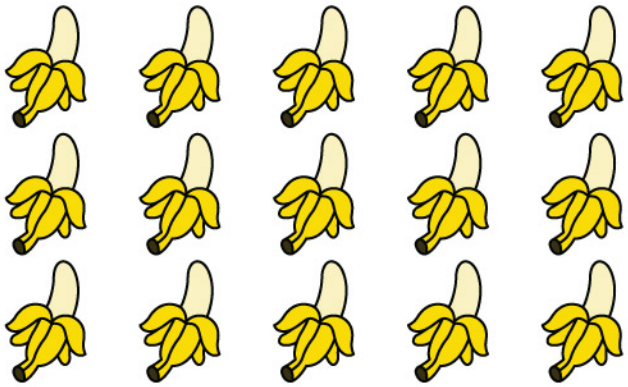

16 18 15

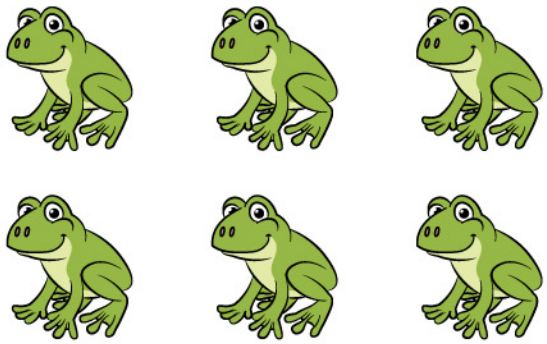

8 6 12

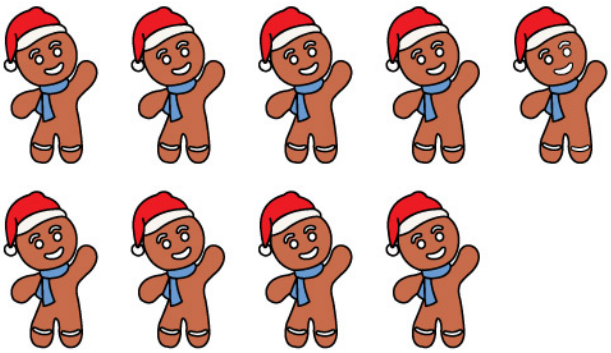

7 5 9

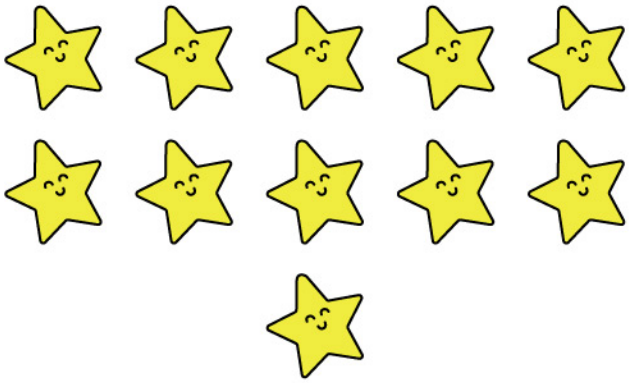

11 14 13

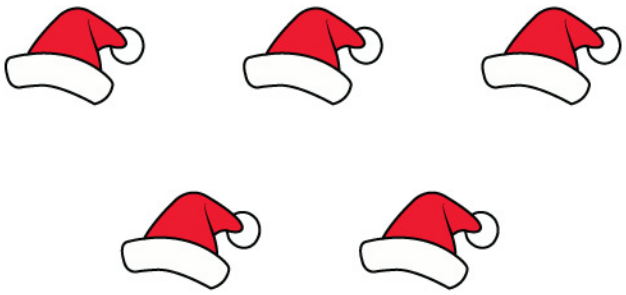

5 4 6

Name :_____

MATH MONKS

Counting to 20

Answer

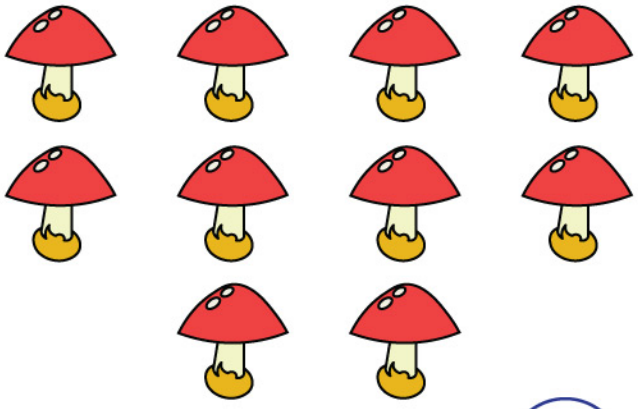

14 12 **10**

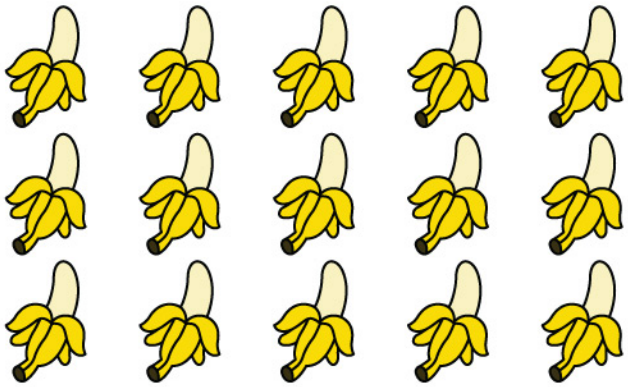

16 18 **15**

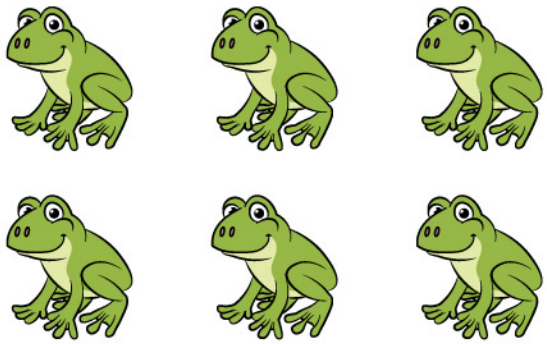

8 **6** 12

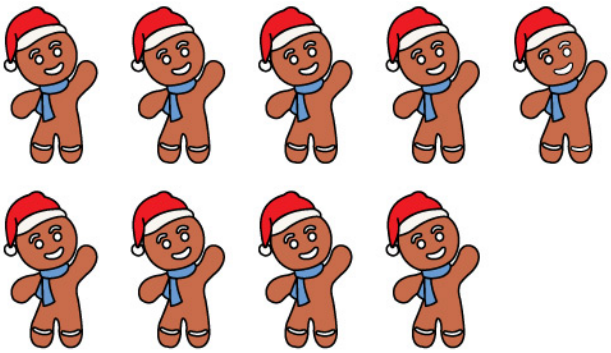

7 5 **9**

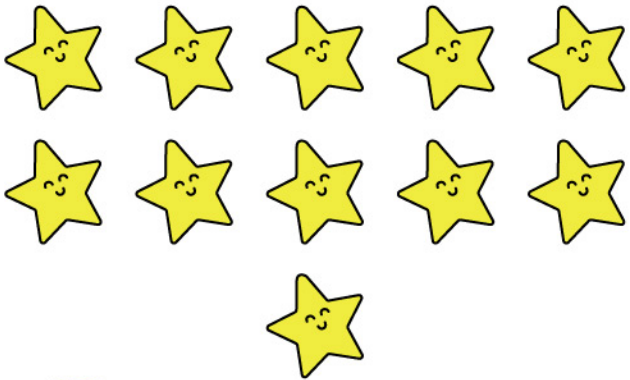

11 14 13

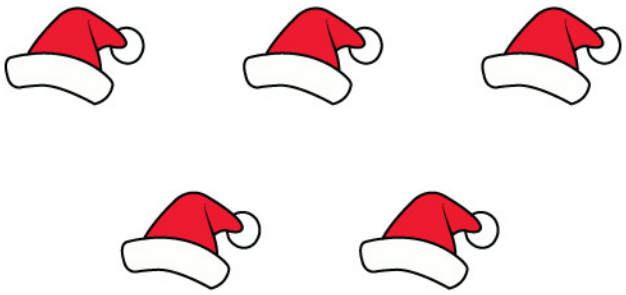

5 4 6