Name : _____

Score : _____ Date : _____

MATH MONKS

Counting Numbers Worksheet

Count the objects and circle the correct number.

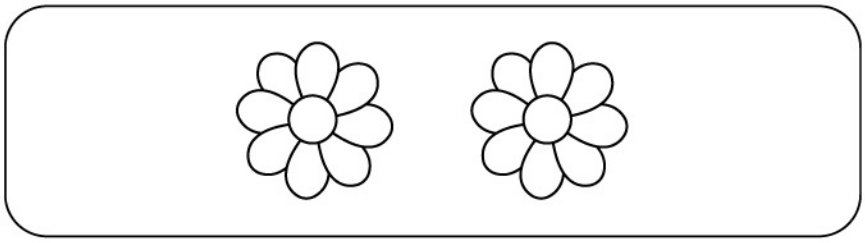

4 3 2

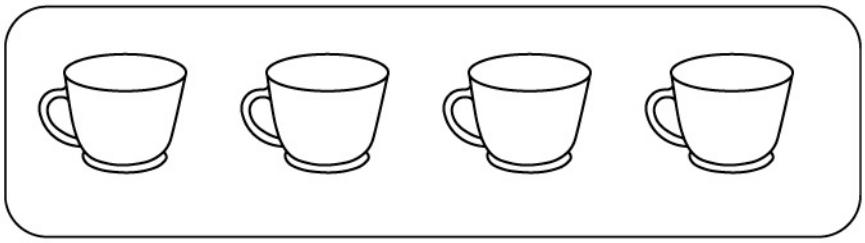

6 5 4

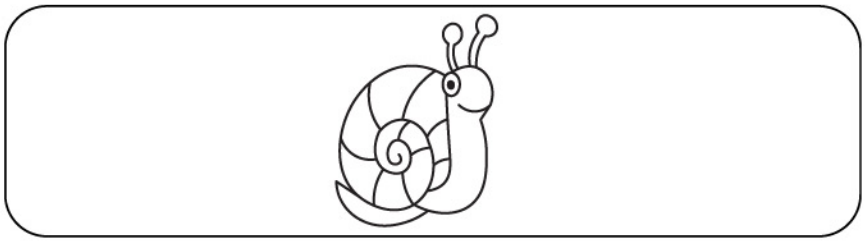

1 3 5

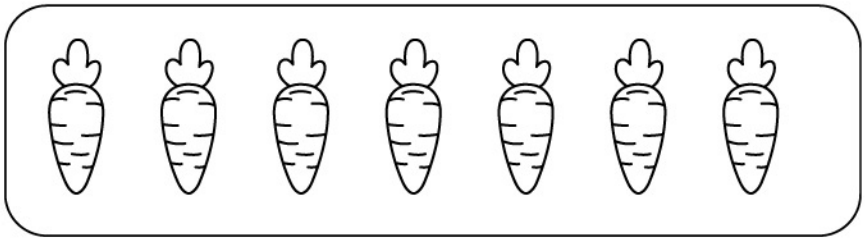

7 6 4

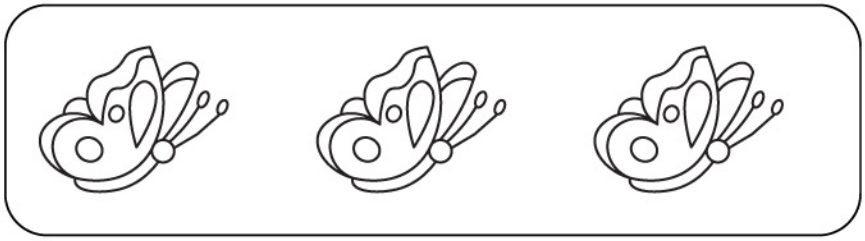

4 3 5

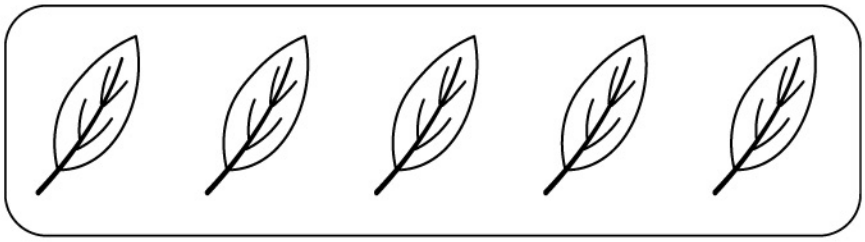

7 5 4

Name : _____

Score : _____ Date : _____

MATH MONKS

Counting Numbers Worksheet

Answer

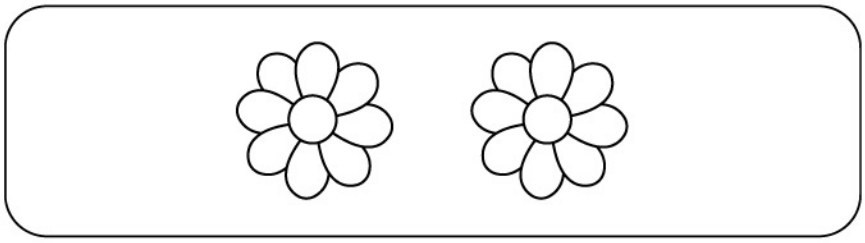

4 3 **2**

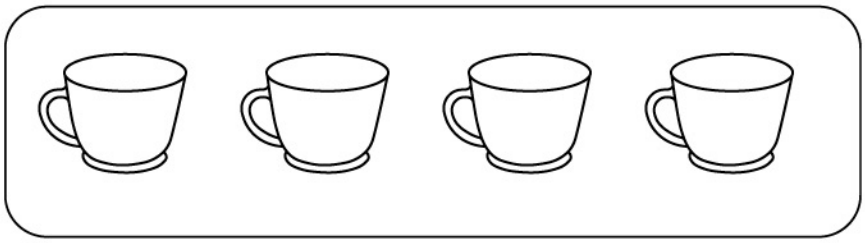

6 5 **4**

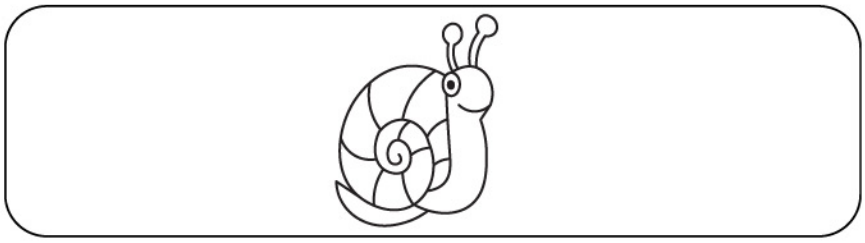

1 3 5

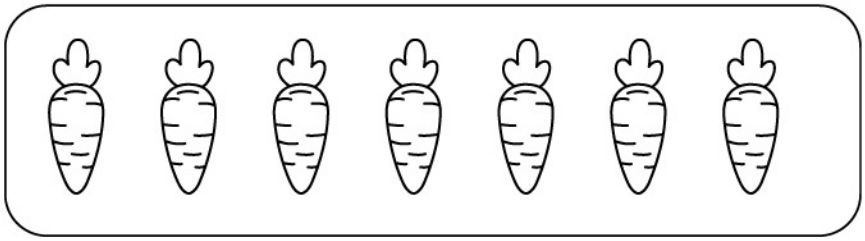

7 **6** 4

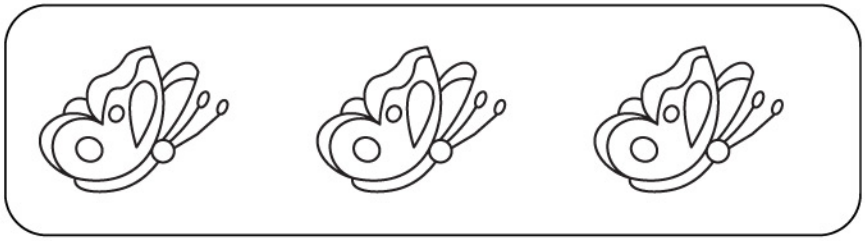

4 **3** 5

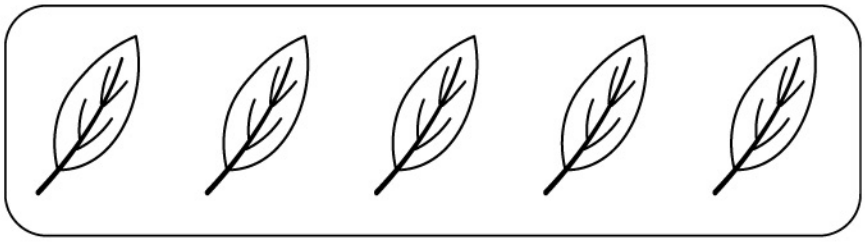

7 **5** 4