Name : _____

MATH MONKS

Count and Compare

Count the objects in each set. Write the number in the box and compare using '>' '<' or '=' . One is done for you.

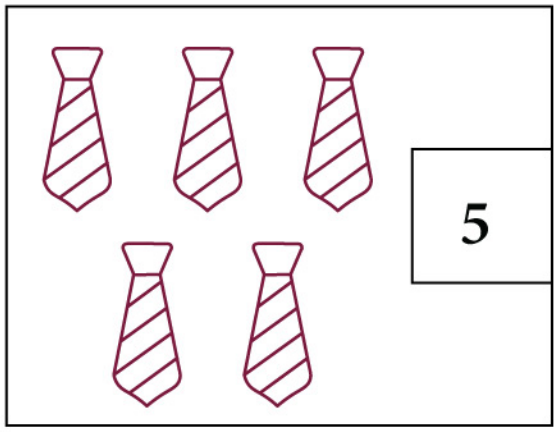

5 > 4

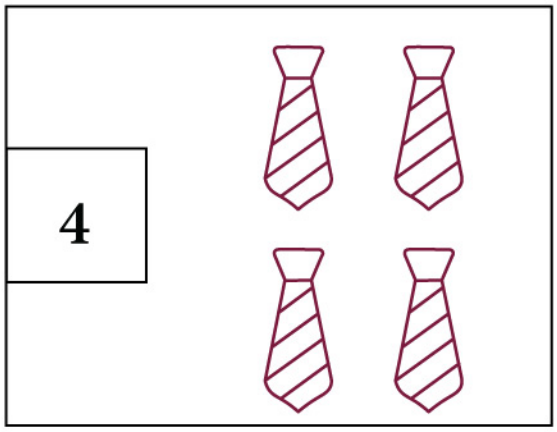

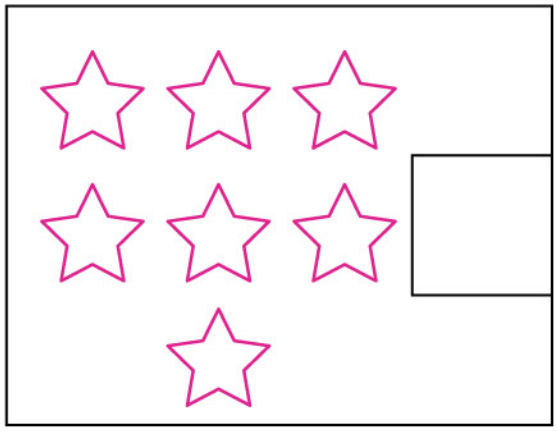

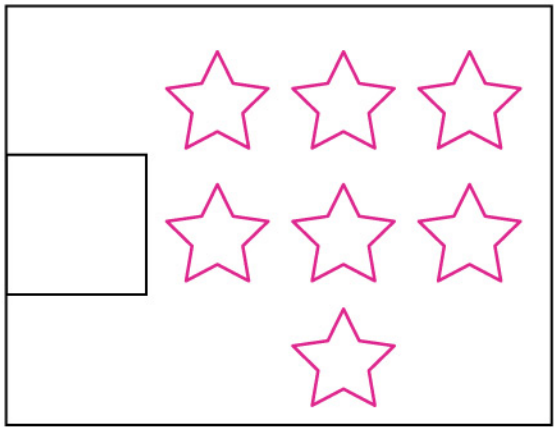

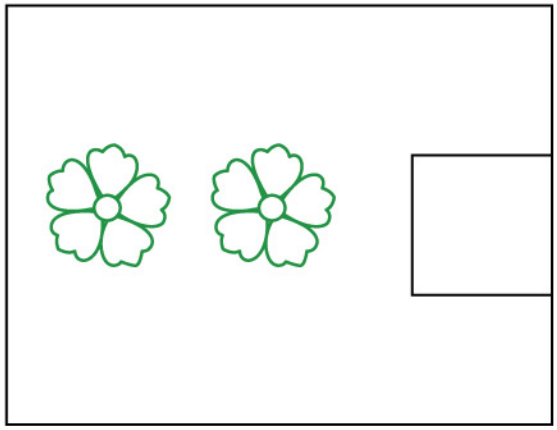

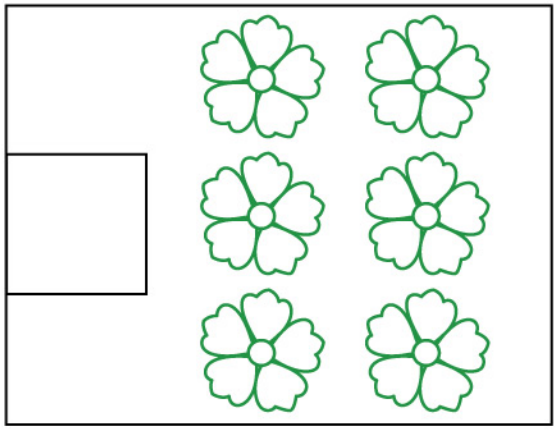

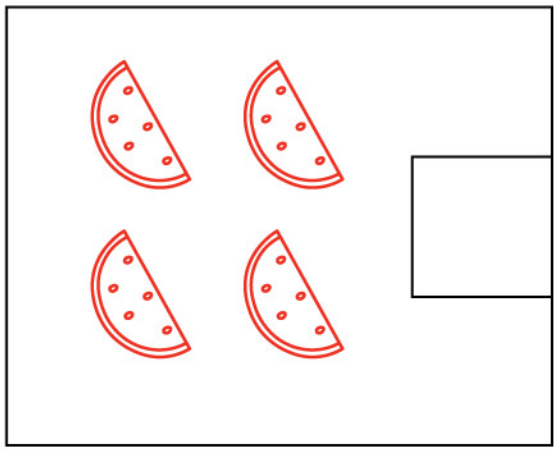

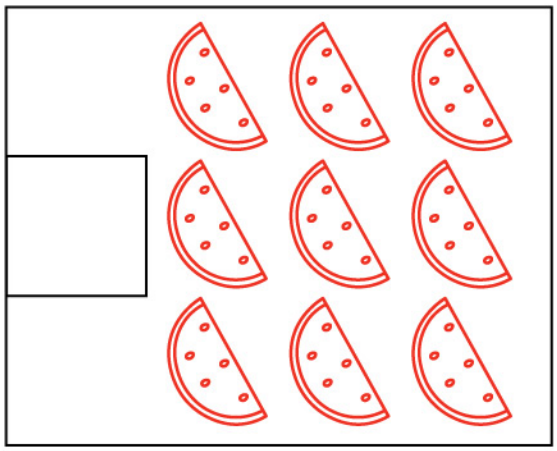

Name : _____

MATH MONKS

Count and Compare

Answers

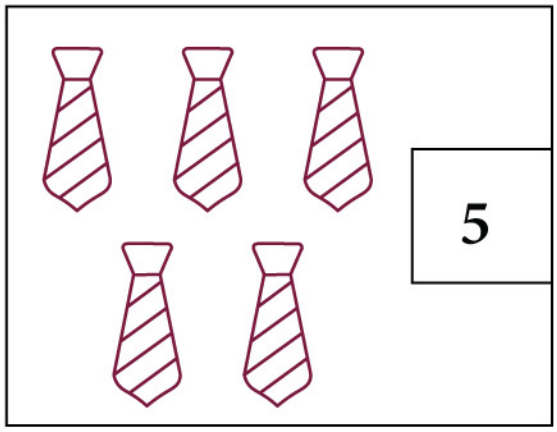

5 > 4

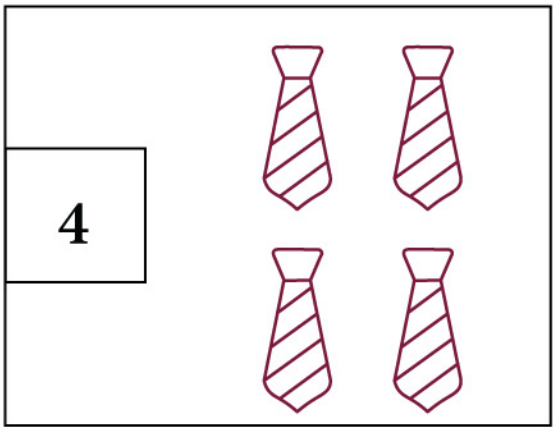

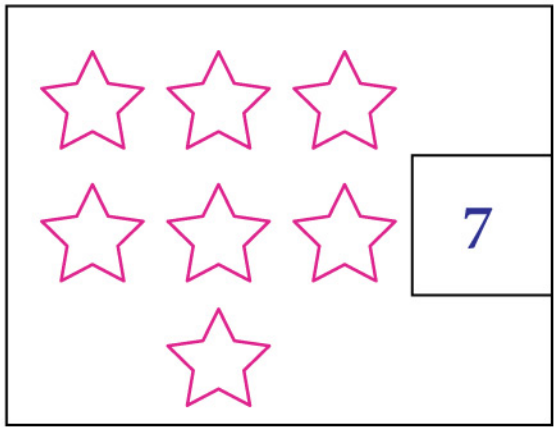

7 = 7

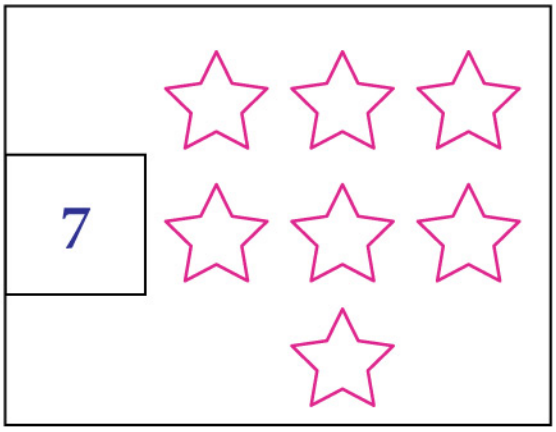

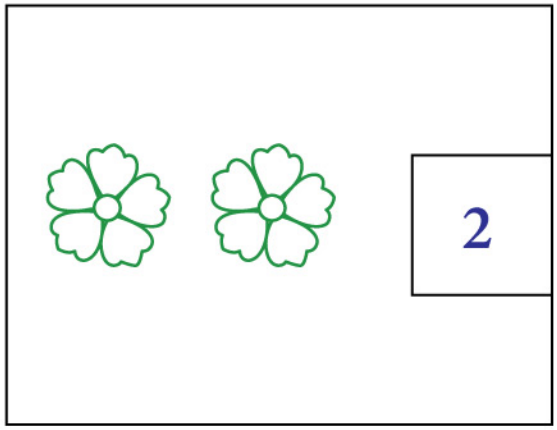

2 < 6

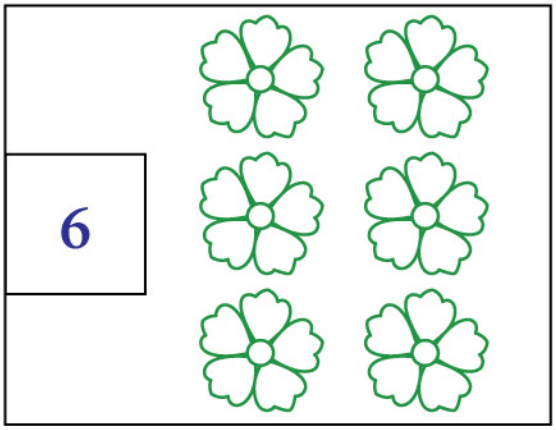

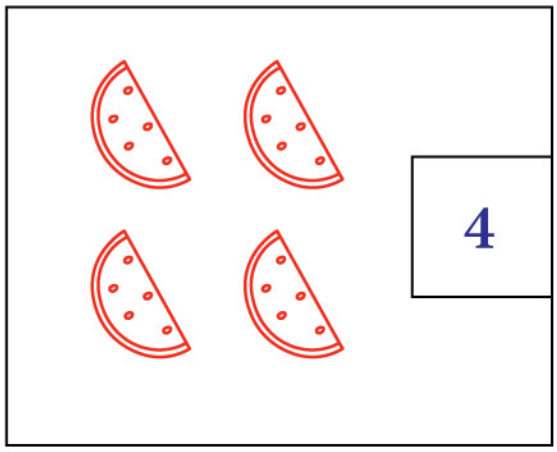

4 < 9

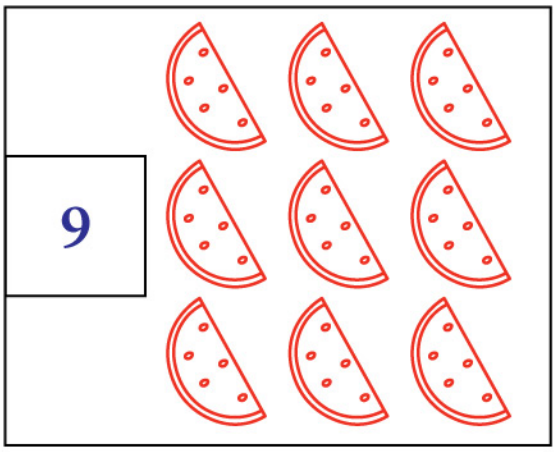