Name : _____

MATH MONKS

Count How Many

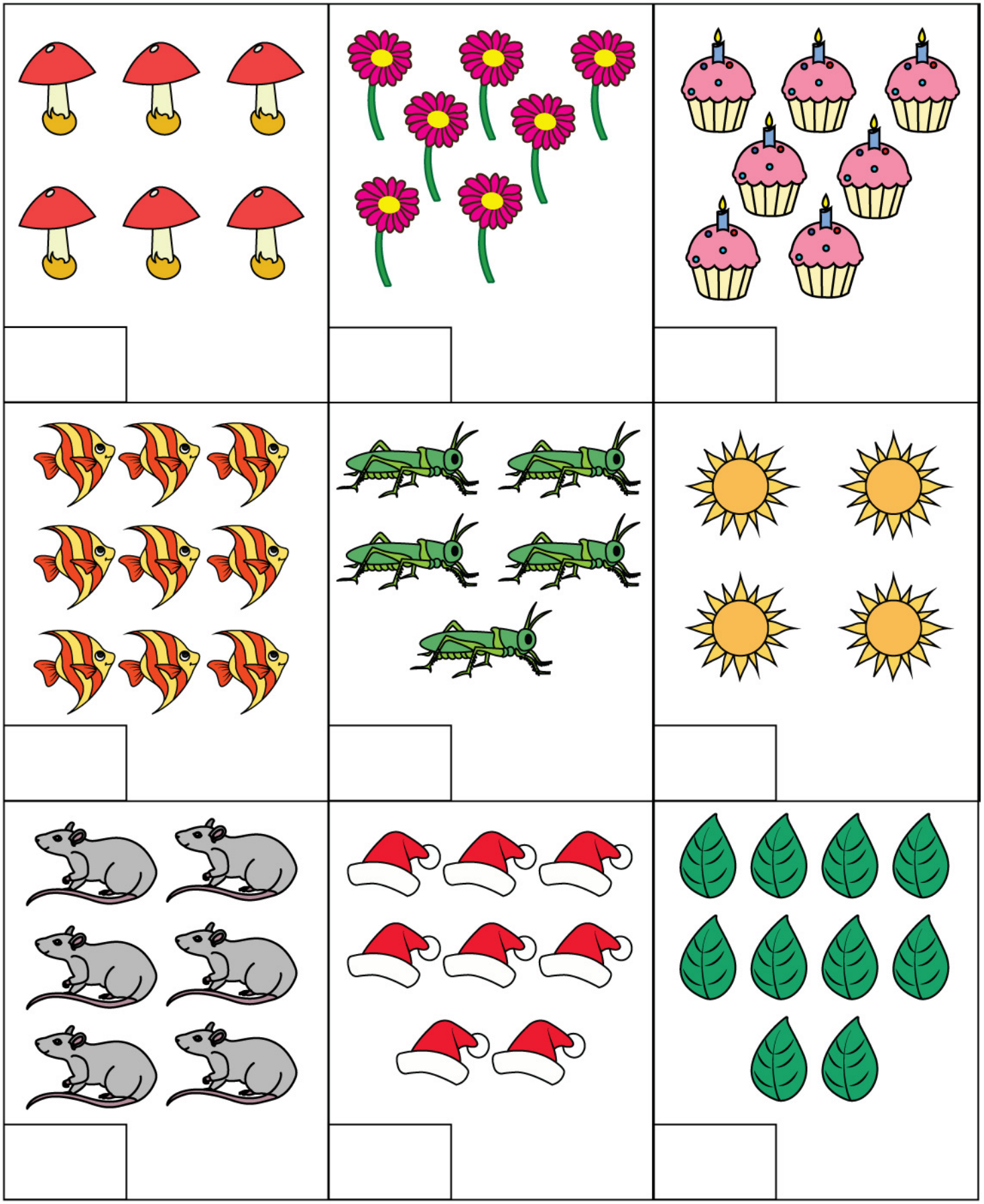

Count how many objects are in each box

Name : _____

MATH MONKS

Count How Many

Answer

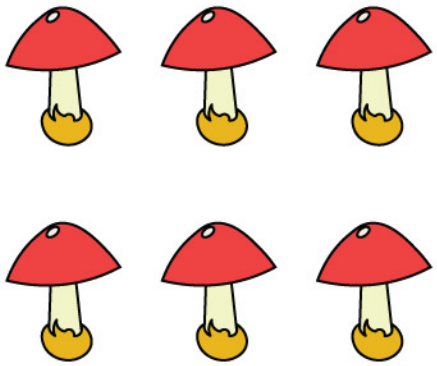

6

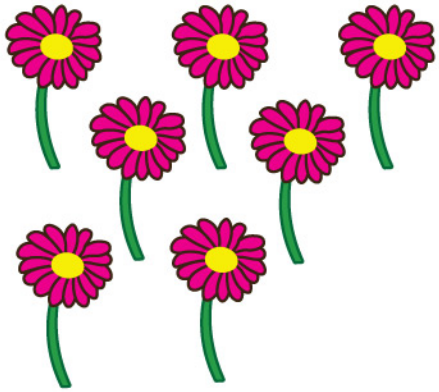

7

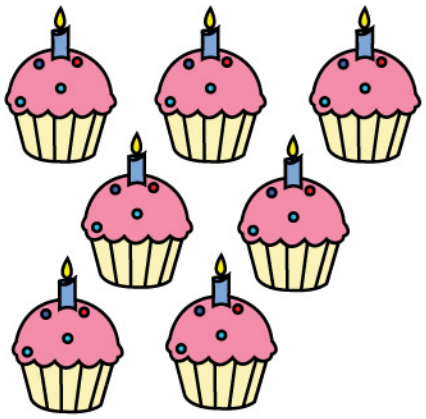

7

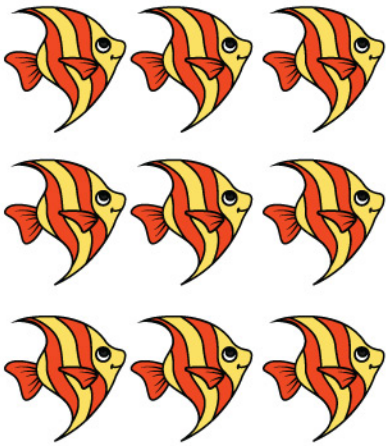

9

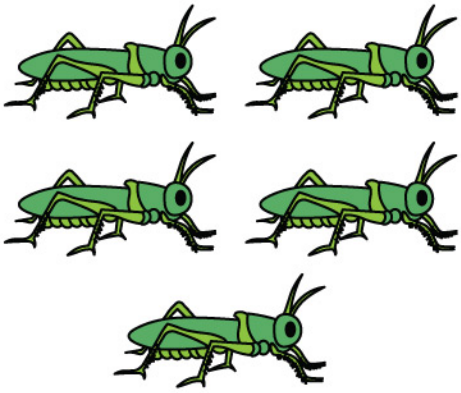

5

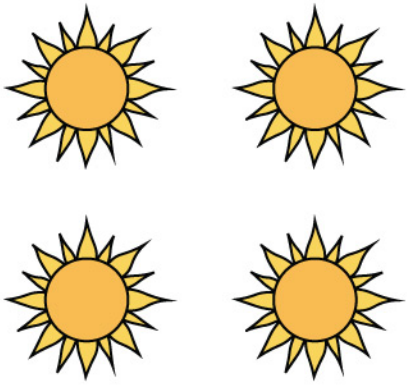

4

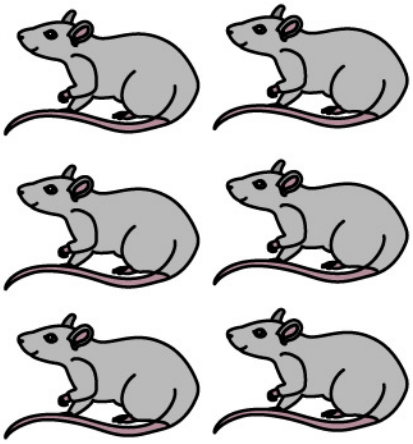

6

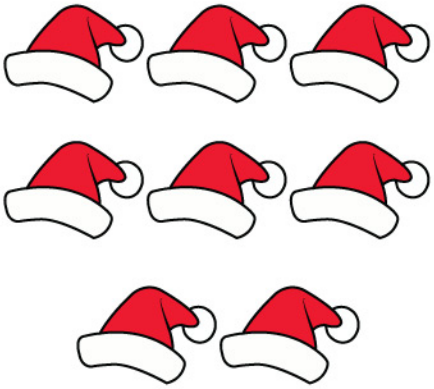

8

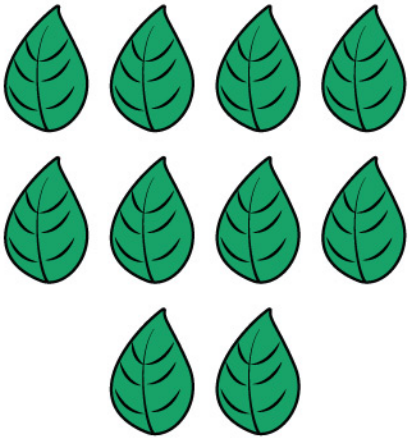

10