Name : _____ Score : _____

MATH MONKS

Count and Fill in the Missing Numbers

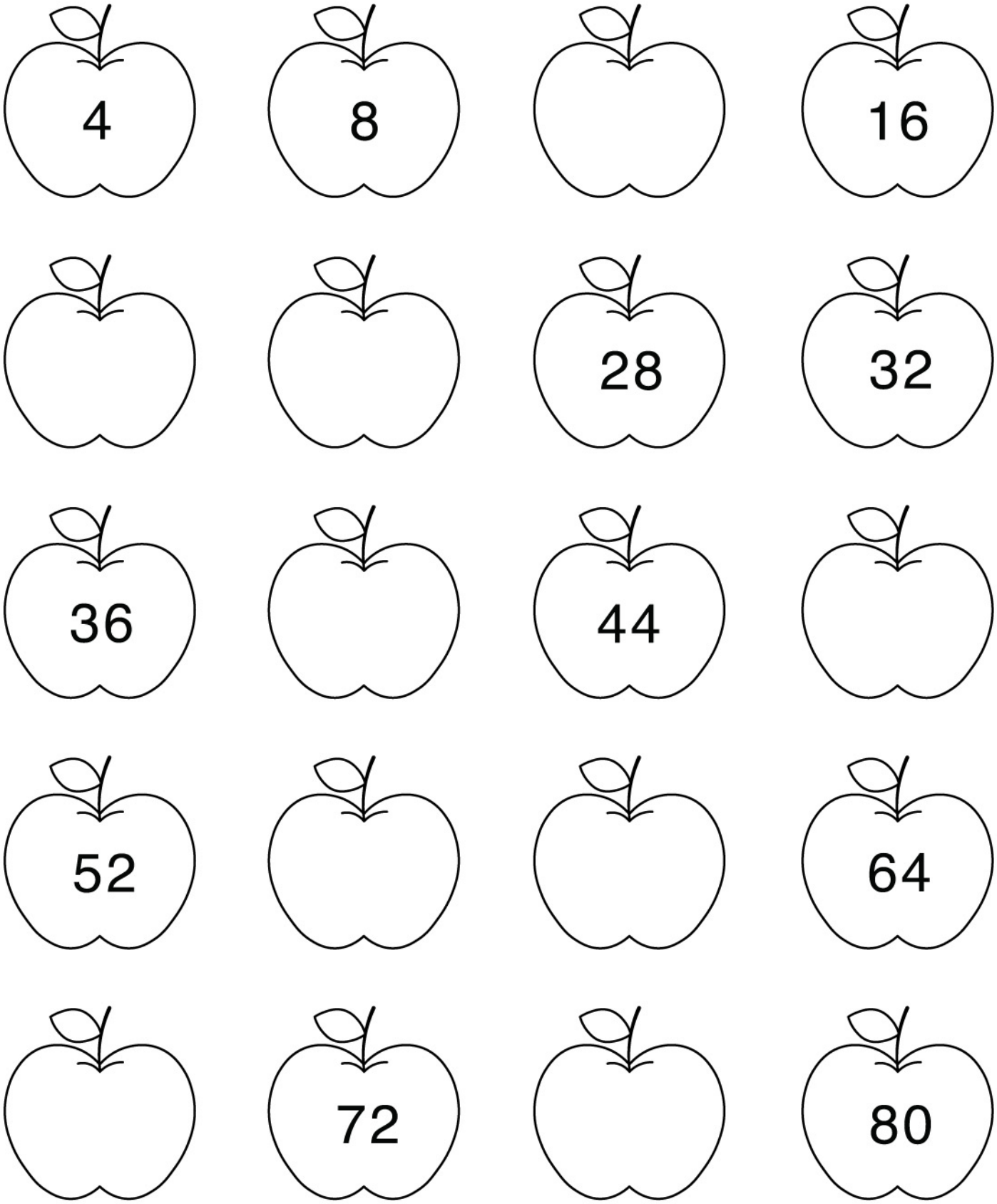

Determine the pattern of each sequence and fill in the missing numbers.

Name : _____ Score : _____

MATH MONKS

Count and Fill in the Missing Numbers

Answers

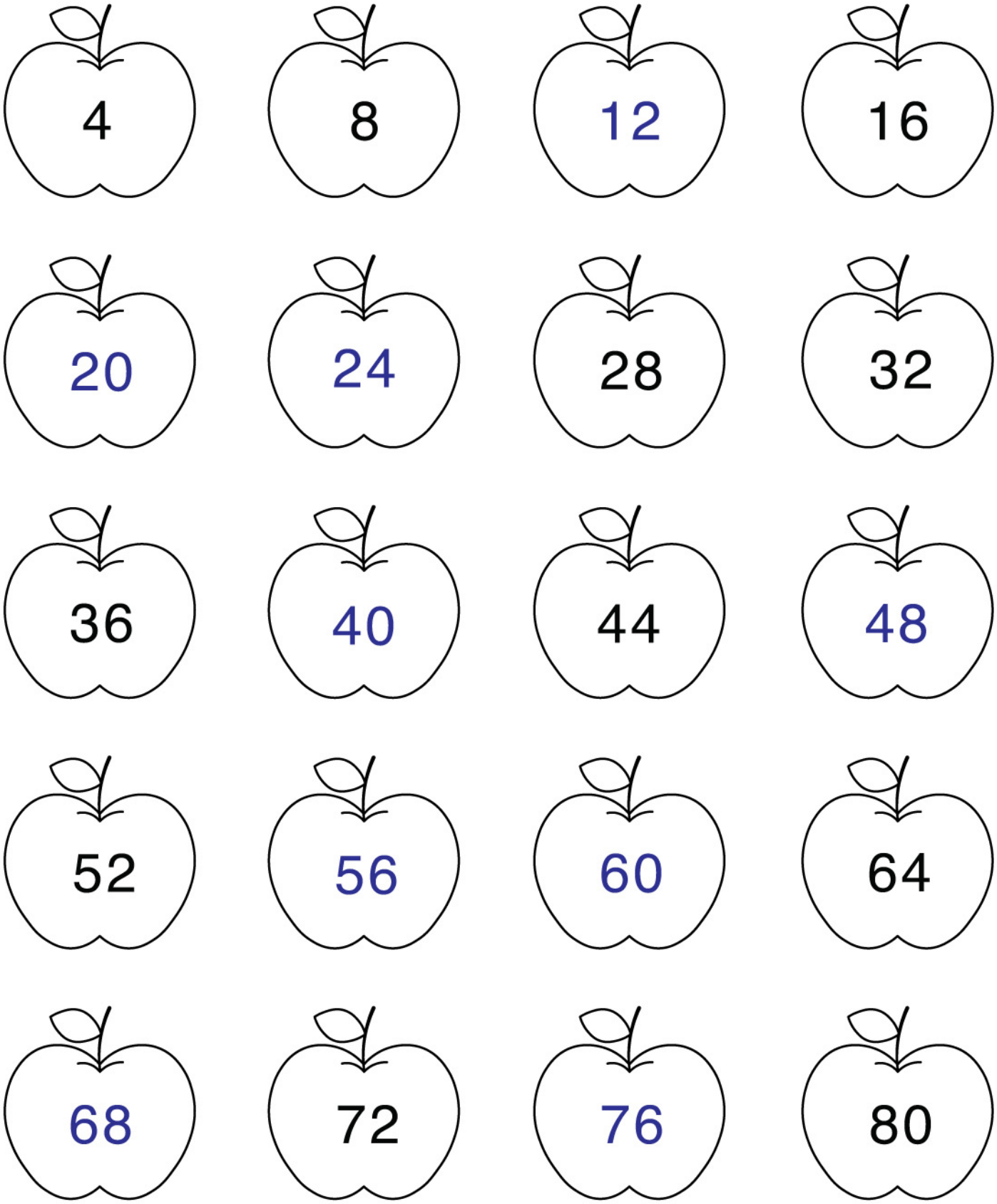