Using Coordinate Plane to Plot

MATH MONKS

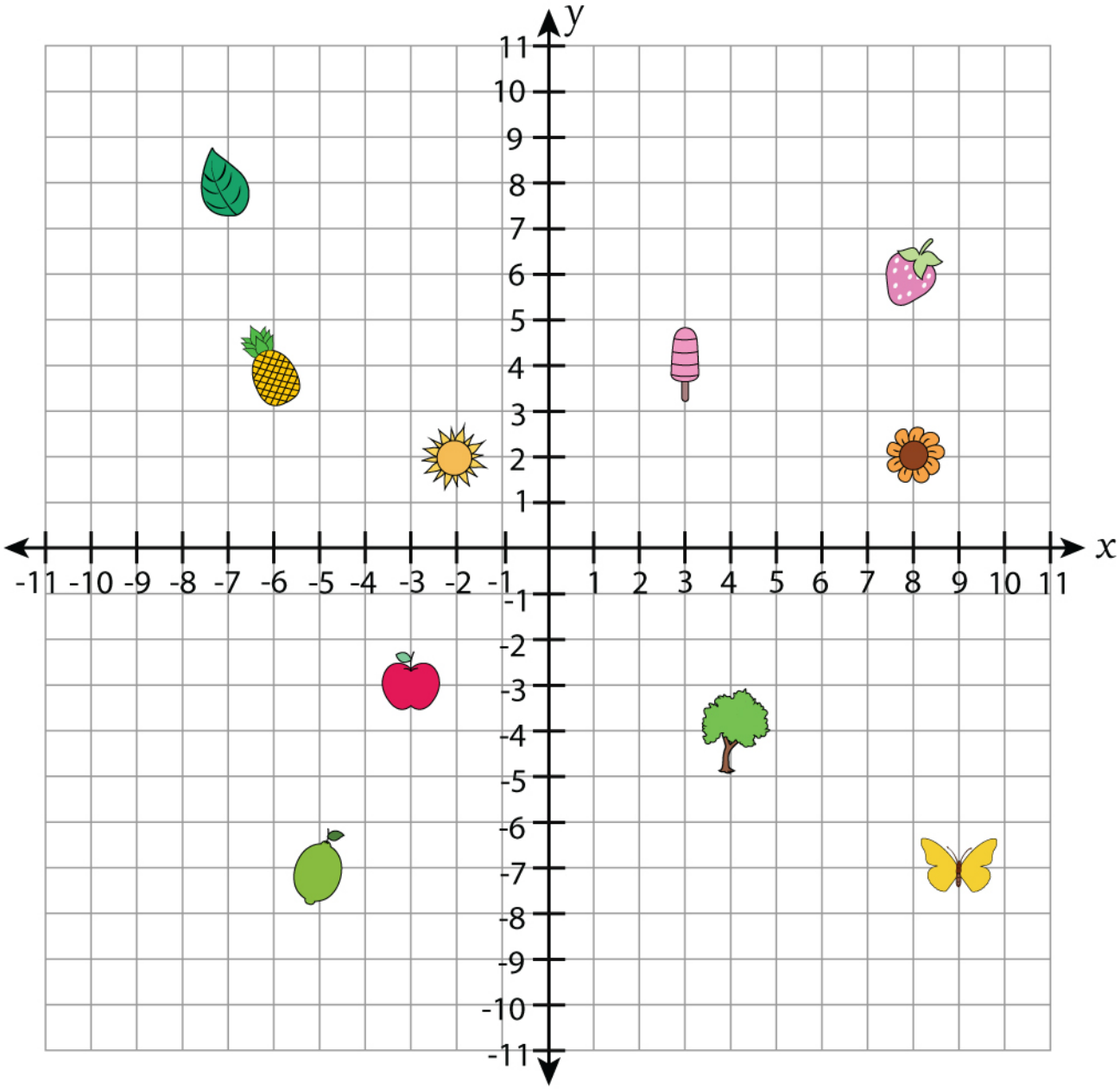

See the items given in the coordinate plane and answer the questions that follow.

A) Write the ordered pair for each item.

1) 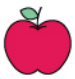 = _____

2) 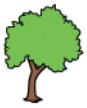 = _____

3) 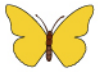 = _____

4) 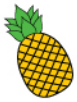 = _____

5) 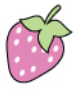 = _____

B) Draw the item located at each ordered pair.

1) (3, 4) = _____

2) (8, 2) = _____

3) (-7, 8) = _____

4) (-5, -7) = _____

5) (-2, 2) = _____

Using Coordinate Plane to Plot

MATH MONKS

Answers

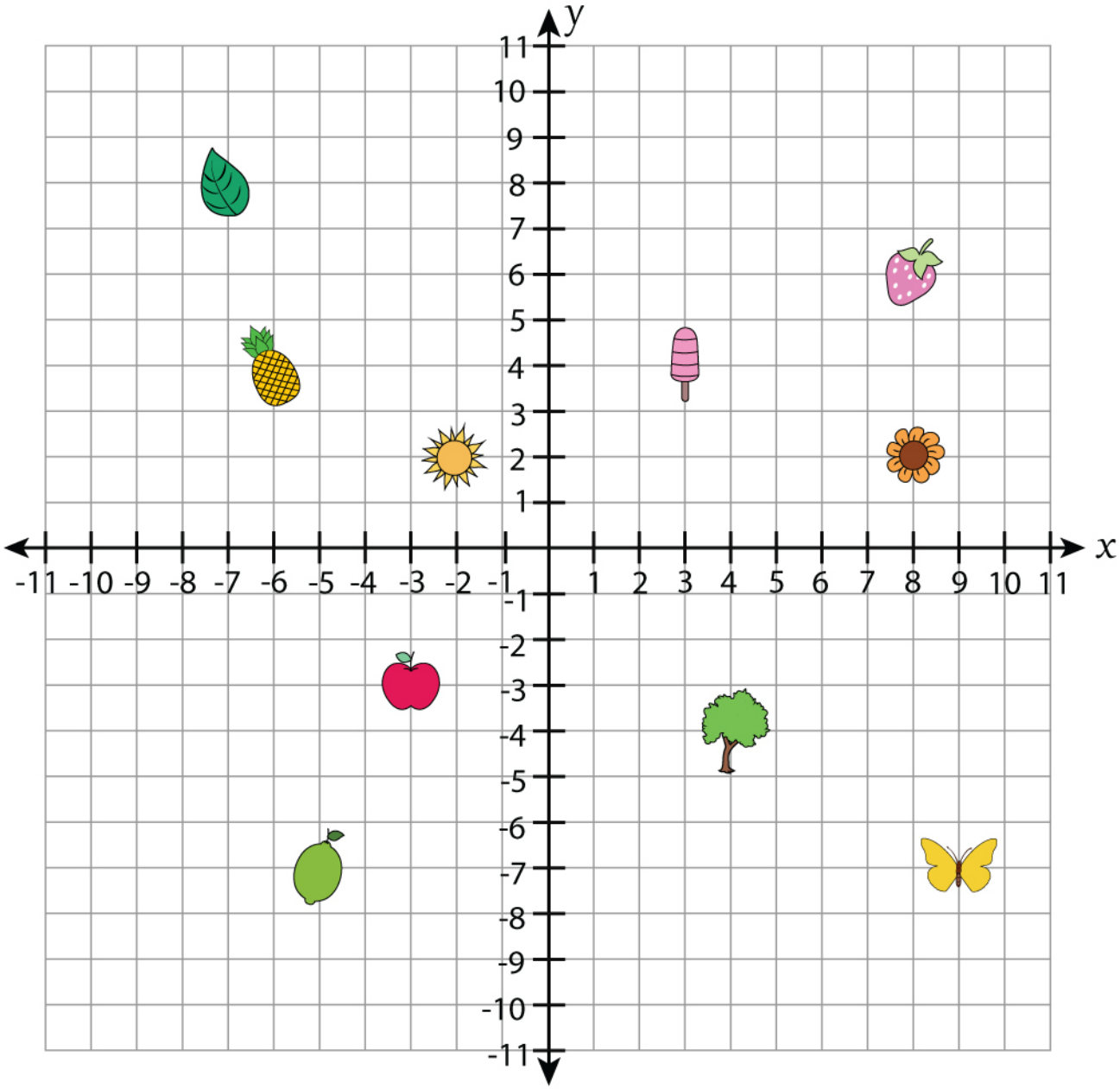

A) Write the ordered pair for each item.

1) 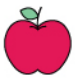 = (-3, -3)

2) 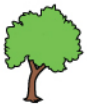 = (4, -4)

3) 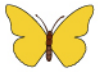 = (9, -7)

4) 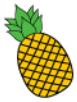 = (-6, 4)

5) 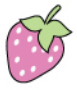 = (8, 6)

B) Draw the item located at each ordered pair.

1) (3, 4) = 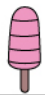

2) (8, 2) = 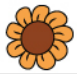

3) (-7, 8) = 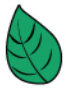

4) (-5, -7) = 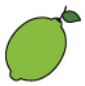

5) (-2, 2) = 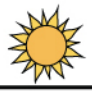