Ratio of Objects

MATH MONKS

Give your answer in simplified form wherever applicable.

1

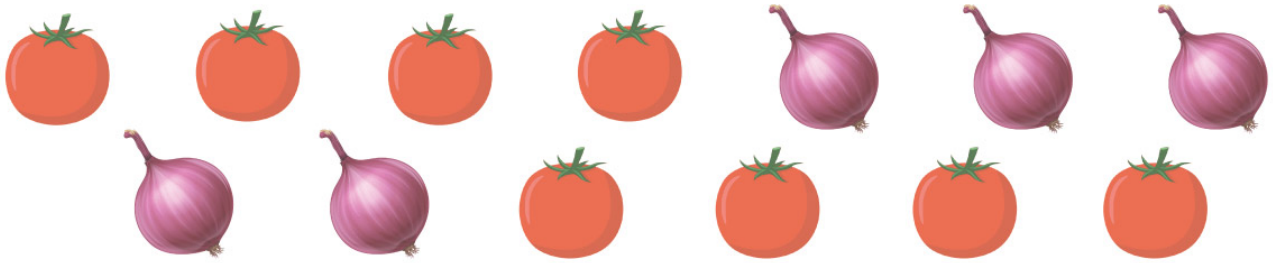

The ratio of 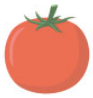 to 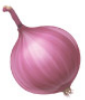 is _____

2

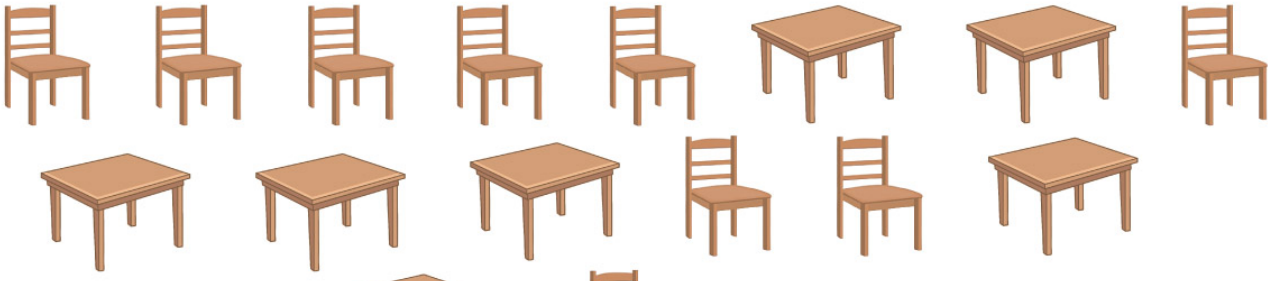

The ratio of 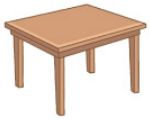 to 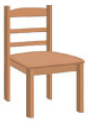 is _____

3

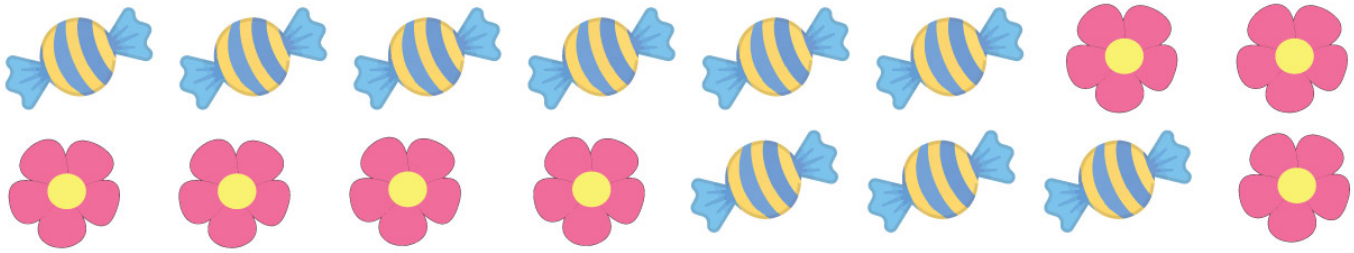

The ratio of 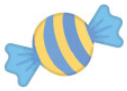 to 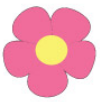 is _____

4

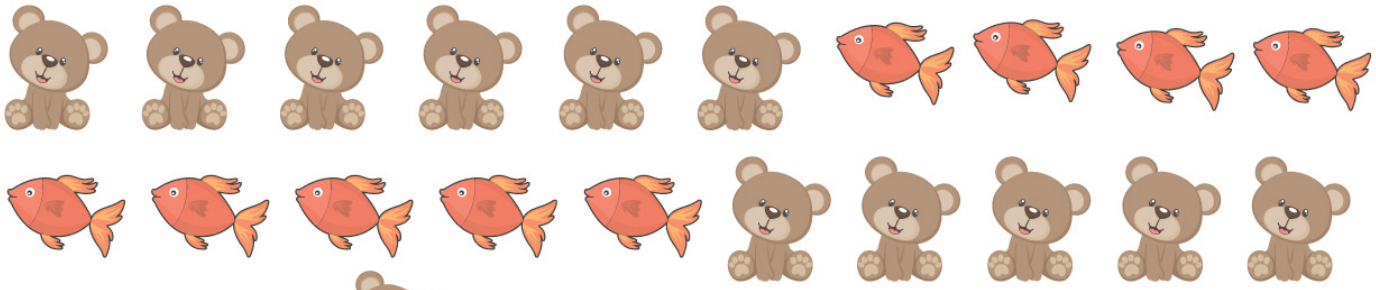

The ratio of 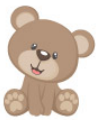 to 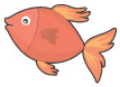 is _____

Ratio of Objects

Answers

1

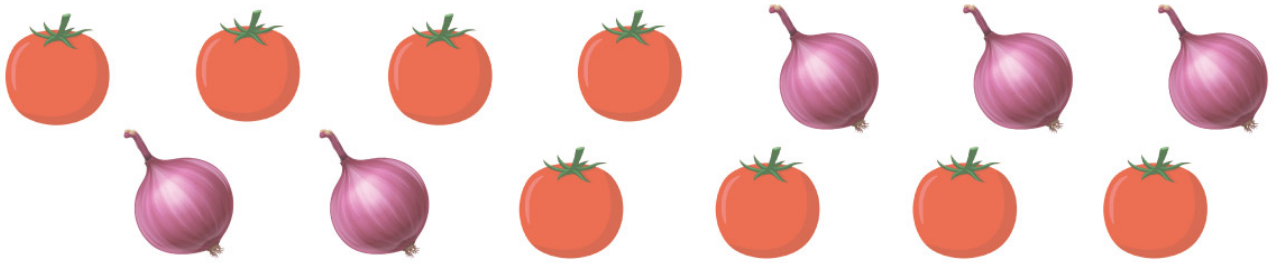

The ratio of 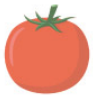 to 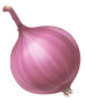 is 8:5

2

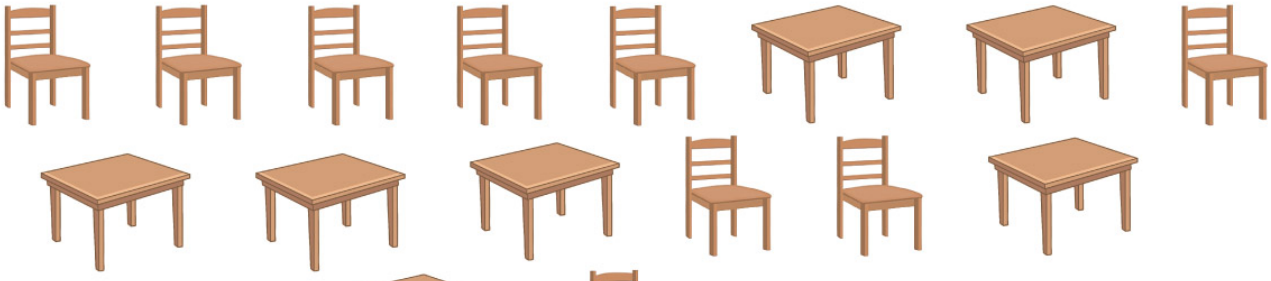

The ratio of 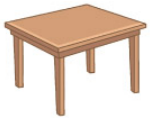 to 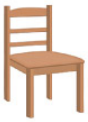 is 3:4

3

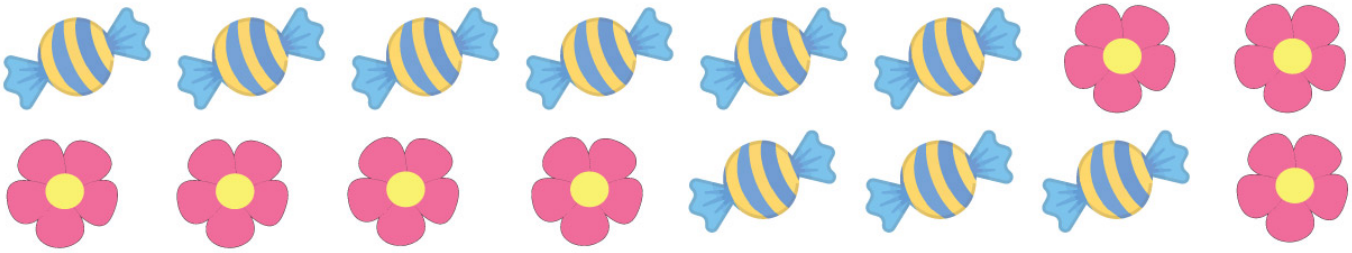

The ratio of 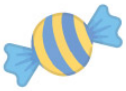 to 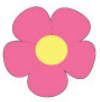 is 9:7

4

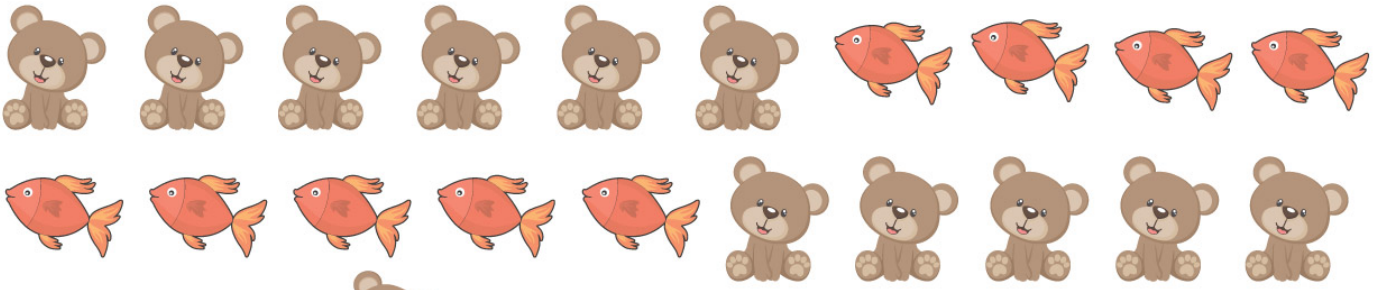

The ratio of 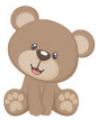 to 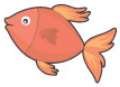 is 11:9