Matching Fractions on Number Lines

MATH MONKS

Match the fractions given on the left to the correct number line on which they are represented on the right.

1. $\frac{4}{7}$

2. $\frac{1}{3}$

3. $\frac{5}{6}$

4. $\frac{2}{5}$

5. $\frac{3}{4}$

6. $\frac{7}{8}$

7. $\frac{1}{2}$

8. $\frac{6}{10}$

a)

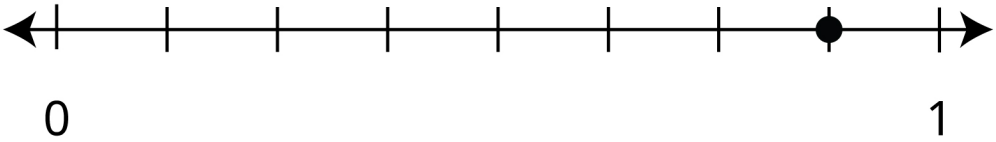

b)

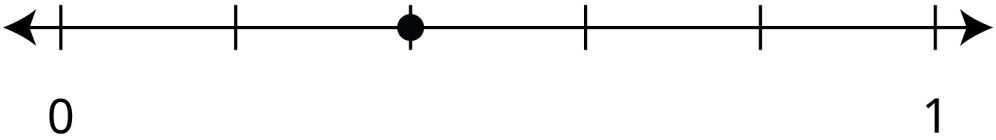

c)

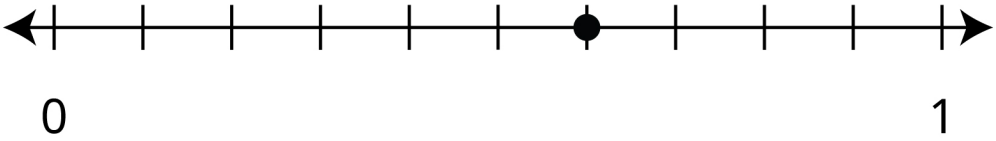

d)

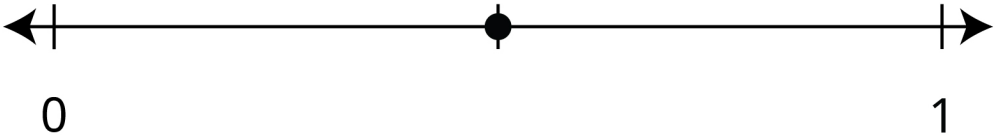

e)

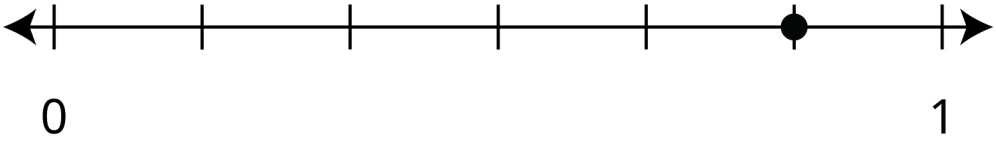

f)

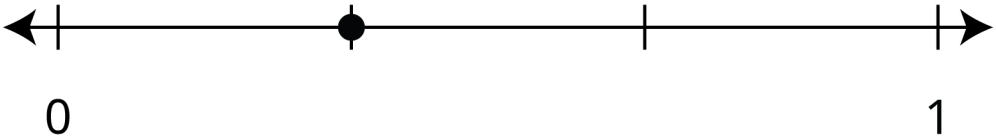

g)

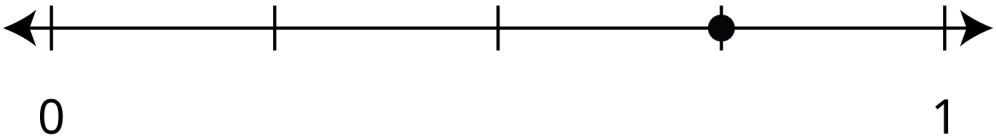

h)

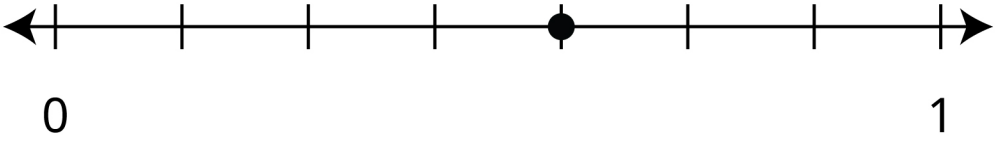

Matching Fractions on Number Lines

MATH MONKS

Answers

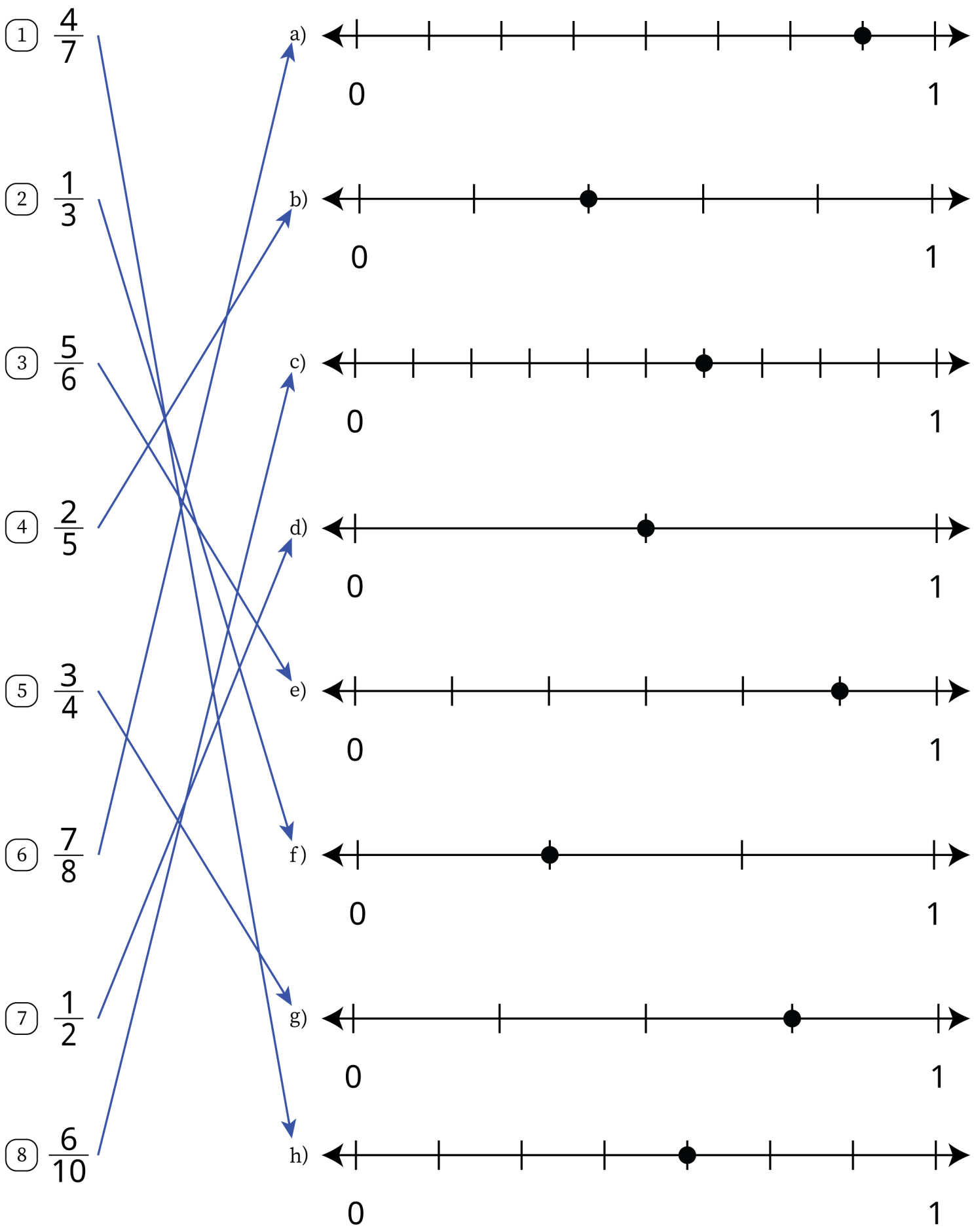