Activity on Finding Ratios

MATH MONKS

Solve each question.

1.

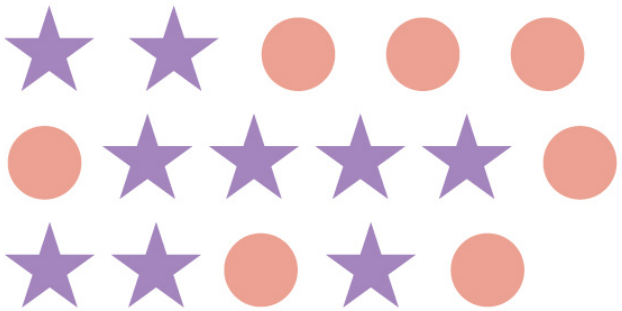

What is the ratio of stars to circles?

_____

2.

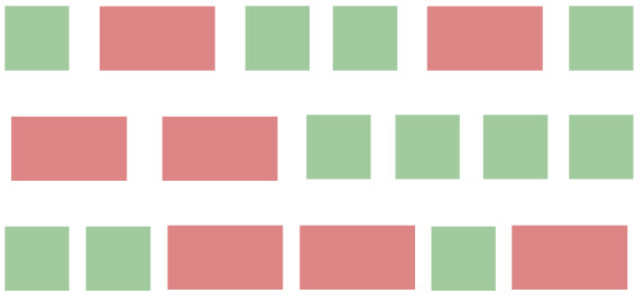

What is the ratio of squares to rectangles?

_____

3.

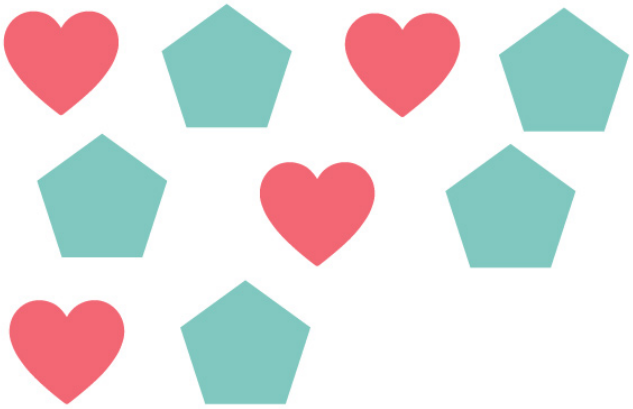

What is the ratio of hearts to pentagons?

_____

4.

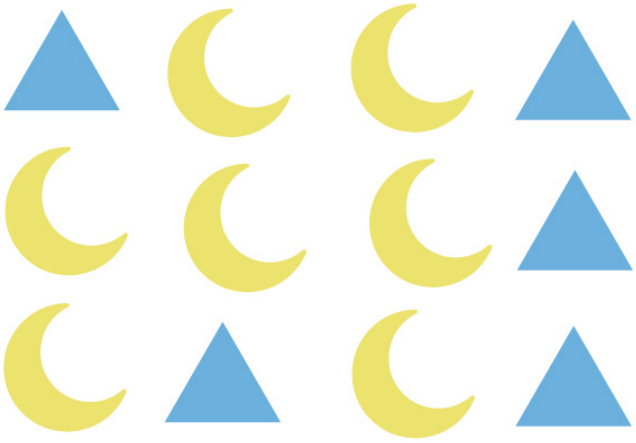

What is the ratio of triangles to moons?

_____

5.

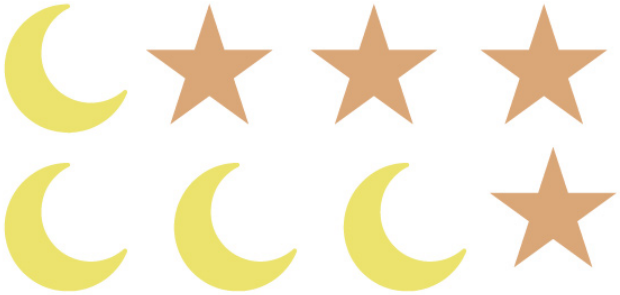

What is the ratio of stars to moons?

_____

6.

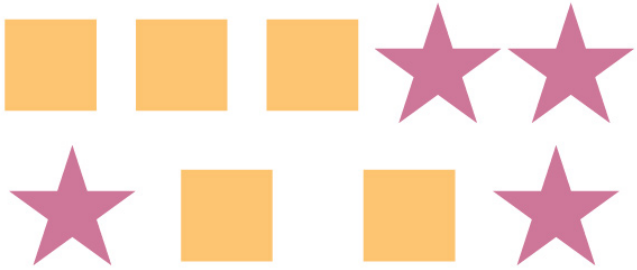

What is the ratio of squares to stars?

_____

Activity on Finding Ratios

Answers

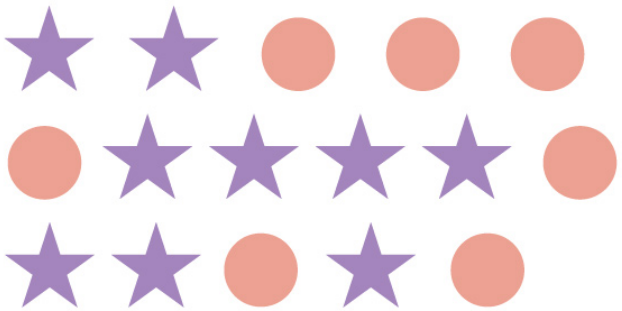

1 What is the ratio of stars to circles?

9:7

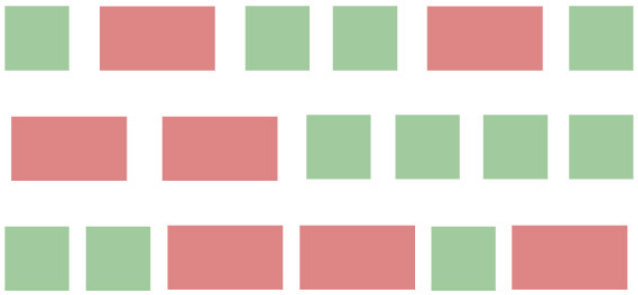

2 What is the ratio of squares to rectangles?

11:7

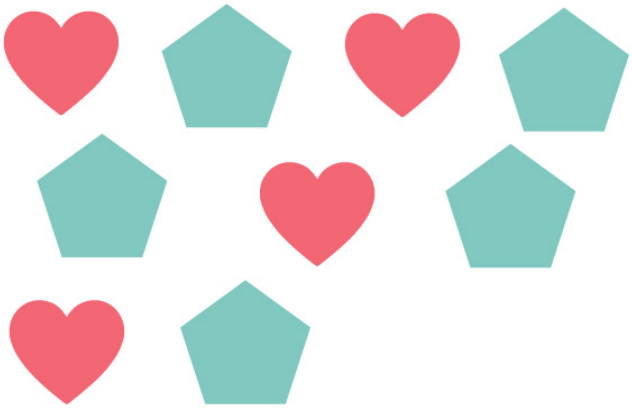

3 What is the ratio of hearts to pentagons?

4:5

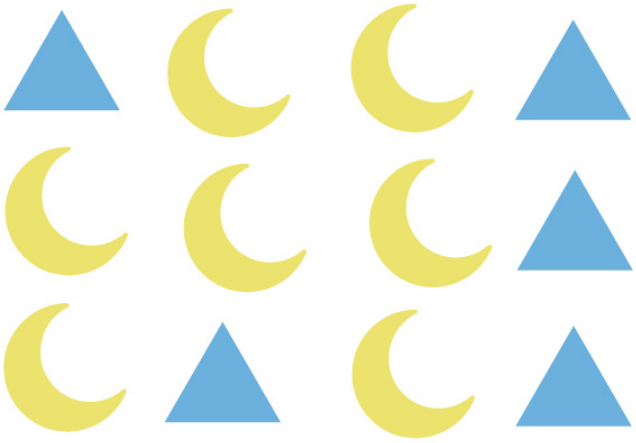

4 What is the ratio of triangles to moons?

5:7

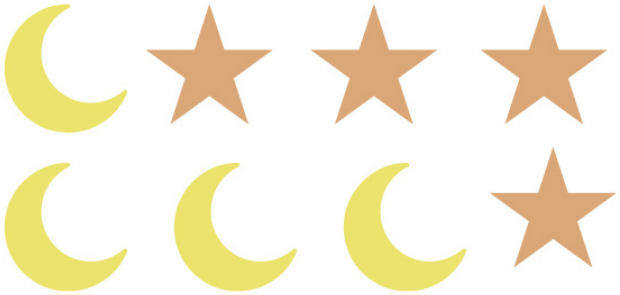

5 What is the ratio of stars to moons?

4:4 or 1:1

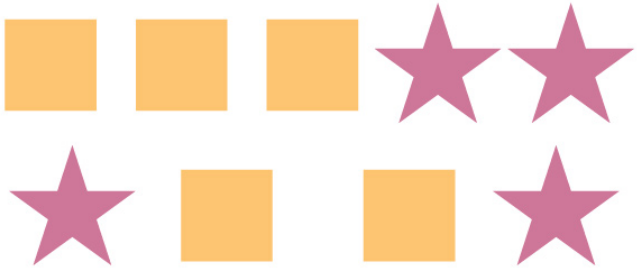

6 What is the ratio of squares to stars?

5:4