Name :

MATH MONKS

Ratio

① 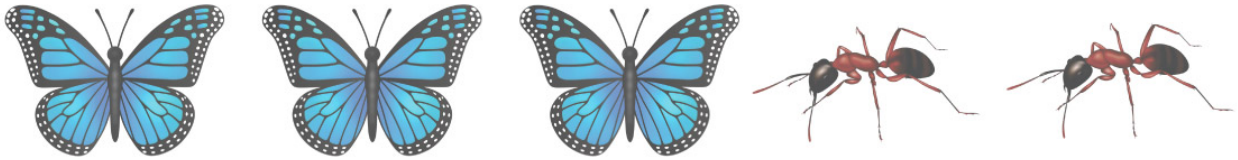

The ratio of 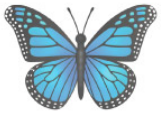 to 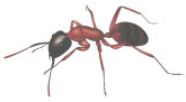 is _____

② 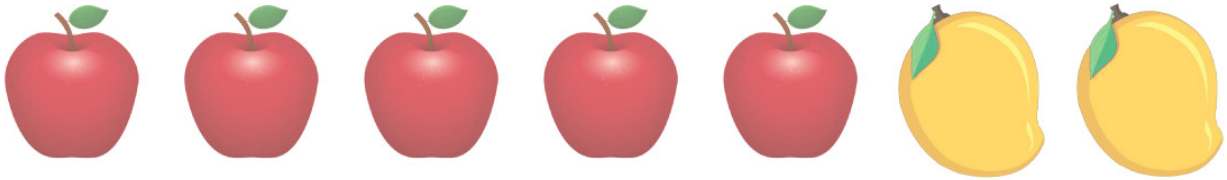

The ratio of 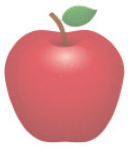 to 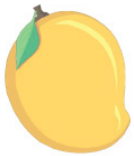 is _____

③ 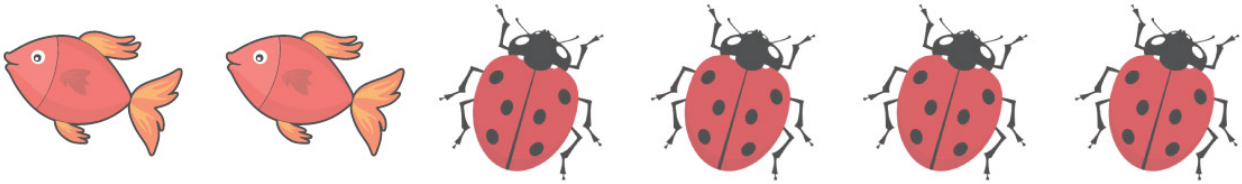

The ratio of 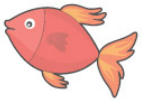 to 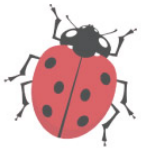 is _____

④ 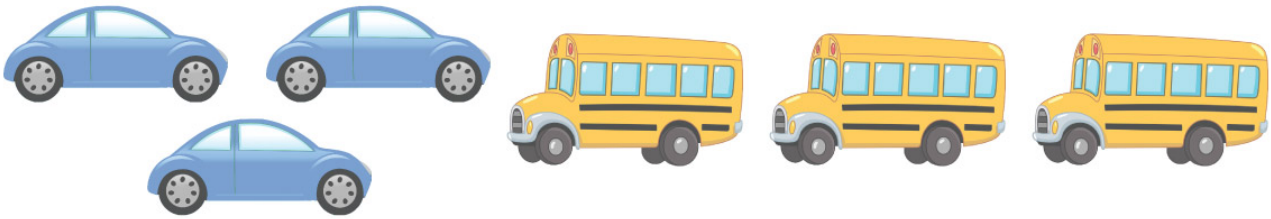

The ratio of 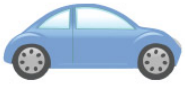 to 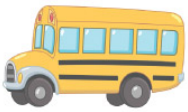 is _____

Name :

MATH MONKS

Ratio

Answers

① 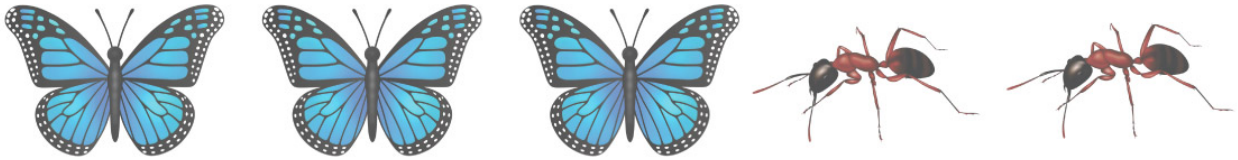

The ratio of 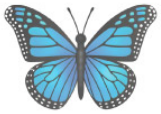 to 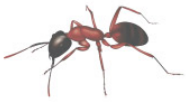 is 3:2

② 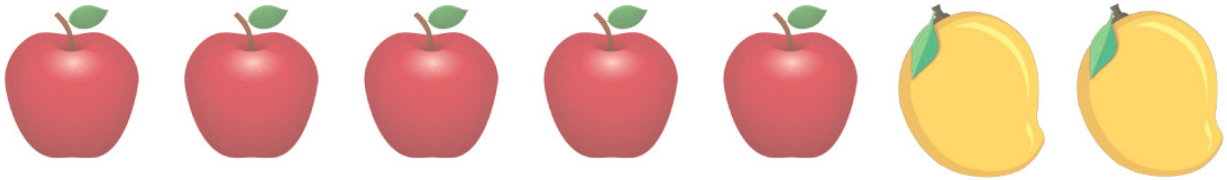

The ratio of 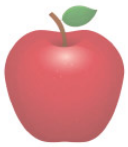 to 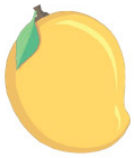 is 5:2

③ 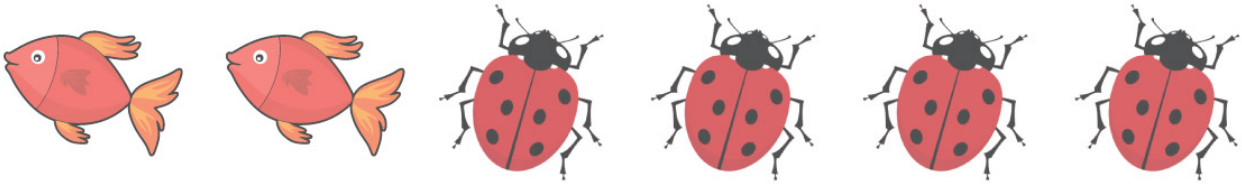

The ratio of 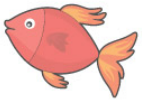 to 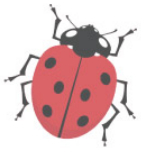 is 1:2

④ 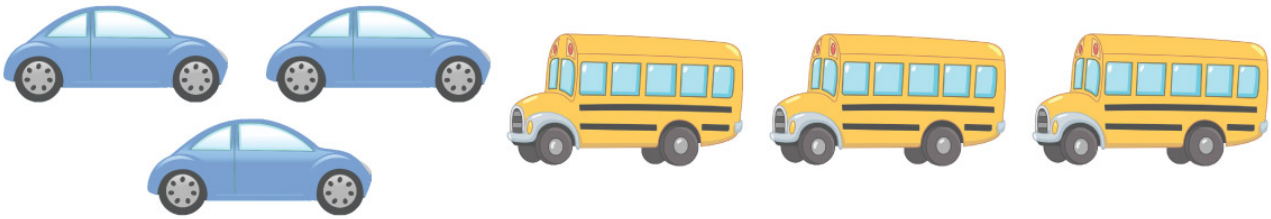

The ratio of 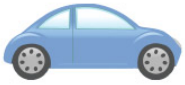 to 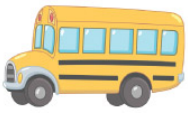 is 1:1