Count 2's, 5's, and 10's

MATH MONKS

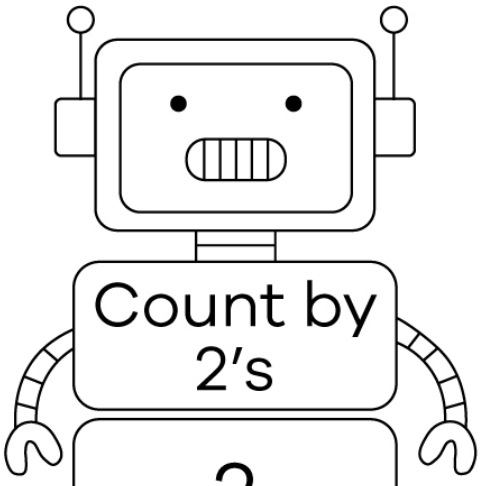

Count by 2's
2
4
20

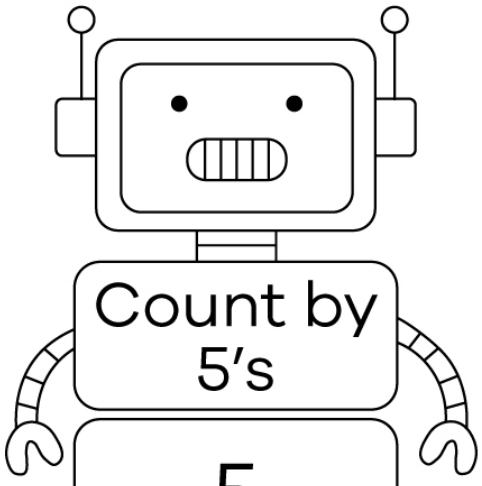

Count by 5's
5
10
50

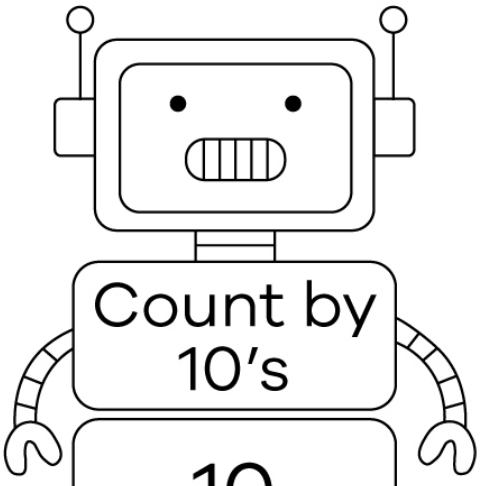

Count by 10's
10
20
100

Count 2's, 5's, and 10's

Answers

Count by 2's	Count by 5's	Count by 10's
2	5	10
4	10	20
6	15	30
8	20	40
10	25	50
12	30	60
14	35	70
16	40	80
18	45	90
20	50	100