COUNTING BY 5S

MATH MONKS

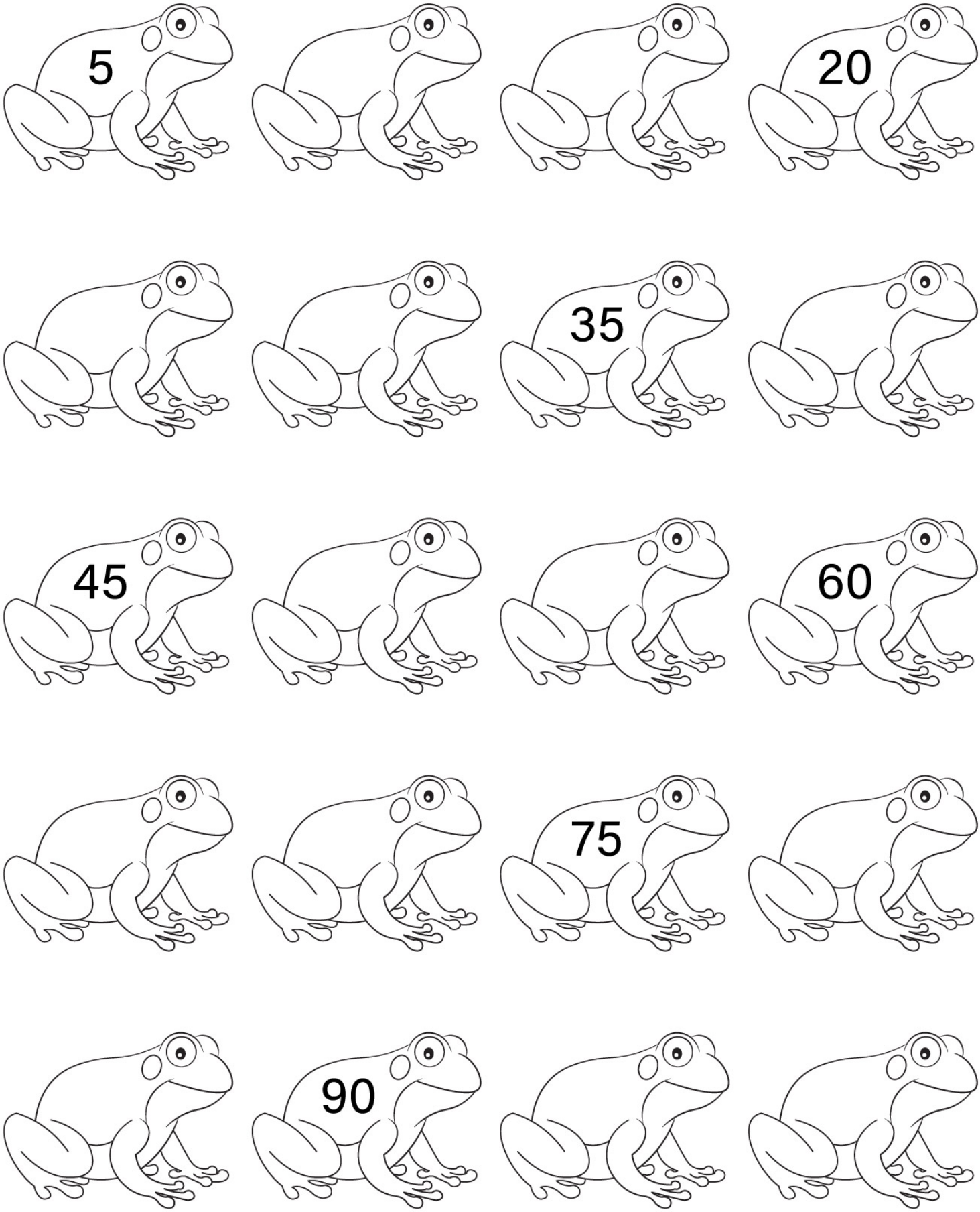

The frog leaps by 5s. Find the missing numbers in the series by following the frog.

COUNTING BY 5S

MATH MONKS

Answers

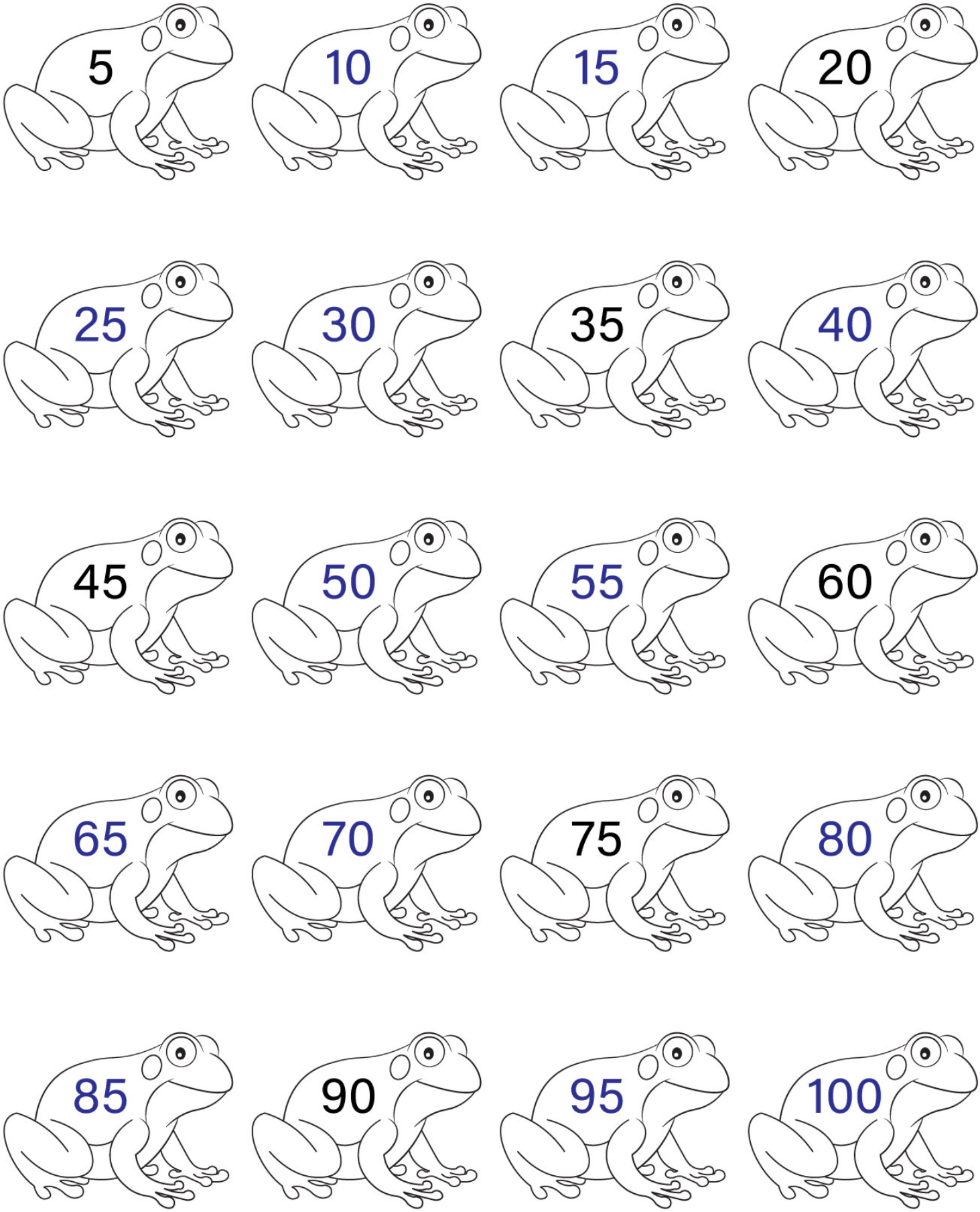