Number Line Subtraction

MATH MONKS

Use the number line to subtract.

1. 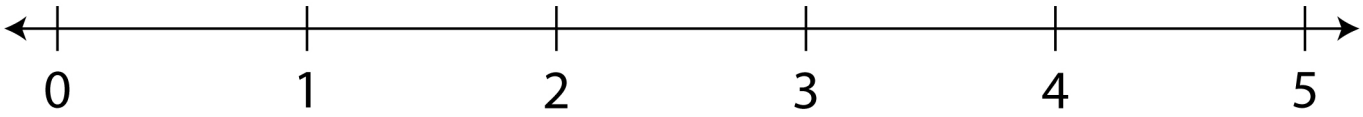

5 - 2 = ☐

2. 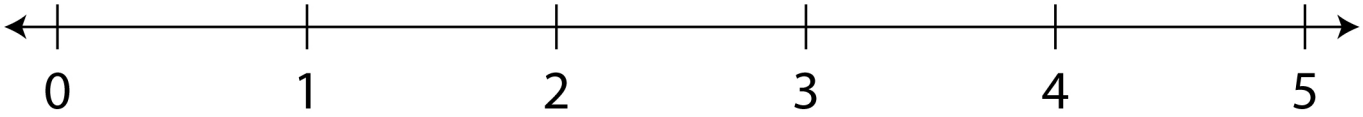

4 - 3 = ☐

3. 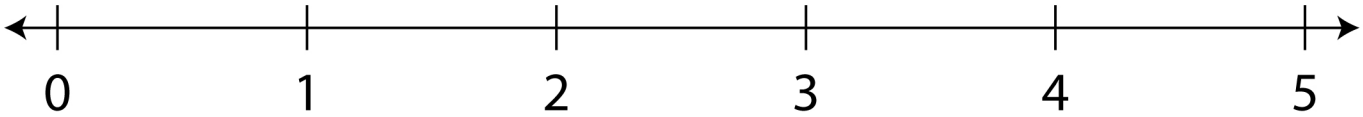

2 - 2 = ☐

4. 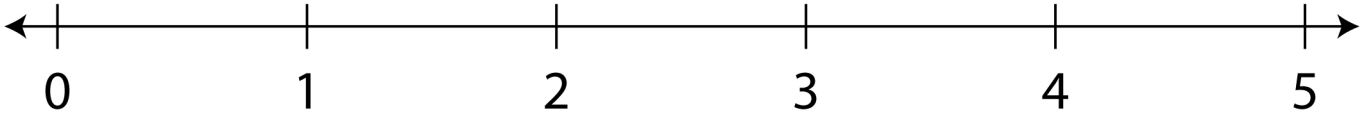

5 - 3 = ☐

5. 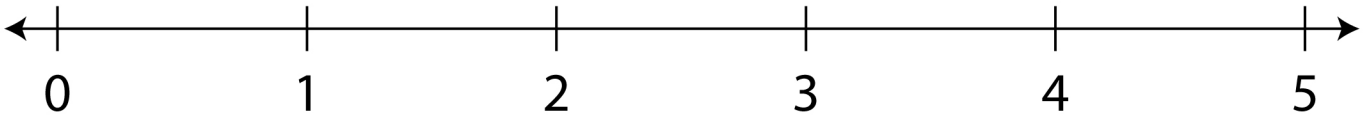

3 - 1 = ☐

6. 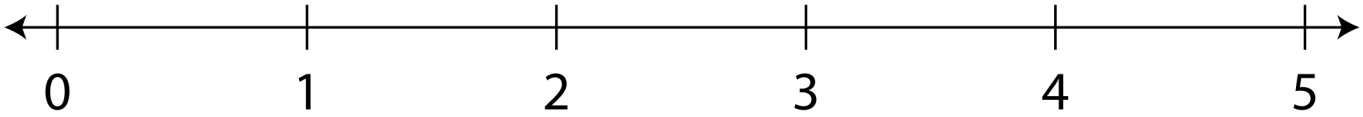

4 - 2 = ☐

Number Line Subtraction

MATH MONKS

Answers

1

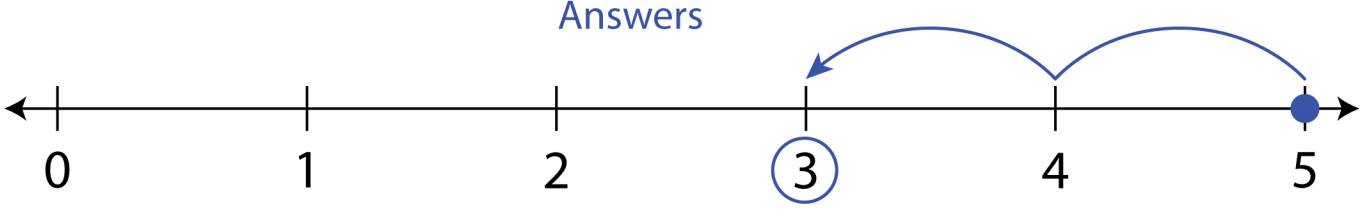

5 - 2 = 3

2

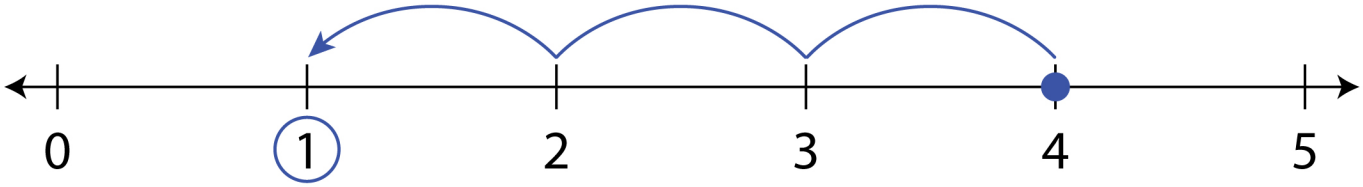

4 - 3 = 1

3

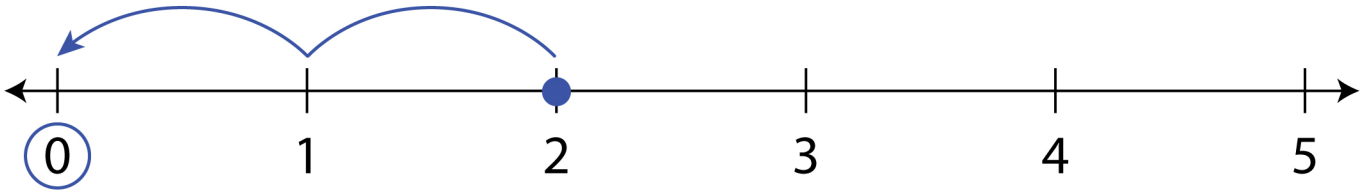

2 - 2 = 0

4

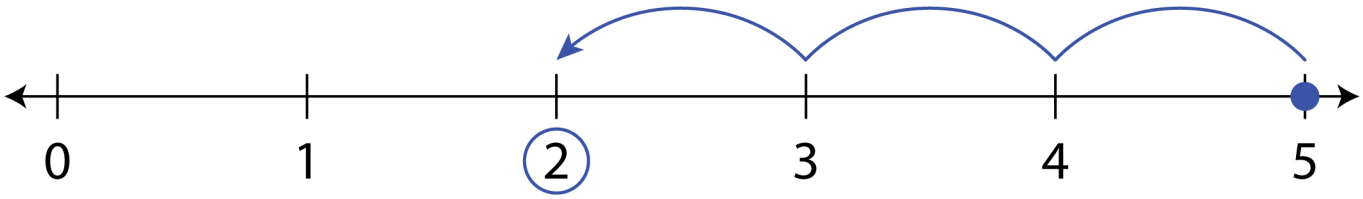

5 - 3 = 2

5

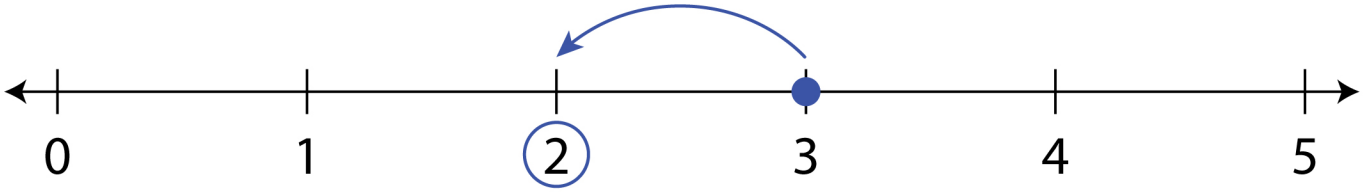

3 - 1 = 2

6

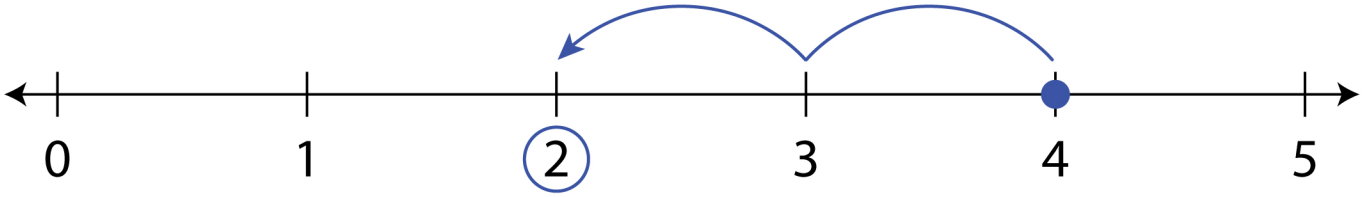

4 - 2 = 2