Fun with Subtraction

MATH MONKS

Subtract using the models.

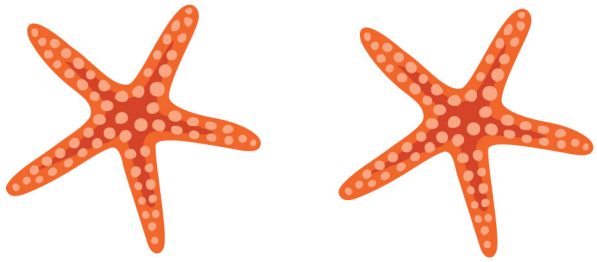

2 - 1 = ___

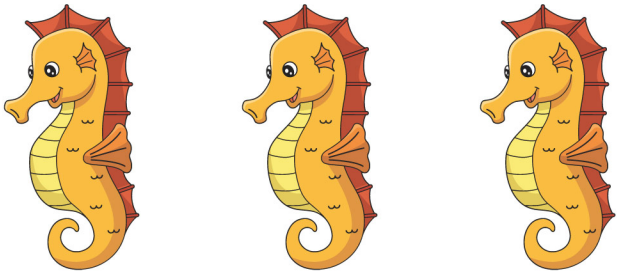

3 - 2 = ___

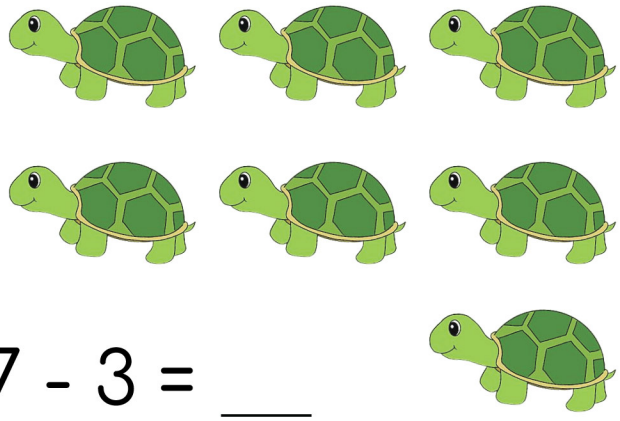

7 - 3 = ___

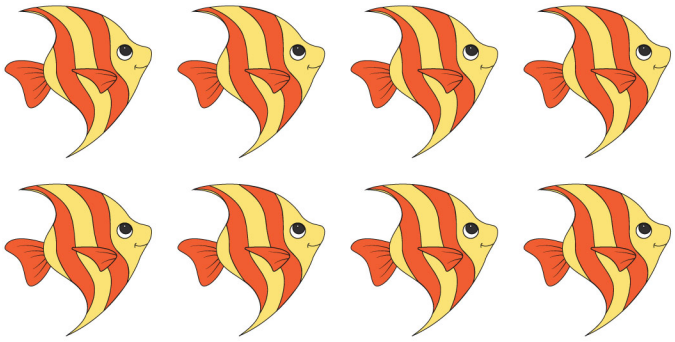

8 - 5 = ___

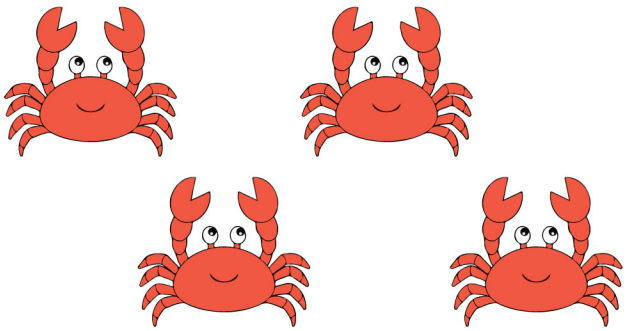

4 - 2 = ___

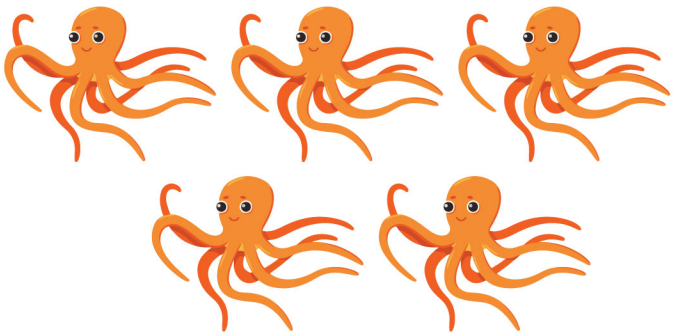

5 - 4 = ___

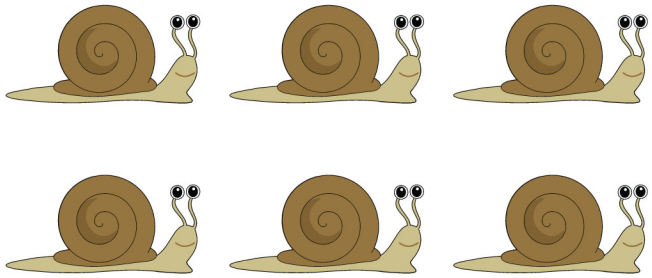

6 - 2 = ___

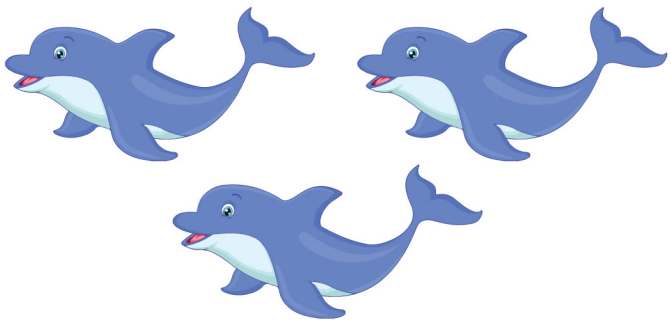

3 - 1 = ___

Fun with Subtraction

MATH MONKS

Subtract using the models.

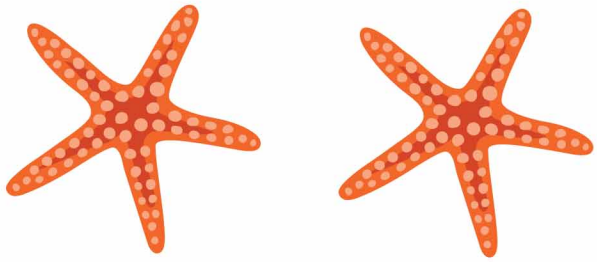

2 - 1 = ___

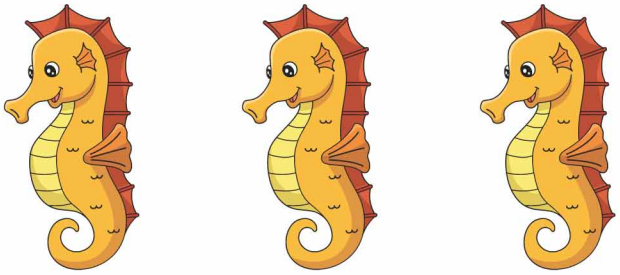

3 - 2 = ___

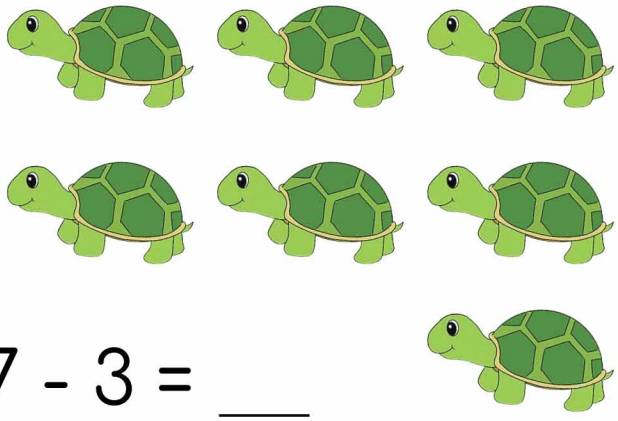

7 - 3 = ___

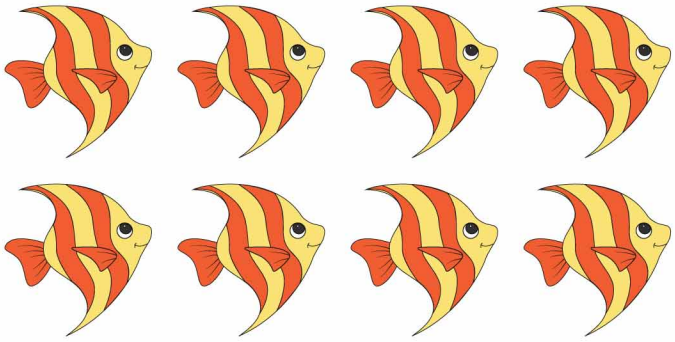

8 - 5 = ___

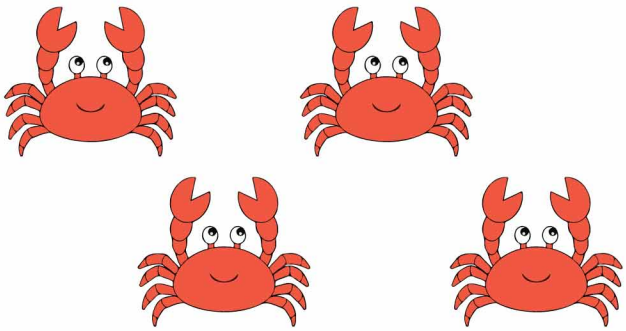

4 - 2 = ___

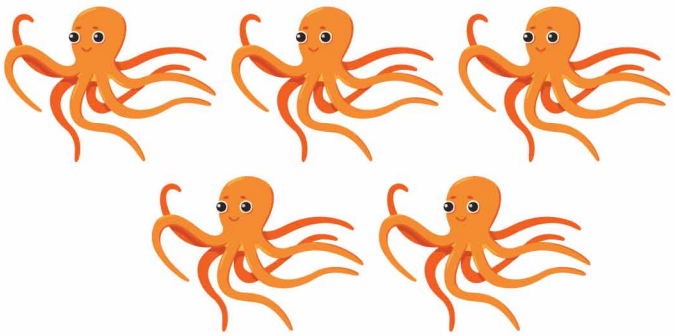

5 - 4 = ___

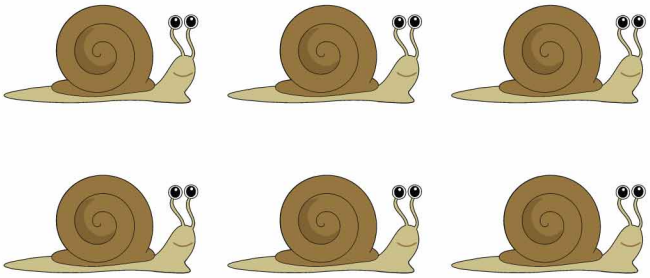

6 - 2 = ___

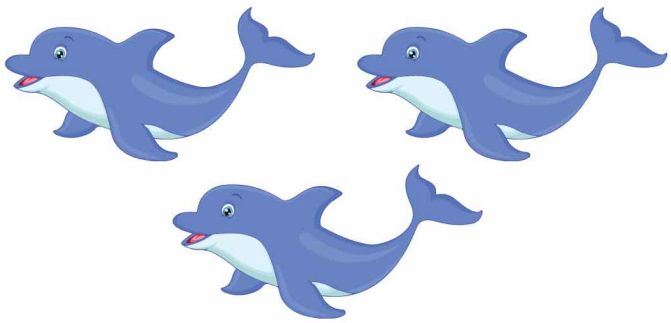

3 - 1 = ___